Cambridge Assessment International Education

Cambridge International School

Cambridge Primary Programme

CAMBRIDGE PRIMARY MATHEMATICS 1

NUMBERS IN ORDER

Name: _____ **Date:** _____ **Class:** _____

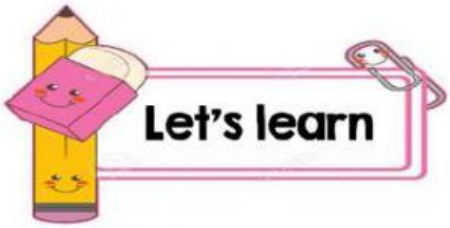

Ordinal Numbers

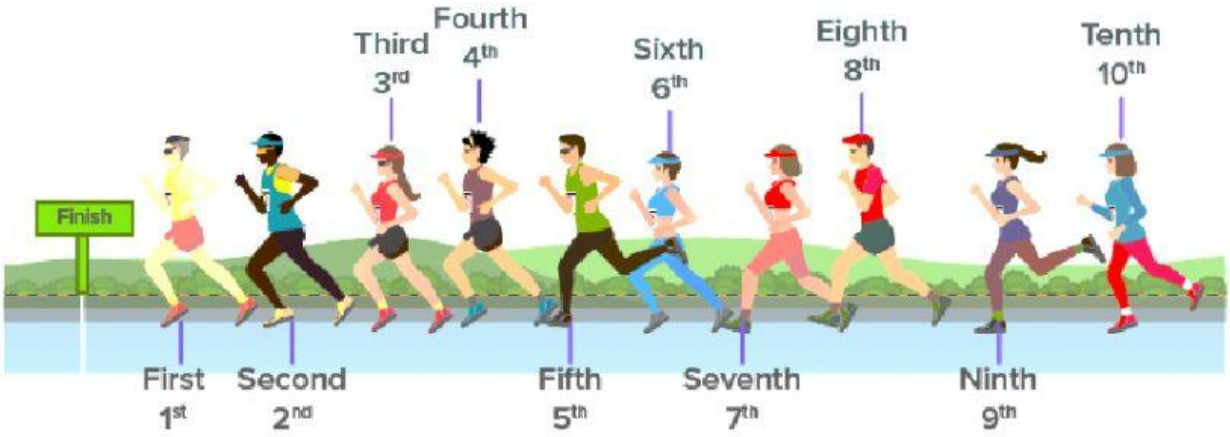

LIVEWORKSHEETS

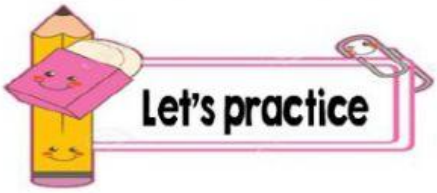

1. Read and circle.

(a)

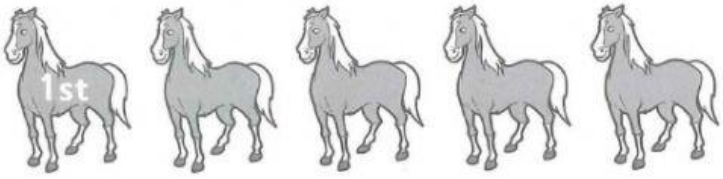

Circle the 2nd horse.

(b)

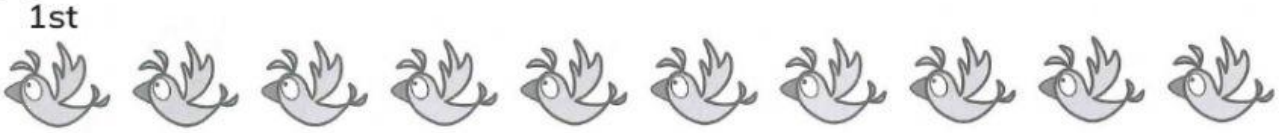

Circle the 3rd bird.

(c)

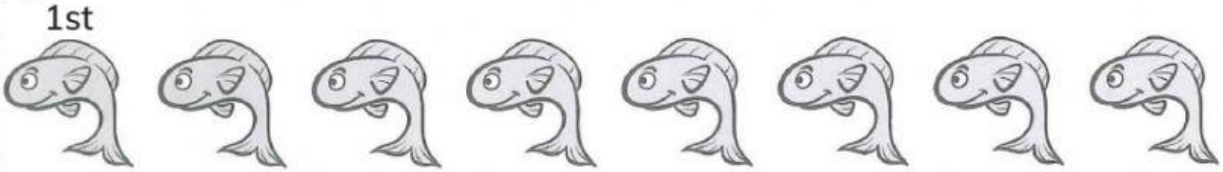

Circle the 5th fish.

(d)

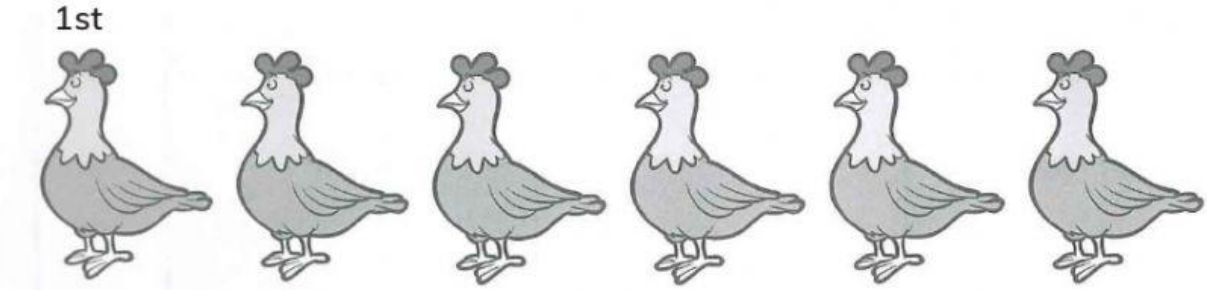

Circle the 4th chicken.

(e)

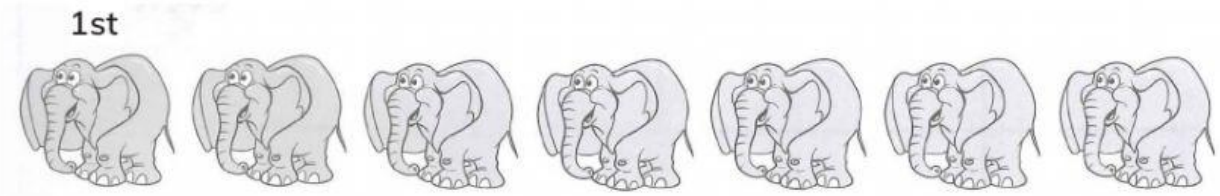

Circle the 6th elephant.

LIVEWORKSHEETS

2. Write the ordinal number of the coloured cake in each row of cakes.

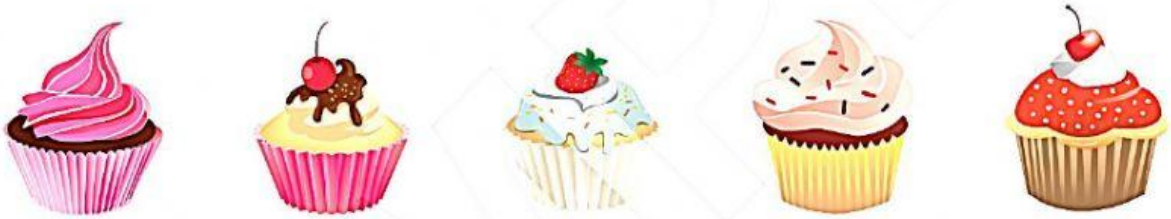

1st 2nd 3rd 4th 5th

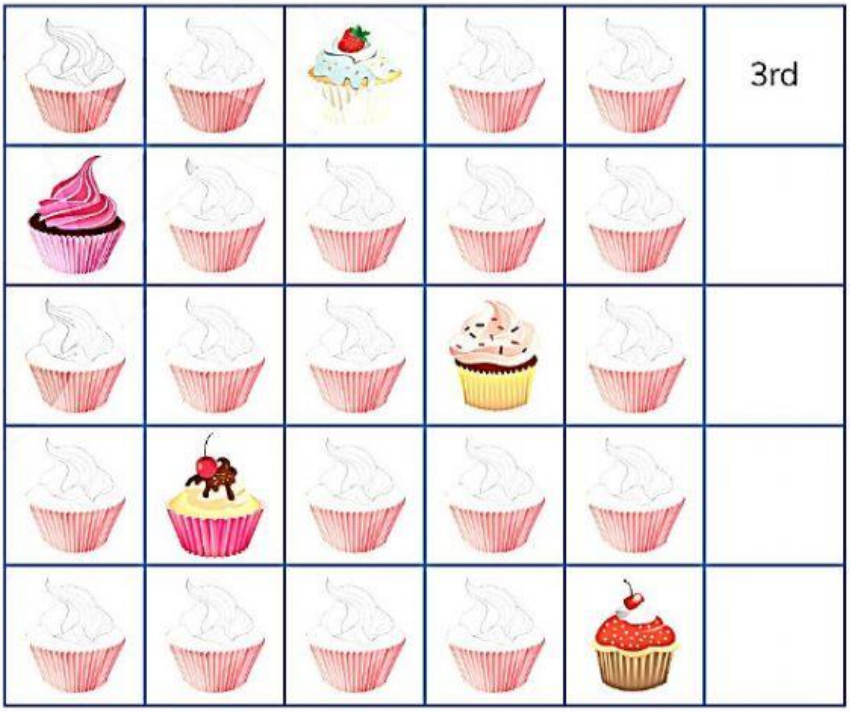

3.

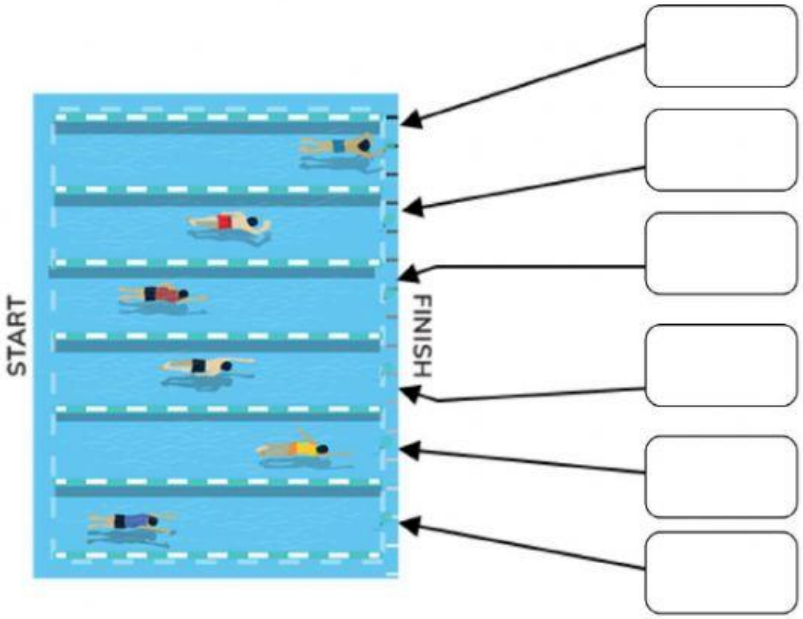

Write the ordinal numbers to label the swimmers' places in the race

4th 5th 3rd 1st 6th 2nd

LIVEWORKSHEETS

4.

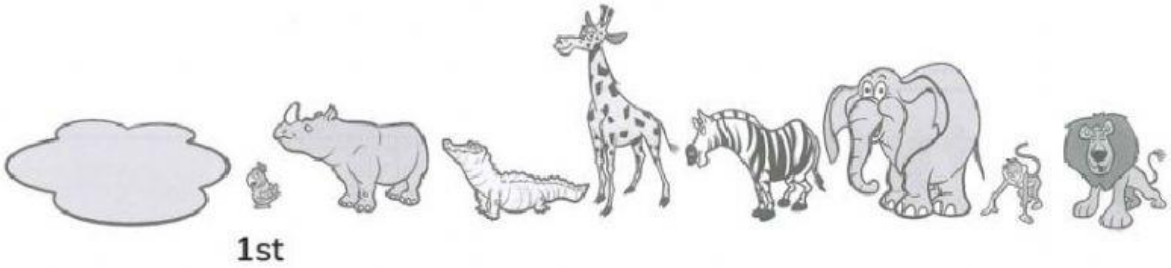

Look, read and circle the correct answer.

(a) **Where is the** 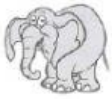 **in the line?**

A. 6th B. 5th C. 4th

(b) **Who is between the** 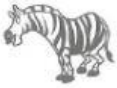 **and the** 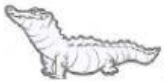 **in the line?**

A. 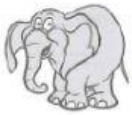 B. 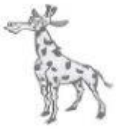 C. 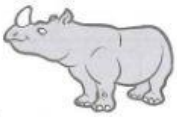

(c) **Where is the** 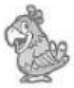 **in the line?**

A. 1st B. 2nd C. 3rd

(d) **Who is between the** 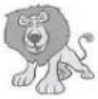 **and the** 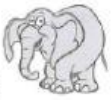 **in the line?**

A. 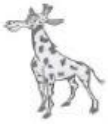 B. 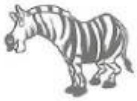 C. 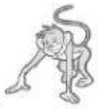

LIVEWORKSHEETS