GEOMETRIC FIGURES

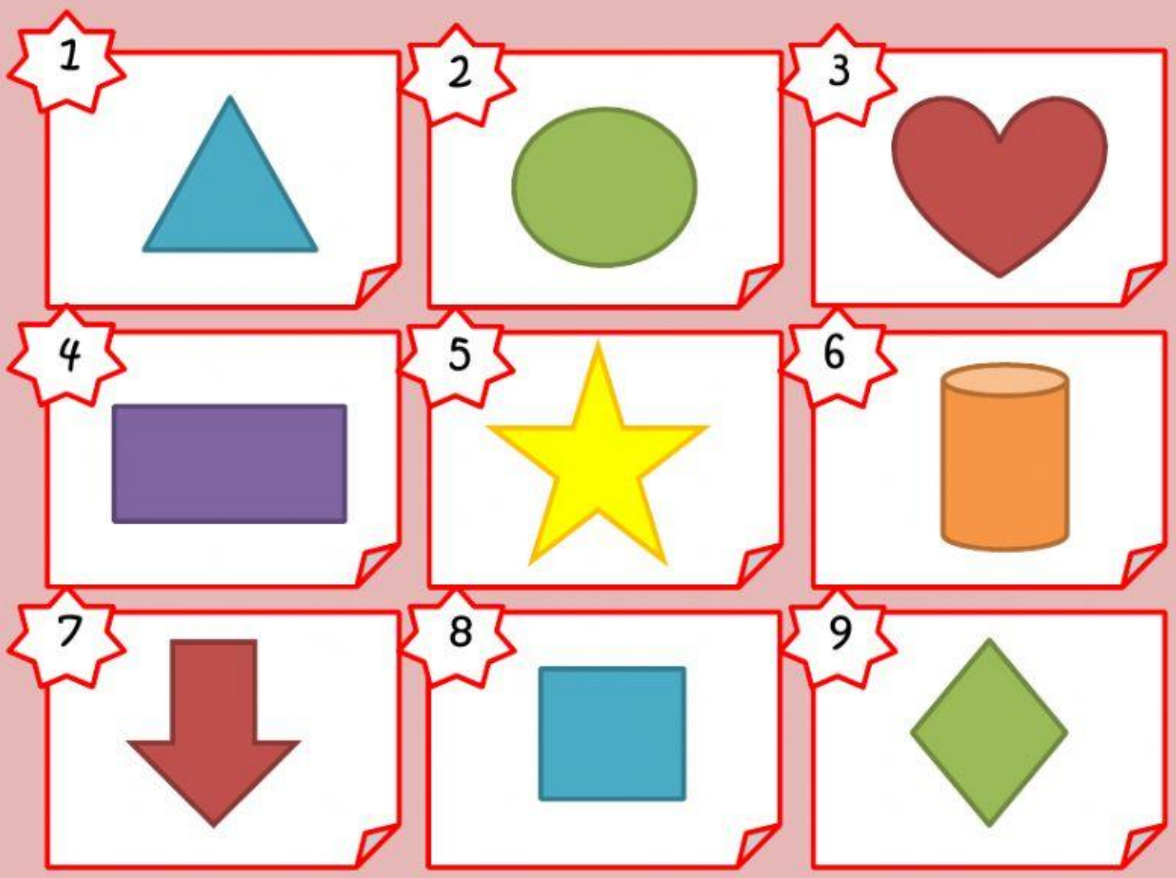

Write the name of the geometric figures

1

2

3

4

5

6

7

8

9

LIVEWORKSHEETS