Fraccions

Completa la taula com a l'exemple

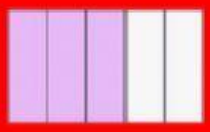	$\frac{3}{5}$	tres cinquens
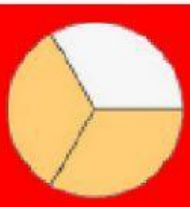	—	
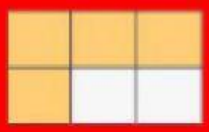	—	
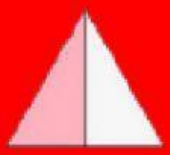	—	
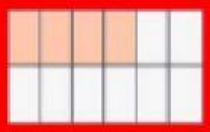	—	
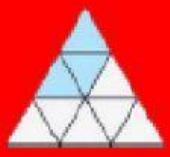	—	
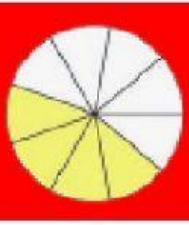	—	

LIVEWORKSHEETS

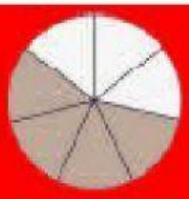		
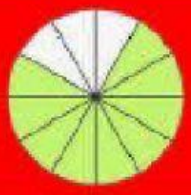		
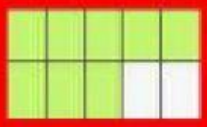		
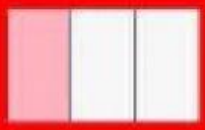		
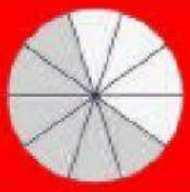		
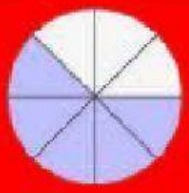		
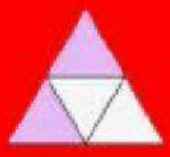		
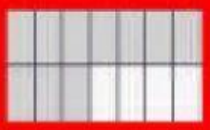		

LIVEWORKSHEETS