MATERIALS

Choose the correct answer for each object

	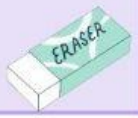	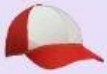	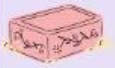	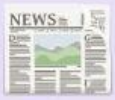	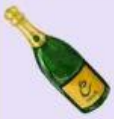	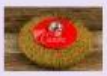	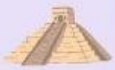	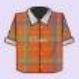
Shaped								
Hard/Soft								
Rough/Smooth								
Rigid/Flexible								
Material								

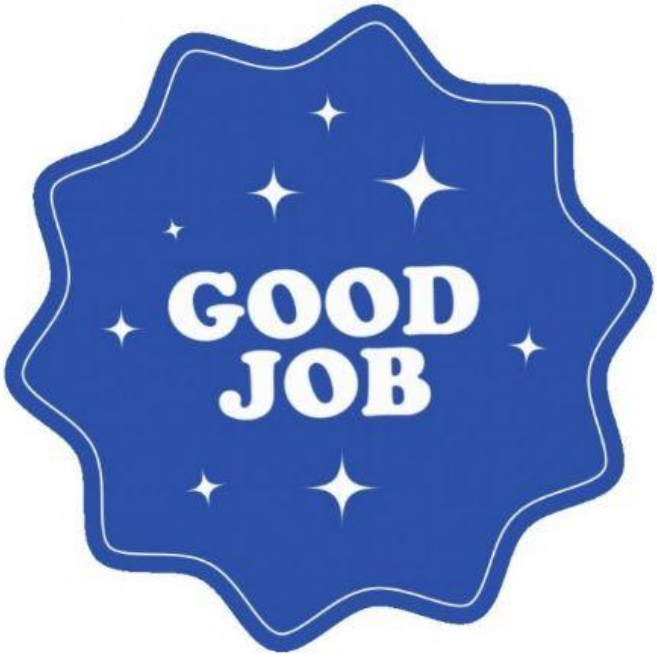

LIVEWORKSHEETS