CÁLCULO

PROFE JUANMA HITA

EDUCACIÓN INFANTIL

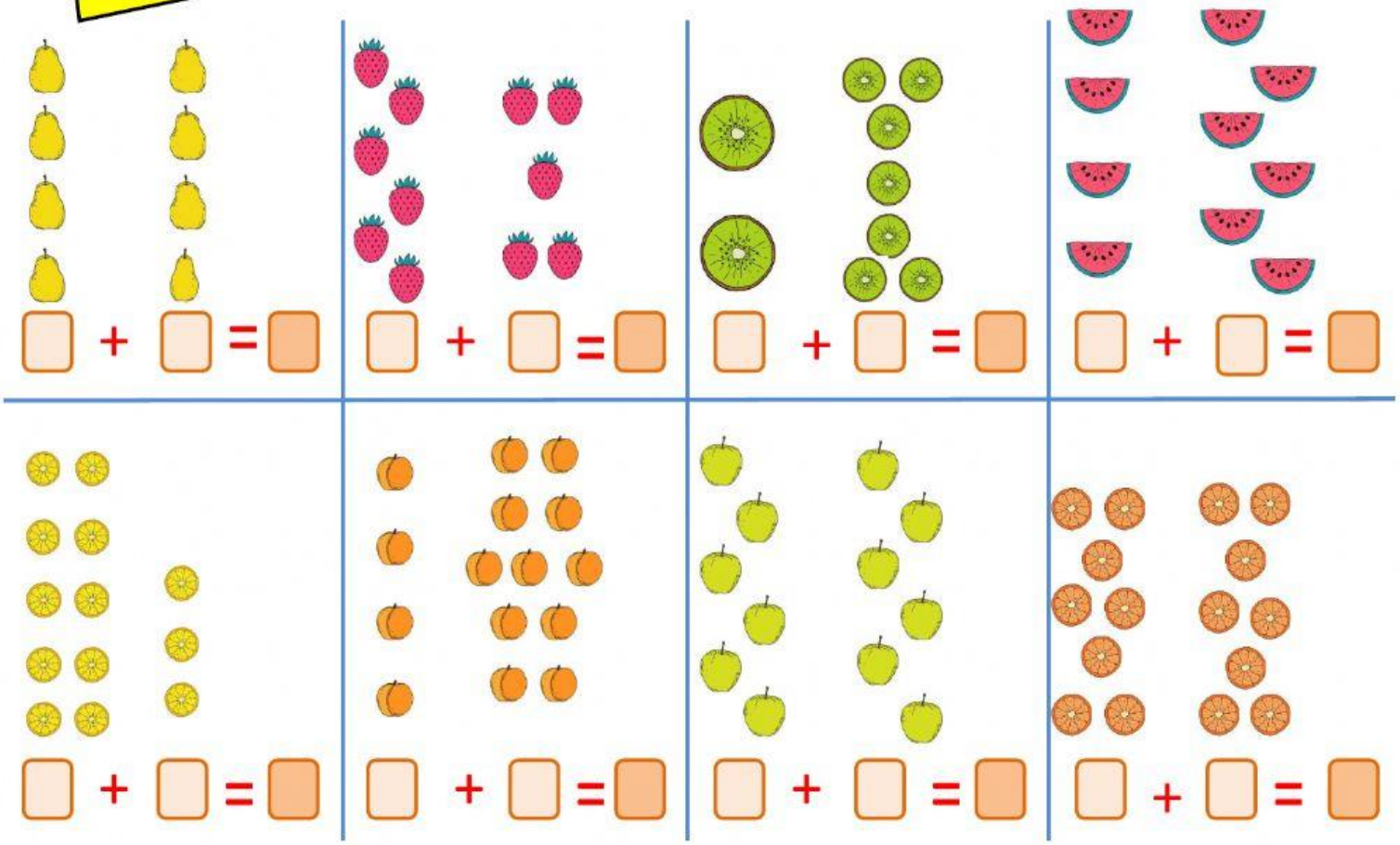

COMPLETA

las siguientes operaciones