Patrones y secuencias gráficas

Busca la relación en cada grupo de figuras y marca la figura que falta.

1

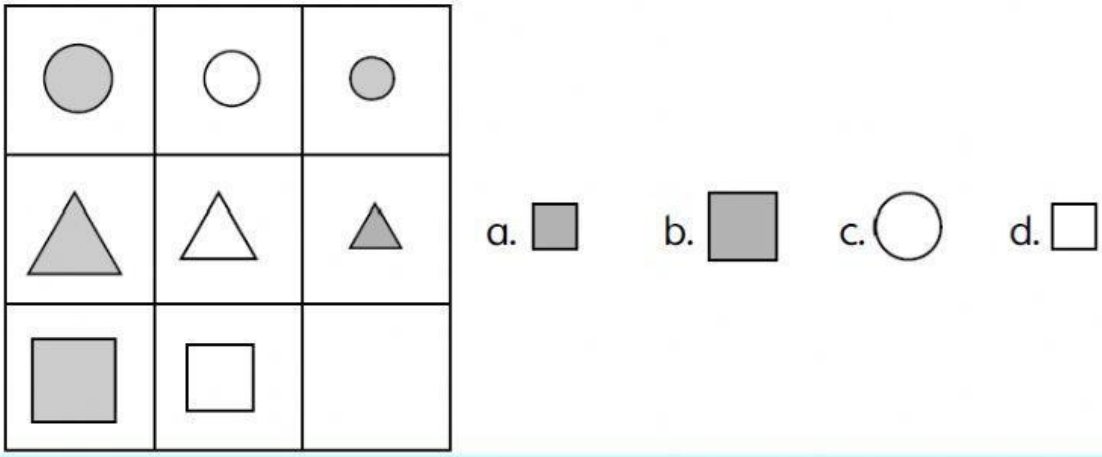

2

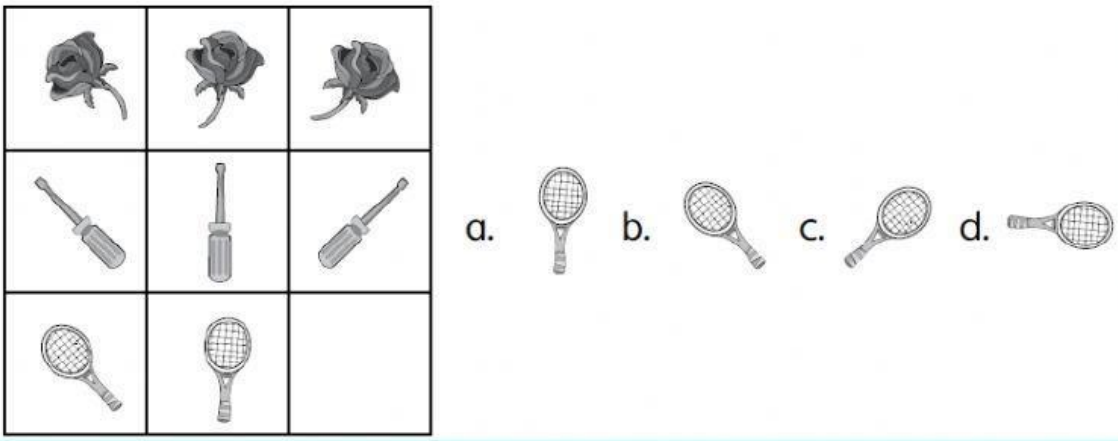

3

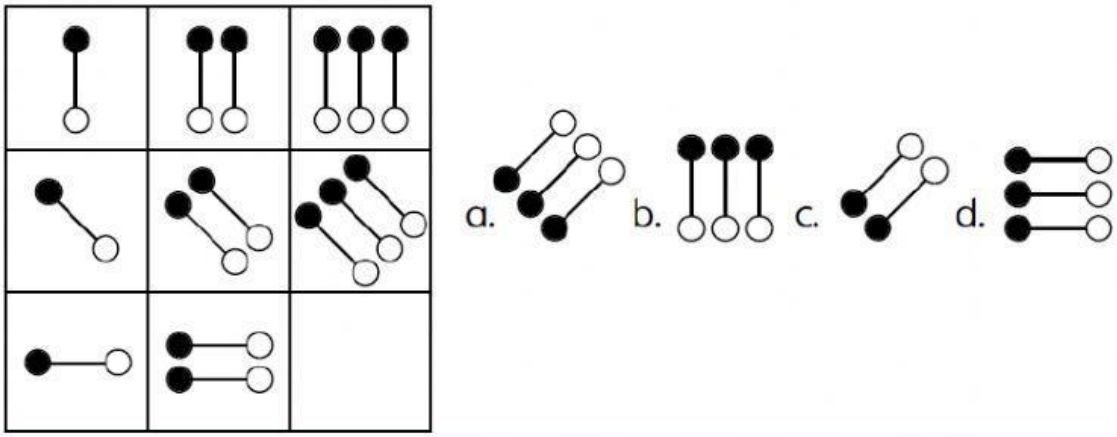

LIVEWORKSHEETS

2.

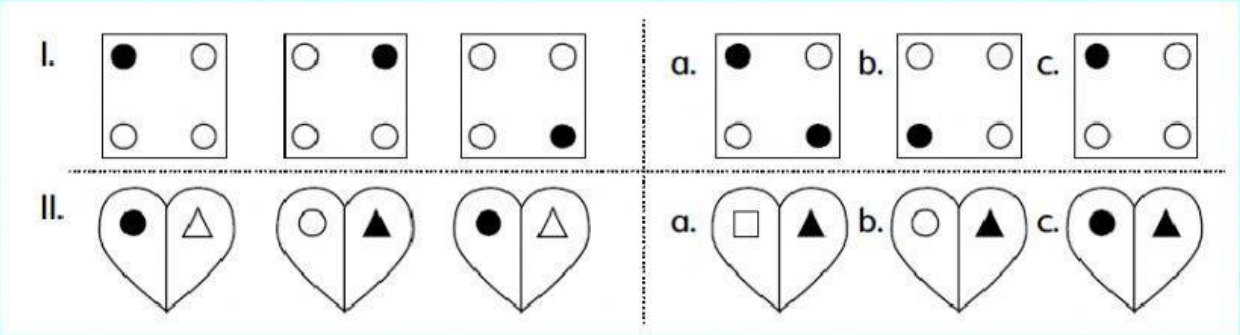

Busca la relación entre las figuras de la izquierda y en el lado derecho marca la figura que continúa la secuencia.

3.

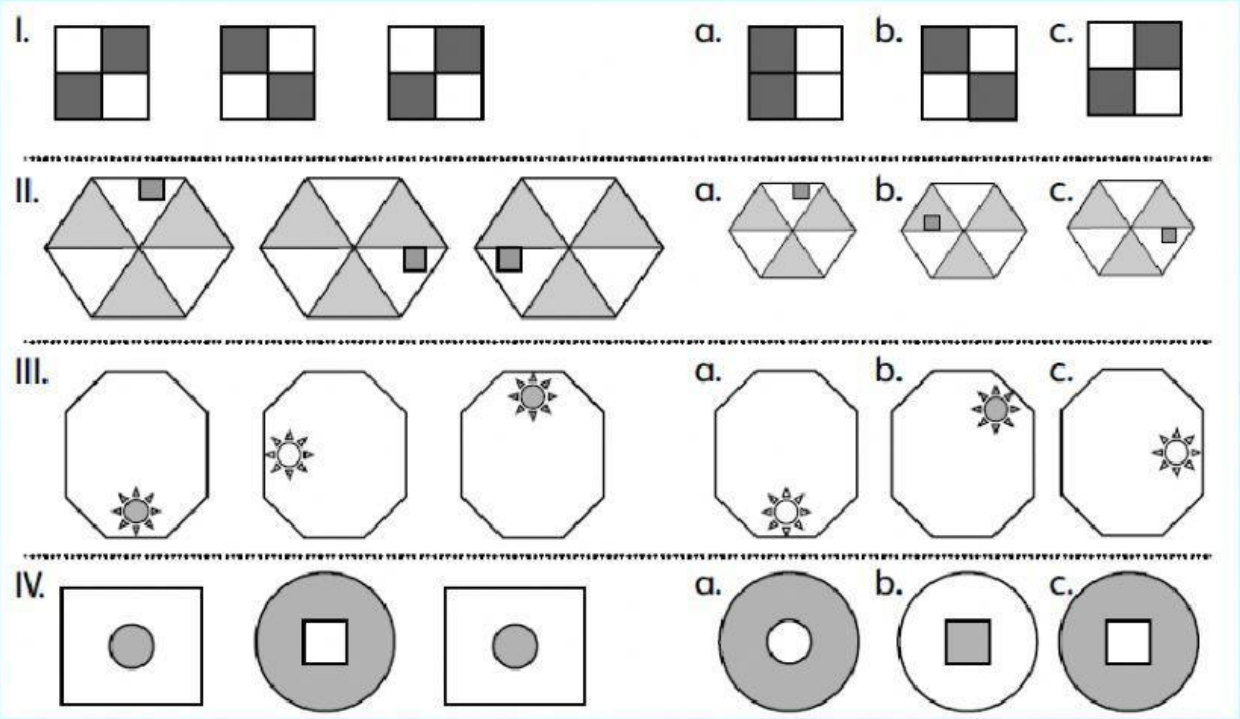

¿Qué figura continúa? Busca y marca la alternativa correcta.

LIVEWORKSHEETS