15.2 SIMILAR TRIANGLES

State if the triangles in each pair are similar. If so, state how you know they are similar and complete the similarity statement.

Match the following

1) 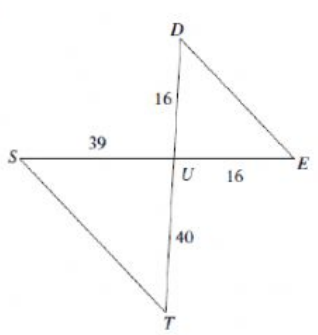	similar; AA similarity:
2) 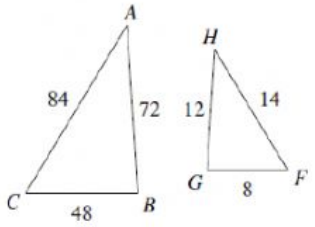	similar; SAS similarity:
3) 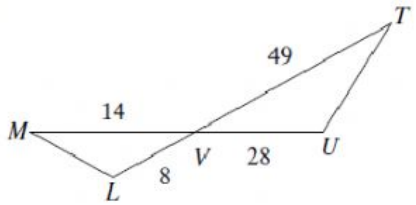	not similar
4) 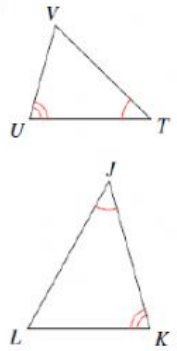	similar; SSS similarity;