1.

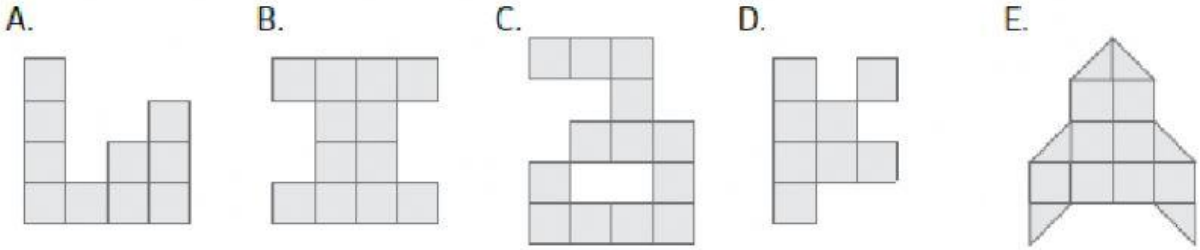

Ordena estas figuras de mayor a menor superficie.

□ > □ > □ > □ > □

2.

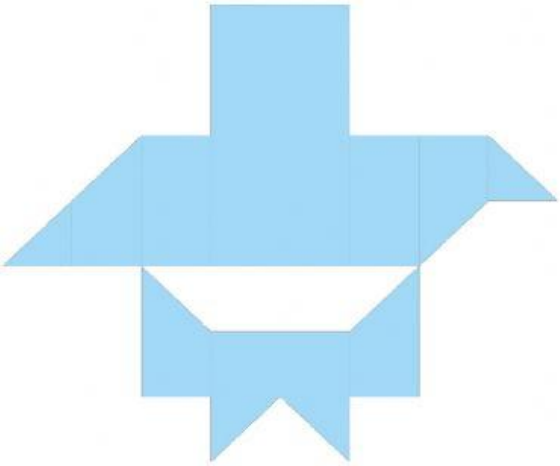

Indica el área de estas figuras:

Área =_____ **Área =_____** **Área =_____**

Área =_____