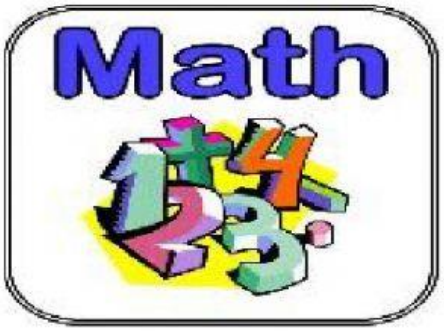

Name: _____

Date: _____

Time Started: _____

Time Ended: _____

Directions: Name the fraction.

1. 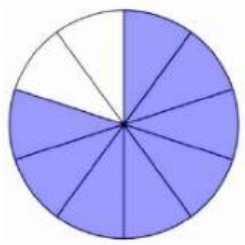

2. 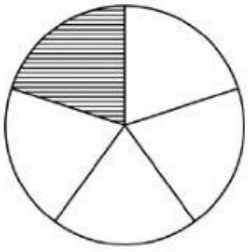

3. 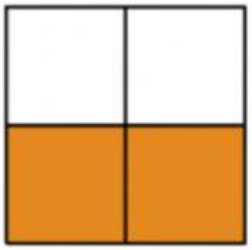

LIVEWORKSHEETS

4. 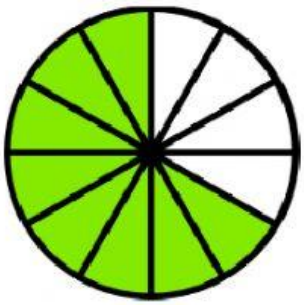

5. 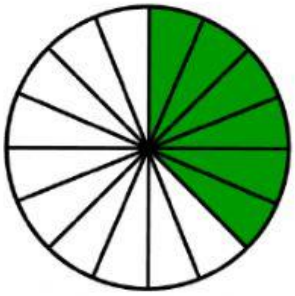

LIVEWORKSHEETS