


SCIENCE



Science

States of Matter

Drag each items from the box below to match their state of matter.

Solid

Liquid

Gas



Drag and drop the words from the wall to complete the sentences.

matter liquid molecule solid
gas

1. Anything that has weight and occupies space is called _____.

2. _____, _____, and _____ are the three states of matter.

3. The tiny particles that make up matter are called _____.


4. Use the words solid, liquid and gas to label each of the diagrams of molecules which represent them.



1. _____.



2. _____.



3. _____.

Solute, Solvent and Solution

Match the word with the example.

Solvent



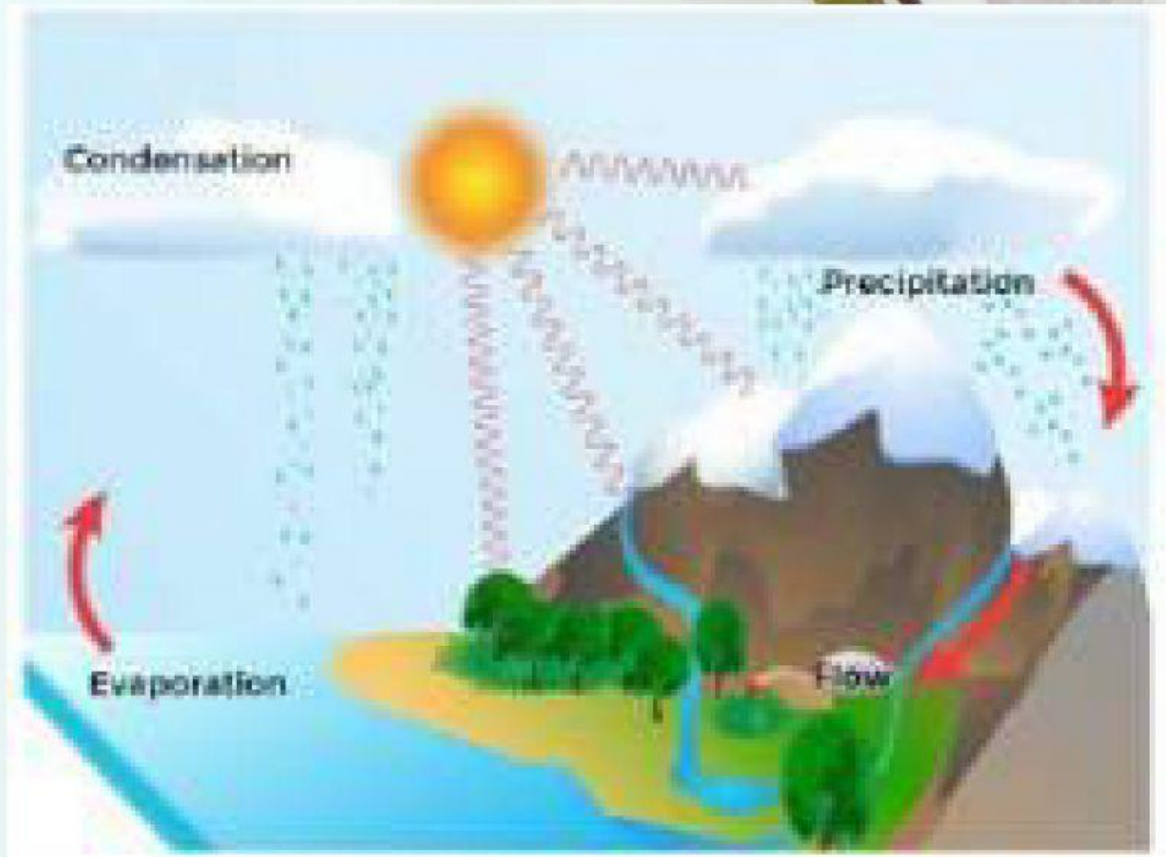
Solute



Solution



Water Cycle



1. The water cycle starts with the energy from the _____.

2. Evaporation is when _____.

3. The water that falls from the clouds is _____.

4. The water cycle is _____.

5. The stages of the water cycle are: _____.

Fish Farming

Match the pictures of fish farming to its correct name.



Tilapia pond



Fish Tank



Cage Farming