# Coin Names & Values

Write each coin name and value in the table

| Coin | Name | Value |
|---|---|---|
| 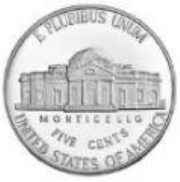 | | ¢ |
| 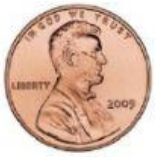 | | ¢ |
| 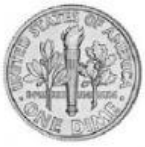 | | ¢ |
| 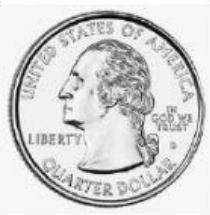 | | ¢ |

LIVEWORKSHEETS
LIVEWORKSHEETS

| | | |
|---|---|---|
| 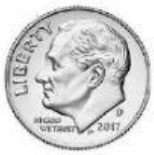 | | ¢ |
| 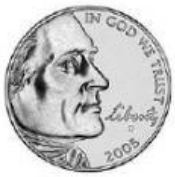 | | ¢ |

How many pennies make a nickel?

How many nickels make a dime?

How many nickels make a quarter?

LIVEWORKSHEETS
LIVEWORKSHEETS