Coin Names & Values

Write each coin name and value in the table

Coin	Name	Value
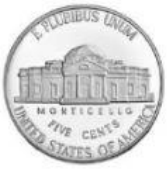		¢
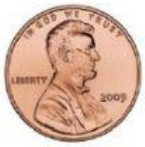		¢
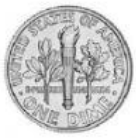		¢
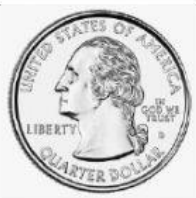		¢

LIVEWORKSHEETS

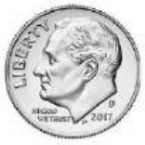		¢
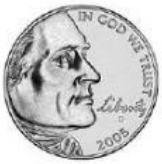		¢

How many pennies make a nickel?

How many nickels make a dime?

How many nickels make a quarter?

LIVEWORKSHEETS