Name -			
Phase 1– Foundation Numeracy **Class Worksheet -9**			
Stage-	Beginner	Grade-	1
Conceptual Area -	Operations on Number System	Topic-	Addition

A. Add the following items to get the total number

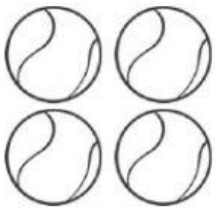

+

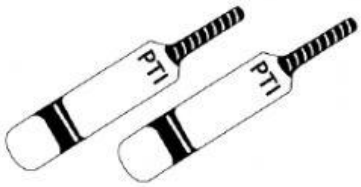

= 6

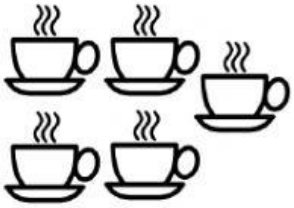

+

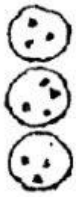

= ☐

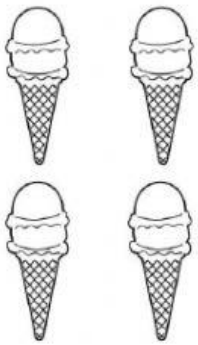

+

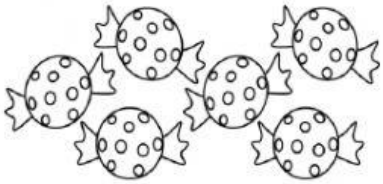

= ☐

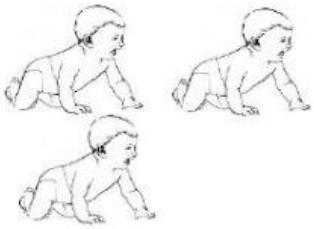

+

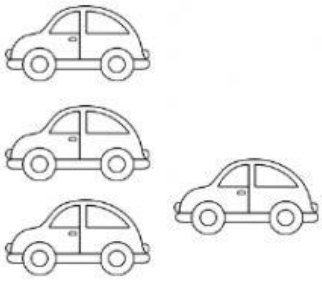

= ☐

LIVEWORKSHEETS

LEARNING LINKS FOUNDATION

WORKSHEET

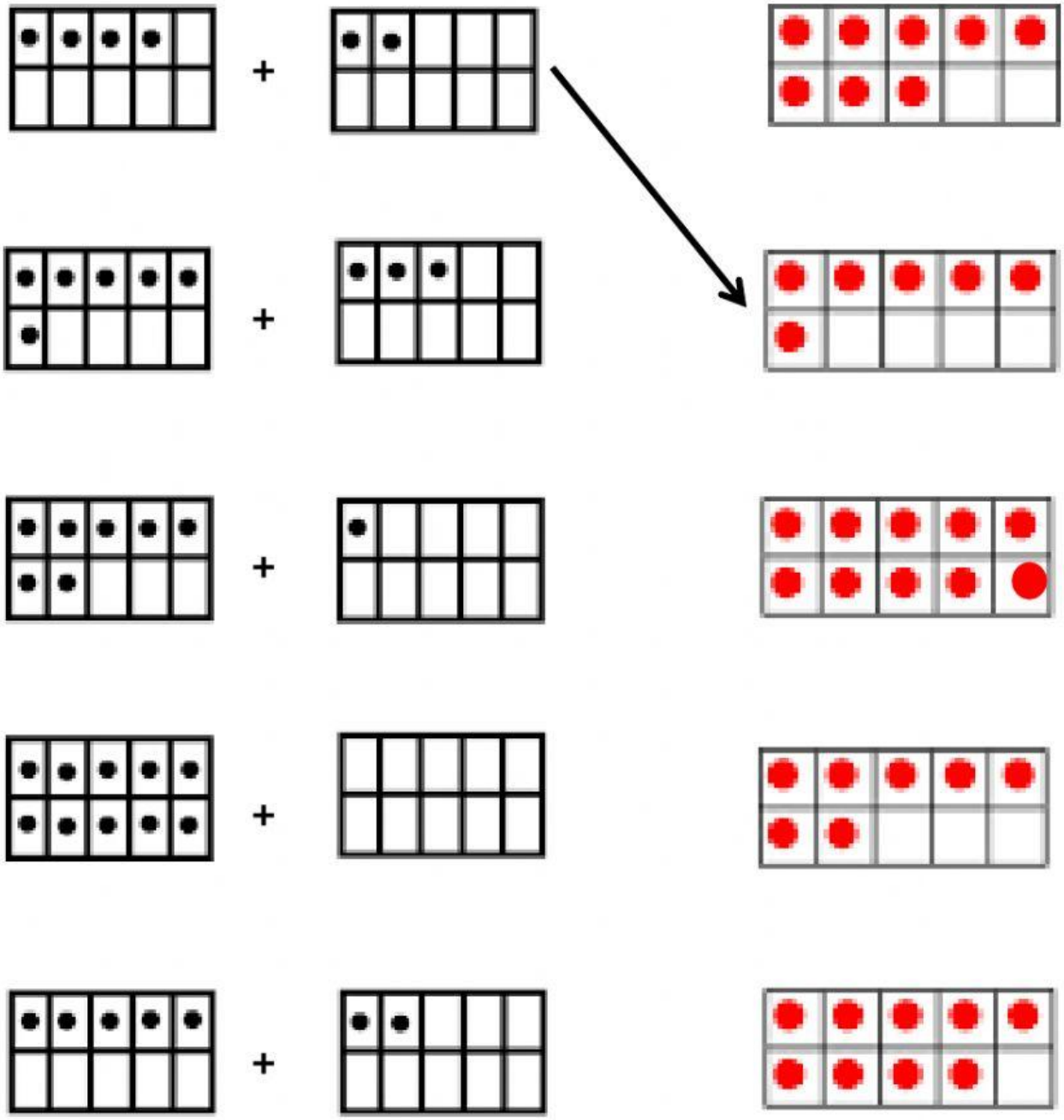

B. Match the 10 frame cards on the left to their answer on right

©Learning Links Foundation

LIVEWORKSHEETS