Understanding Mass and Weight

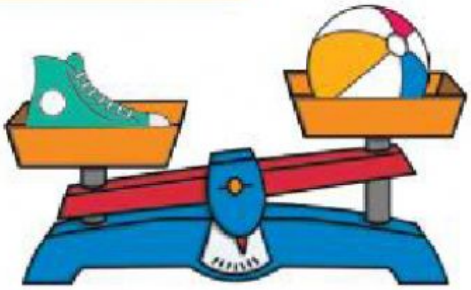

Complete the sentences.

The _____ is heavier than the _____ .

The _____ is lighter than the _____ .

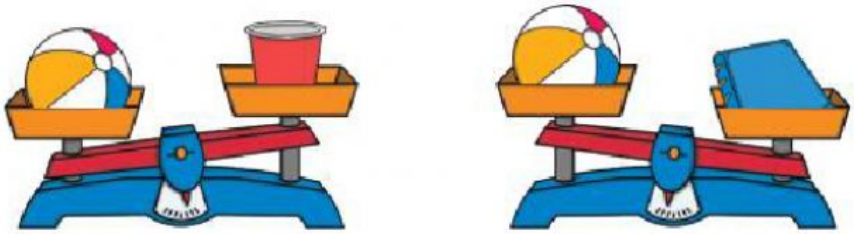

True or false?

The ball is heavier than the cup.

The ball is heavier than the book.

The ball is lighter than the cup.

The ball is lighter than the book.

LIVEWORKSHEETS

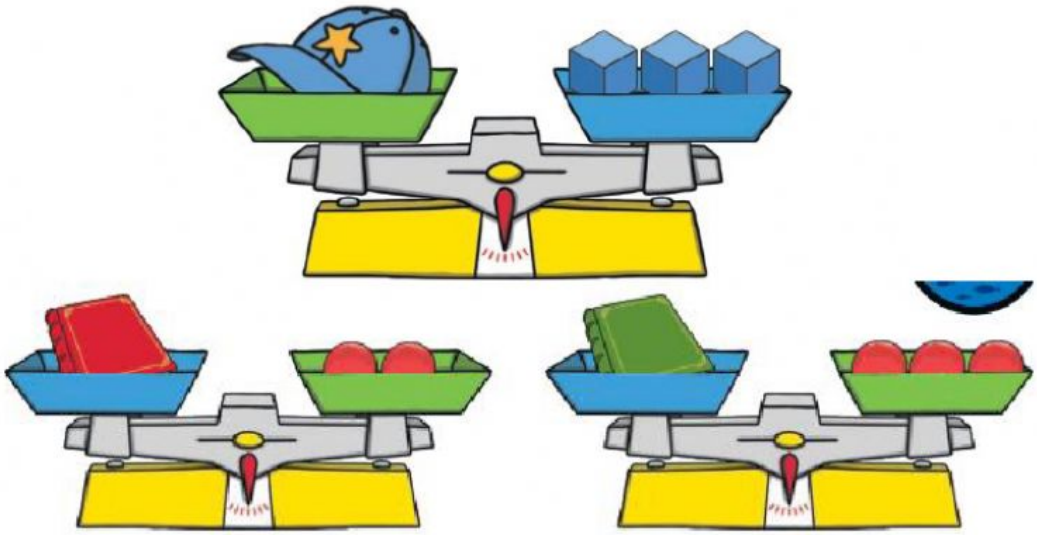

The cap has the same mass as _____ cubes.

True or False?

The red book is heavier than the green book.

The green book is lighter than the red book.

The books have the same mass.

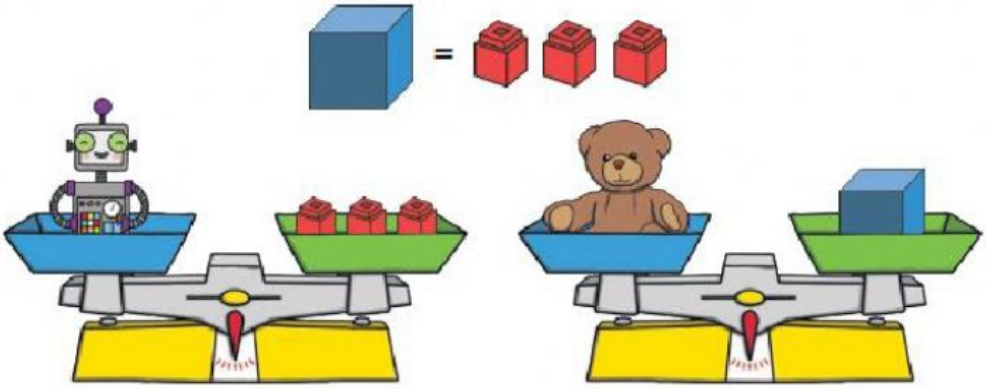

The robot is heavier than the bear.

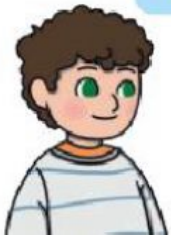

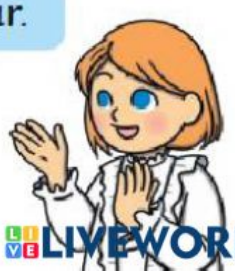

What do you think?

LIVEWORKSHEETS

How many cubes have the same mass as the purple cup?

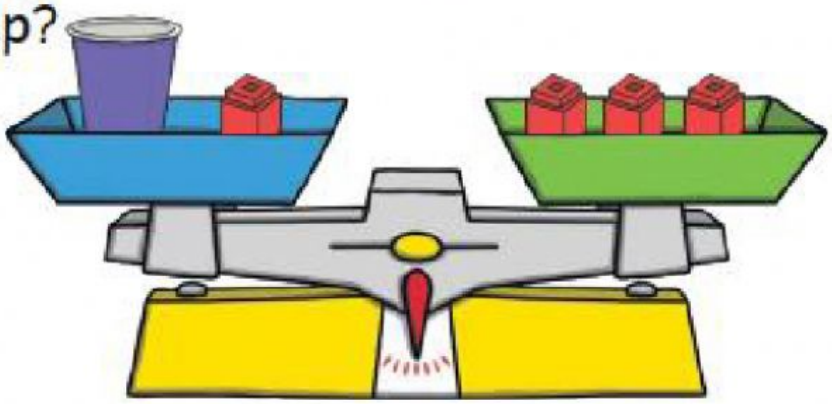

The purple cup has the same mass as ____ cubes.

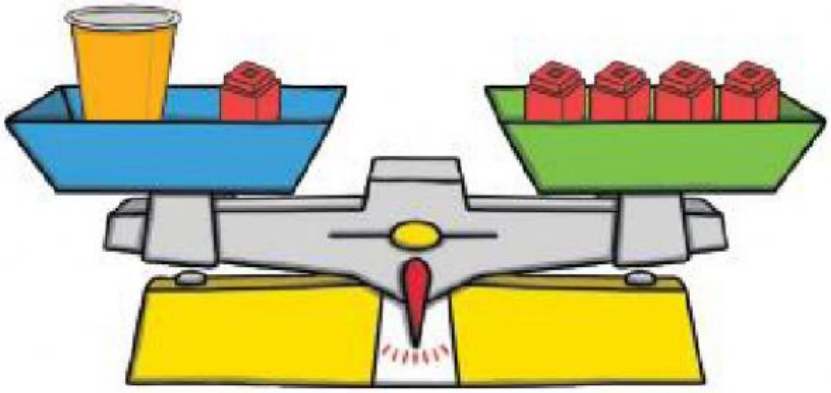

Is the yellow cup lighter than the purple cup?

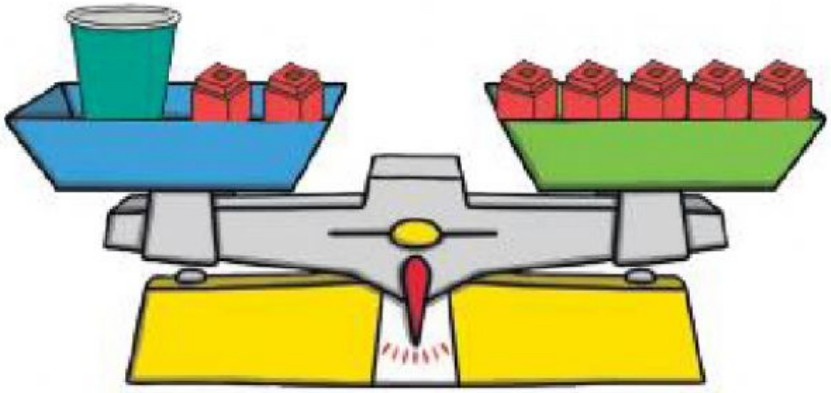

Is the green cup heavier than the purple cup?

LIVEWORKSHEETS