Name -			
Phase 1– Foundation Numeracy **Class Worksheet -6**			
Stage-	Beginner	Grade-	1
Conceptual Area -	Number System	Topic-	Place Value

WRITE THE FOLLOWING AS TENS AND ONES

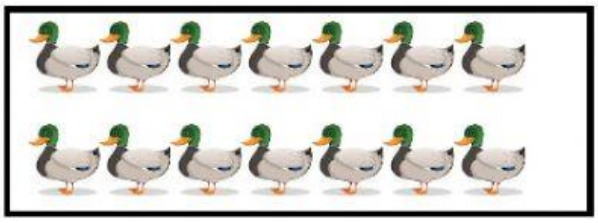

TENS	ONES

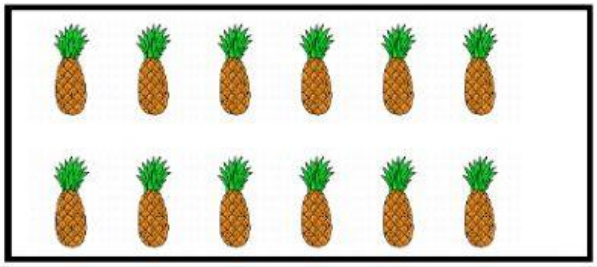

TENS	ONES

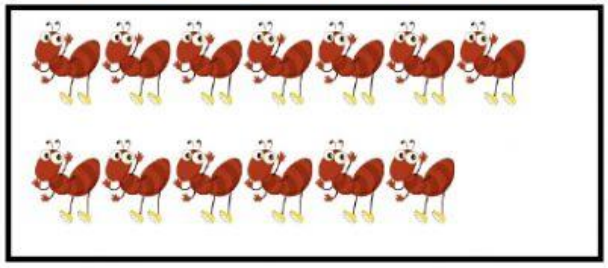

TENS	ONES

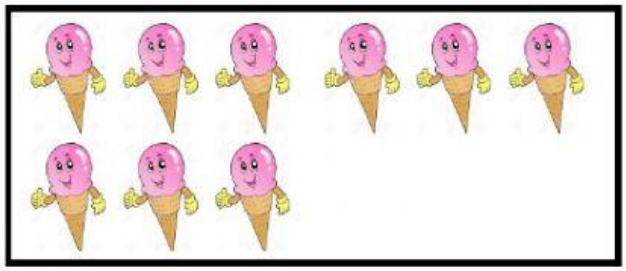

TENS	ONES

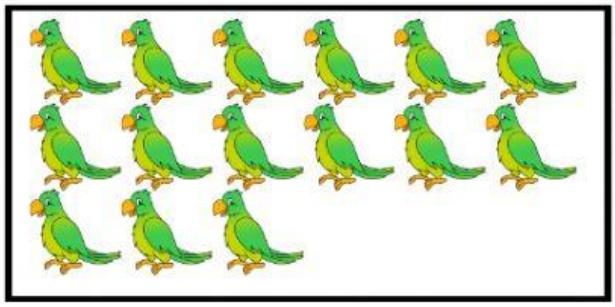

TENS	ONES

LIVEWORKSHEETS