Junior High 2 Biology

Worksheet 1/Unit 2 Lesson 1

Animal and Plant Cell

Name :_____ **Marks** : _____

Class : _____ **Date** : _____

PART 1 The Structure of Animal and Plant Cell

Animal Cell Structure

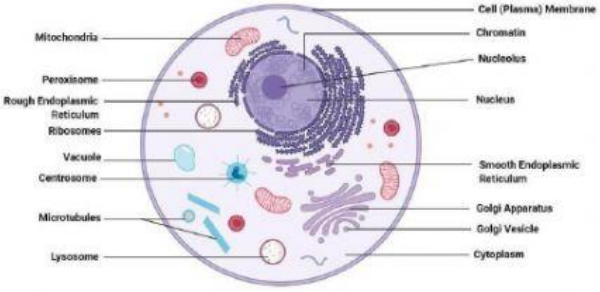

Figure: Animal Cell Structure, Image Copyright © Sagar Aryal, www.microbenotes.com

Plant Cell Structure

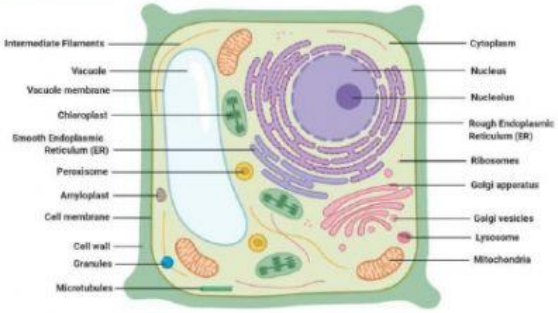

Figure: Plant Cell Structure, Image Copyright © Sagar Aryal, www.microbenotes.com

1. Give **tick** for organelles that present in each cell

Organelle	Animal	Plant	Function
Cell wall 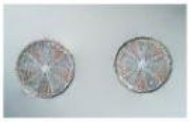			
Cell membrane			
Cytoplasm			
Nucleus 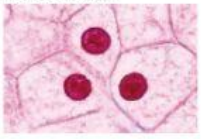			

LIVEWORKSHEETS

Organelle	Animal	Plant	Function
Vacuole (large/small)			
Ribosomes			
Mitochondria 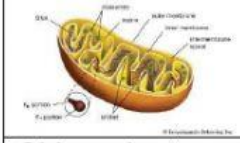			
Chloroplast 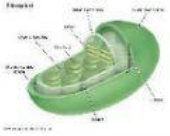			

PART 2

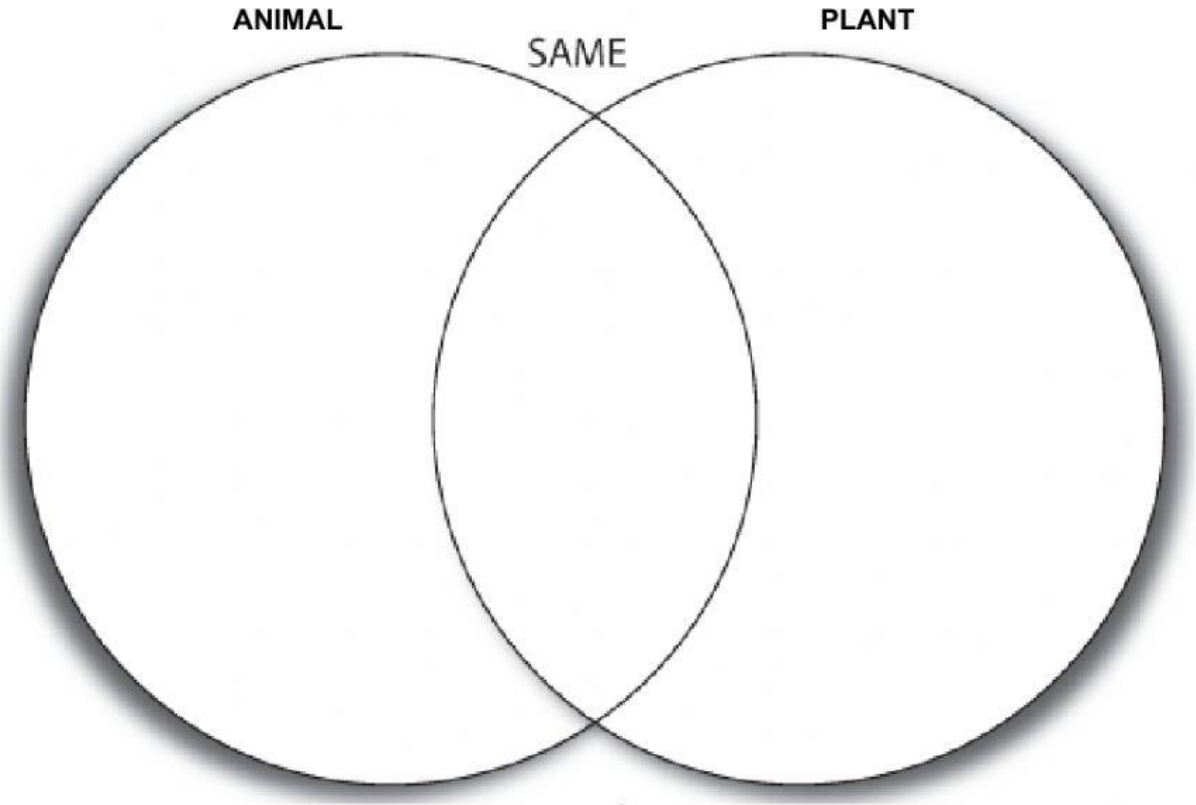

Compare the structure of the animal and the plant cell, write in the diagram below.

LIVEWORKSHEETS