LESSON 25. THE MID-TERM TEST

1.

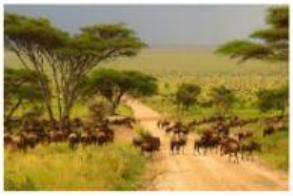

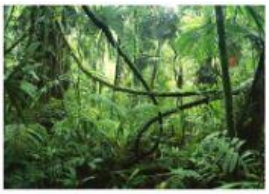

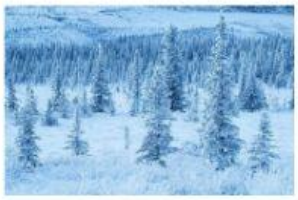

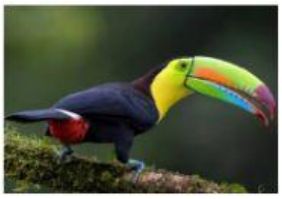

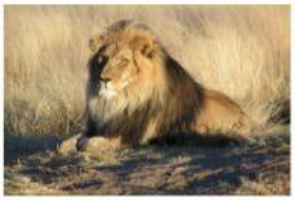

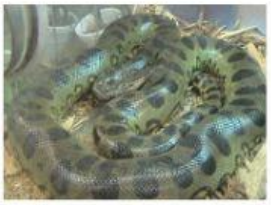

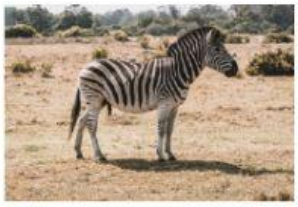

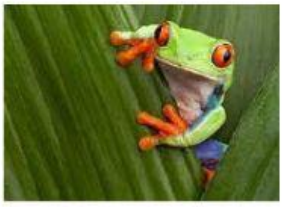

SELECT THE ANIMALS AND PLANTS THAT BELONG TO THE RAINFOREST.

2. FIND THE CHARACTERISTICS OF EACH ANIMALS.

ANIMALS	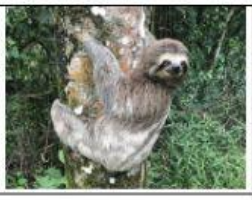	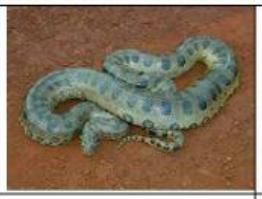	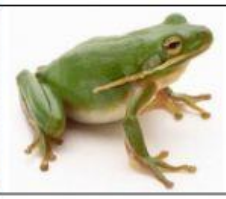	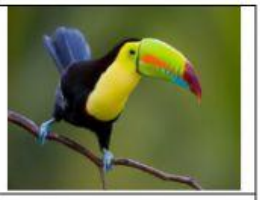
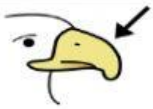 Beak				
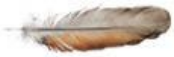 Feathers				
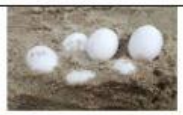 Lay eggs				
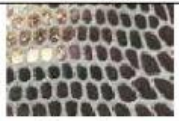 Scales				
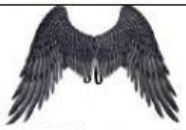 Wings				

3.

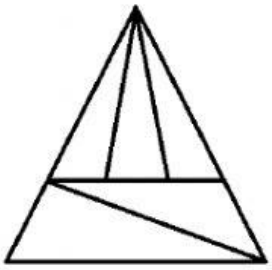

HOW MANY OF TRIANGLES IN THIS SHAPE?

LIVEWORKSHEETS

4.

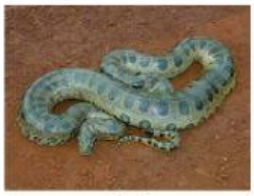

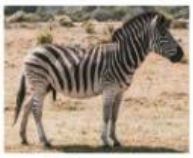

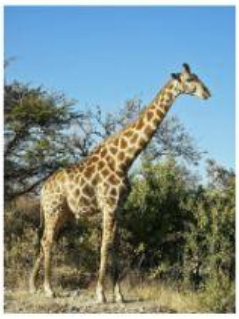

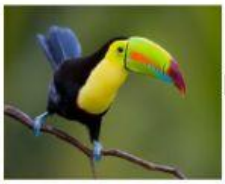

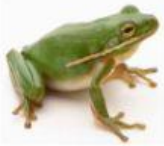

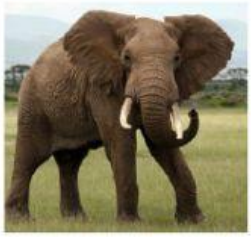

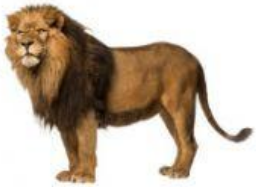

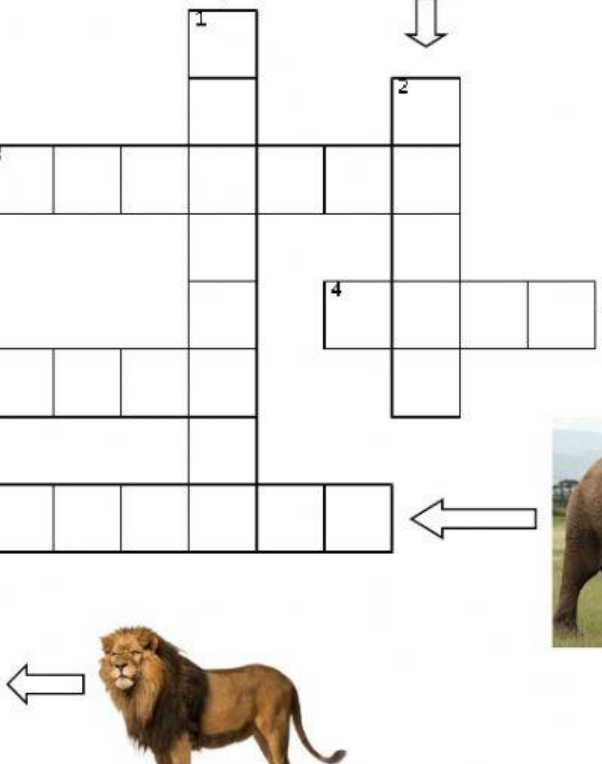

CROSSWORD PUZZLE.

LIVEWORKSHEETS