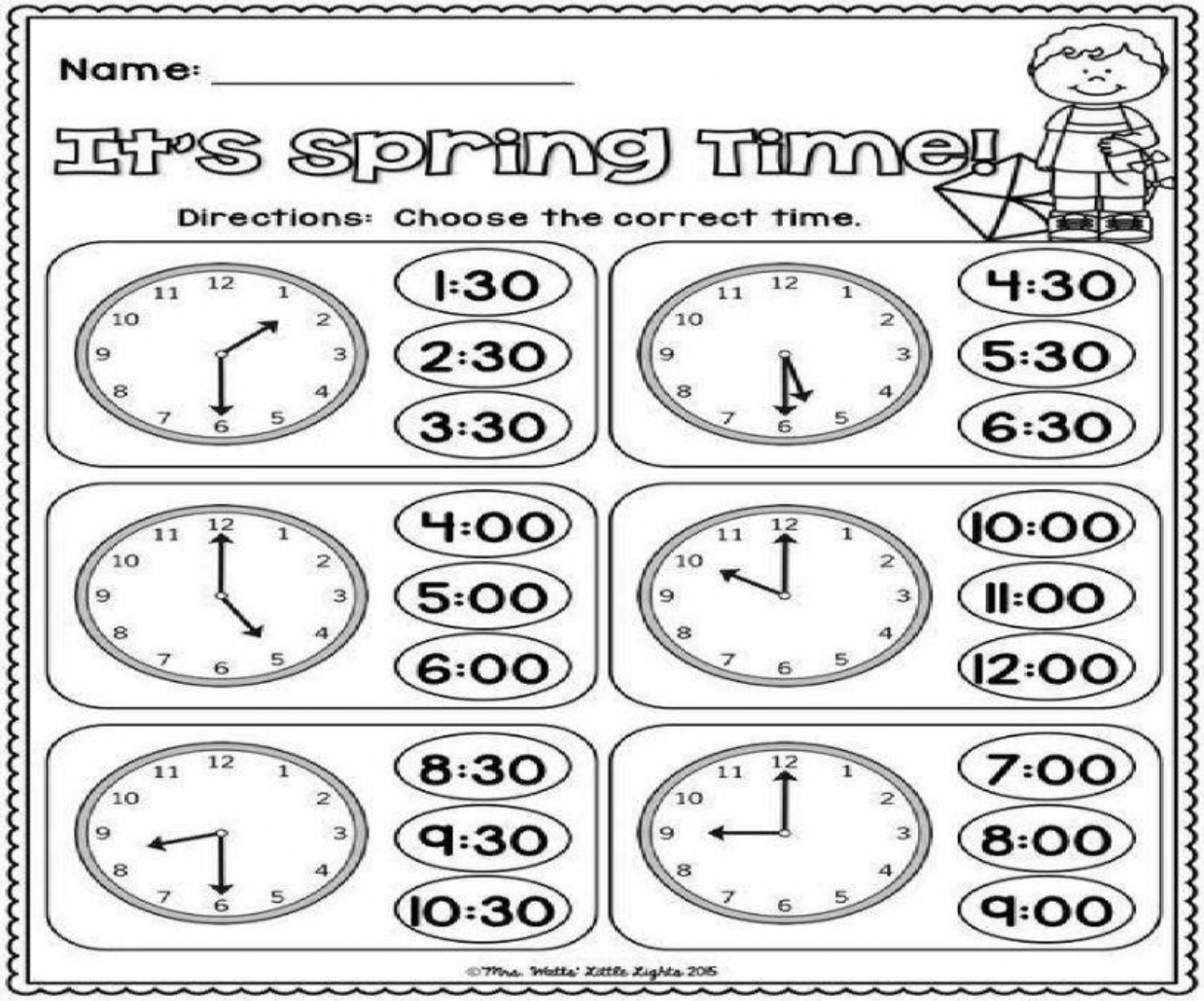

Watch the video on Telling Time to the Hour and Half Hour. Complete worksheet below.

Name: _____

It's spring Time!

Directions: Choose the correct time.

1:30 2:30 3:30

4:30 5:30 6:30

4:00 5:00 6:00

10:00 11:00 12:00

8:30 9:30 10:30

7:00 8:00 9:00

©Mrs. Watts' Little Lights 2015

LIVEWORKSHEETS