NEW TIME SIGNATURES

Name:

Instructions: Complete the sentences below.

1. What does the top number of the time signature tell you?

2. What does the bottom number of the time signature tell you?

3. What is another way of drawing the time signature $\frac{2}{2}$?

LIVEWORKSHEETS

NEW TIME SIGNATURES

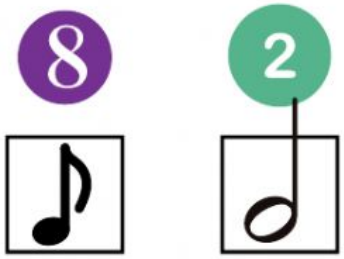

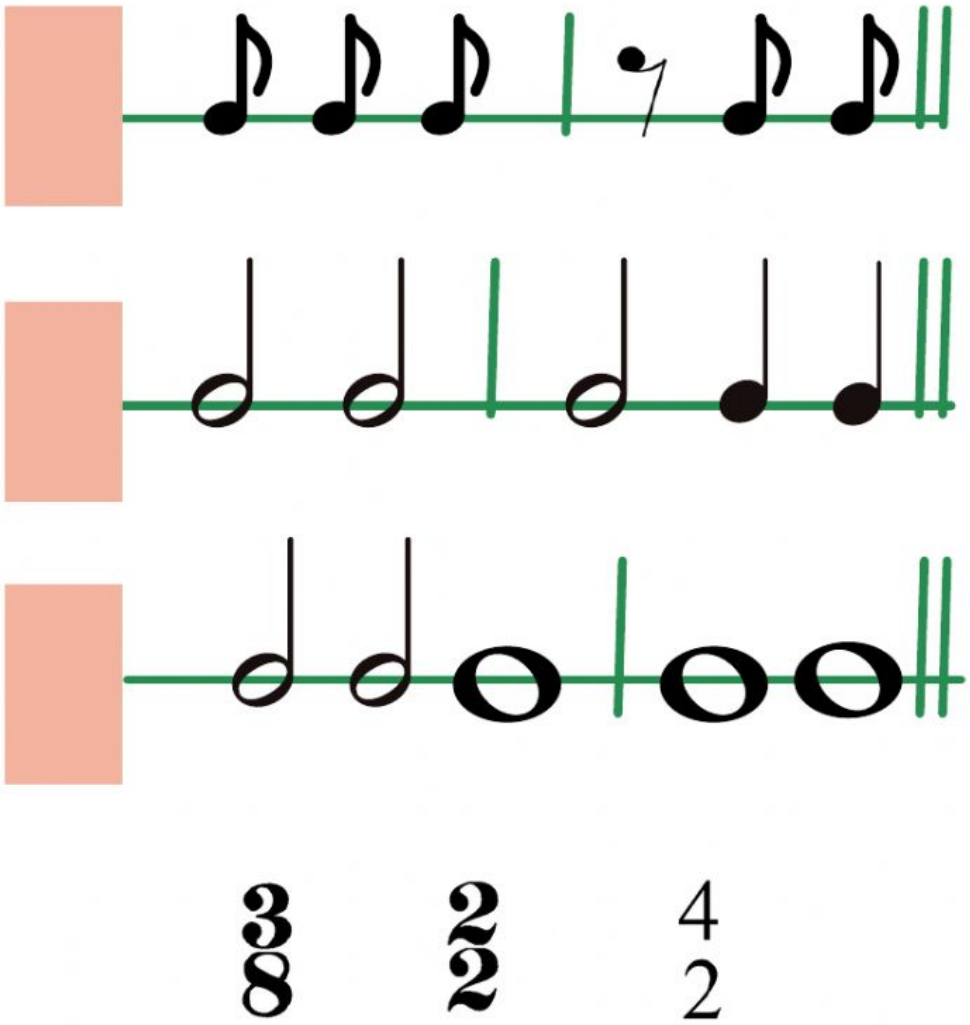

Instructions: Drag the correct time signature below to match the rhythm in the pink box.

LIVEWORKSHEETS