La Consolacion UNIVERSITY PHILIPPINES

Measurement

Directions. Measure how long, tall, and heavy the given pictures are. Count the hands, feet, and stones and click your final answer on the right side of the worksheet.

1.

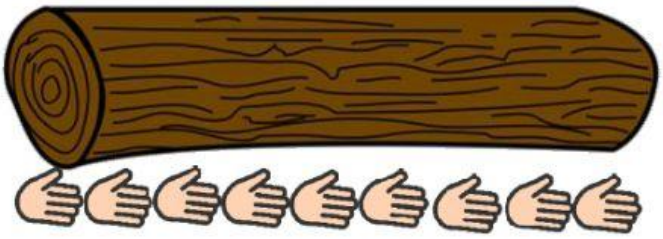

The log is

6 9

long

2.

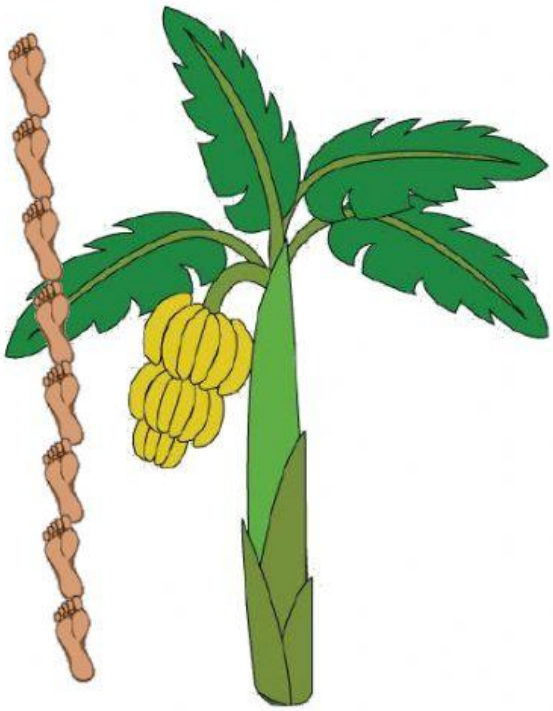

The banana tree is

8 5

tall

3.

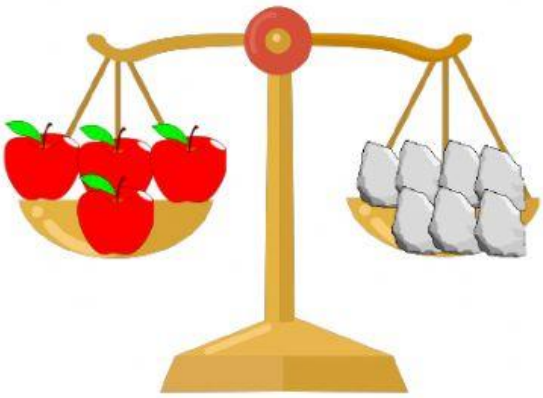

2 apples are

6 7

heavy

LIVEWORKSHEETS