GREENFIELD SCHOOL

Happy School ; an education from the heart within

Cambridge Assessment International Education

Cambridge International School

Cambridge Primary Programme

CAMBRIDGE PRIMARY MATHEMATICS 1

ESTIMATE – COUNT - COMPARING

Name: _____ Date: _____ Class: _____

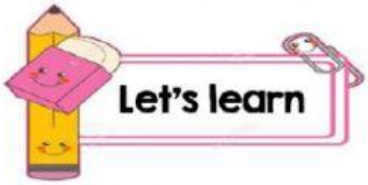

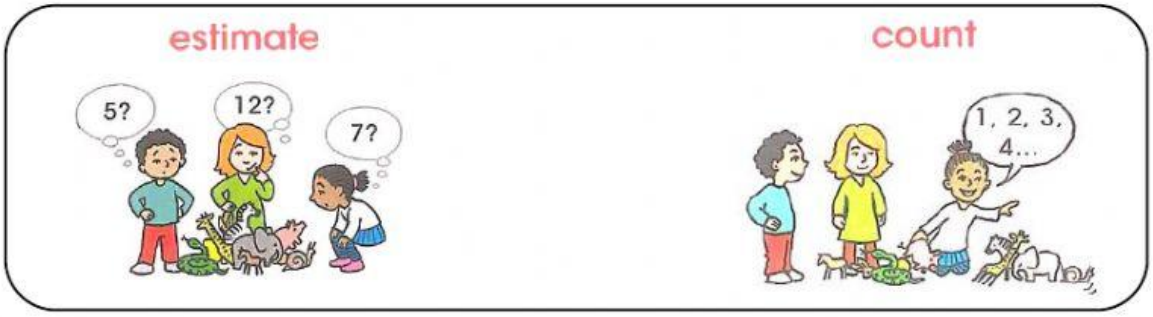

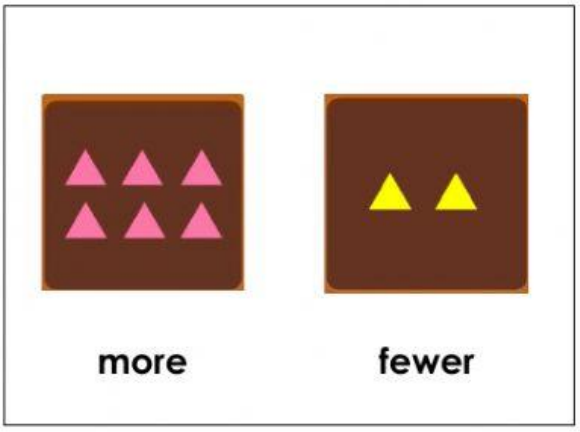

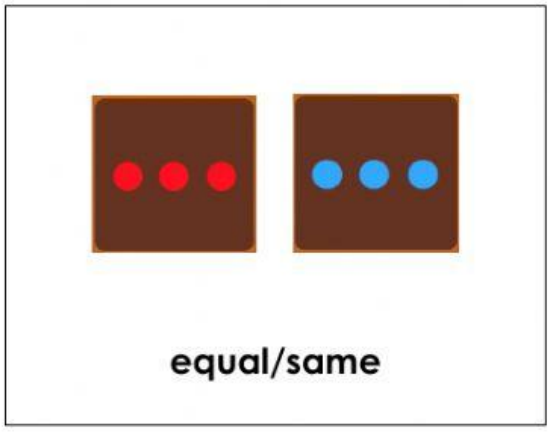

LIVEWORKSHEETS

Let's practice

1. Estimate and count. Then fill in the blank.

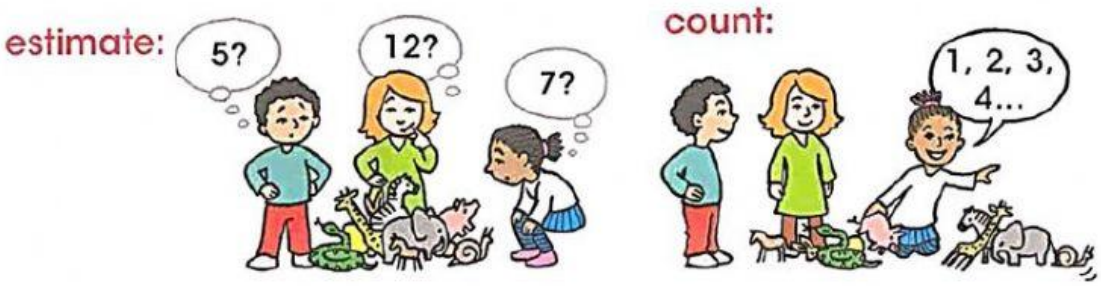

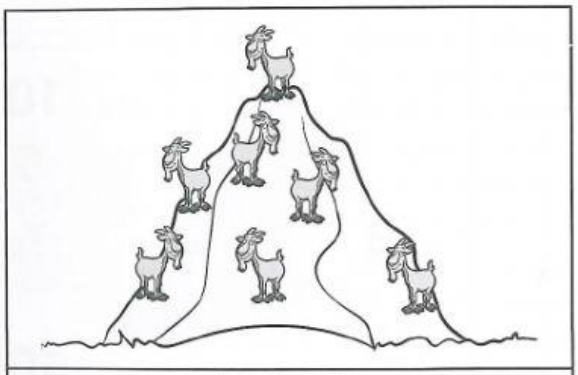

Estimate ☐ Count ☐

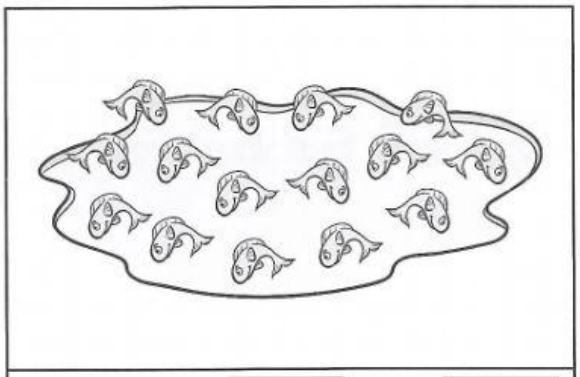

Estimate ☐ Count ☐

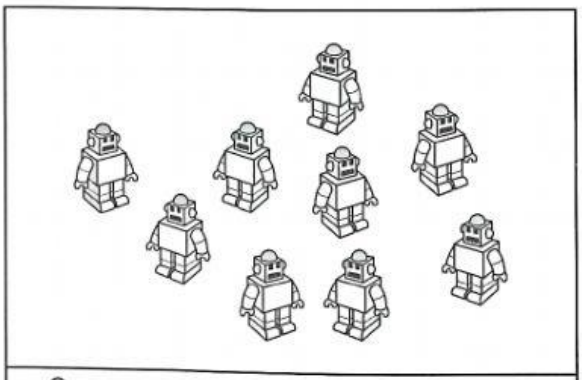

Estimate ☐ Count ☐

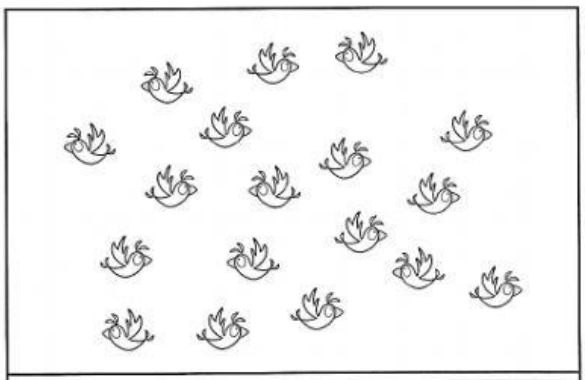

Estimate ☐ Count ☐

LIVEWORKSHEETS

2. Read and tick (✓) the box.

a. Tick (✓) the group that has FEWER flowers.

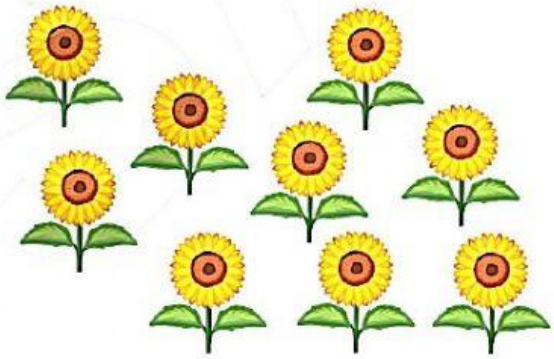

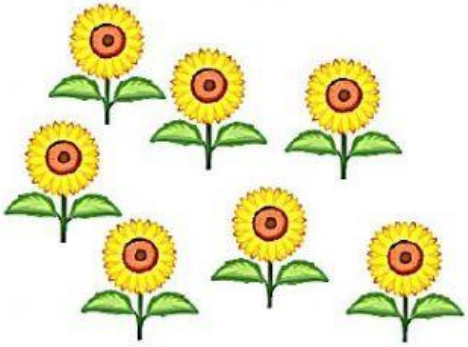

b. Tick (✓) the group that has MORE stars.

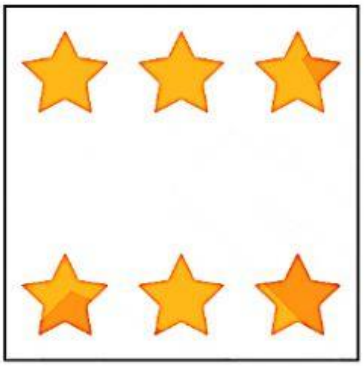

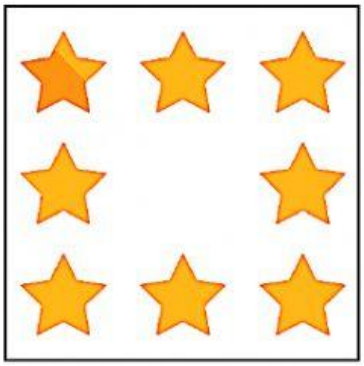

c. Tick (✓) the groups that have the SAME number of objects.

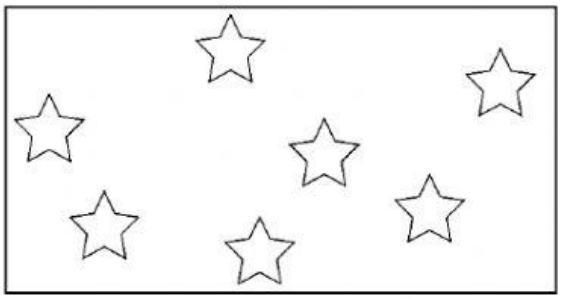

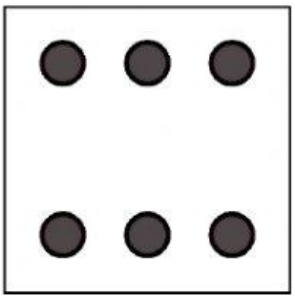

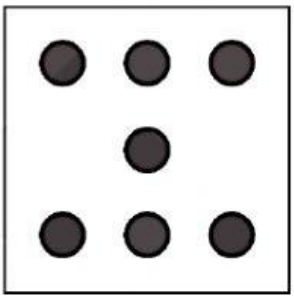

LIVEWORKSHEETS

3.

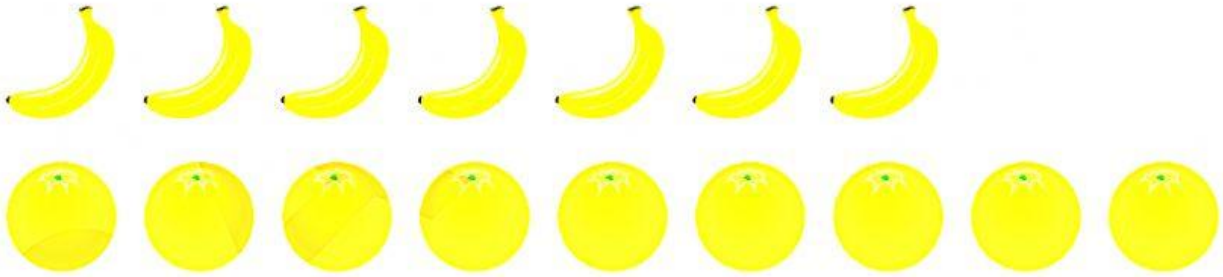

Complete the sentences.

There are _____ .

There are _____ .

There are more _____ than _____,

so there are fewer _____ than _____.

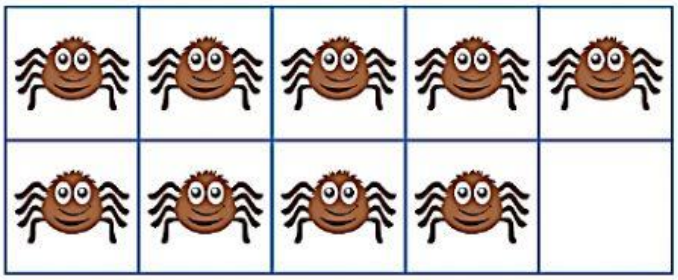

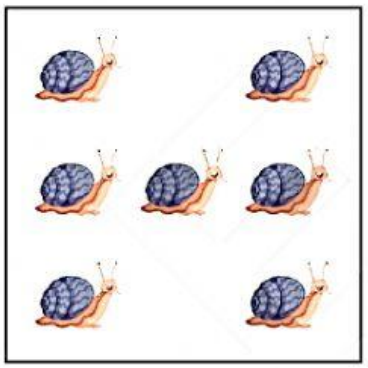

There are _____ .

There are _____ .

There are _____ than .

There are _____ than .

LIVEWORKSHEETS