Name: _____

Mathematics

Intro to Area

Use the grid squares to find the area

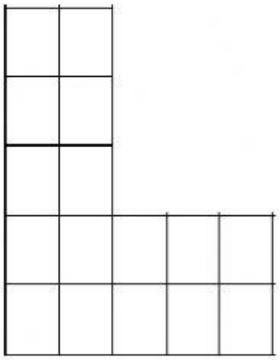

Area: _____

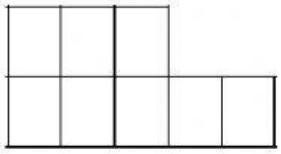

Area: _____

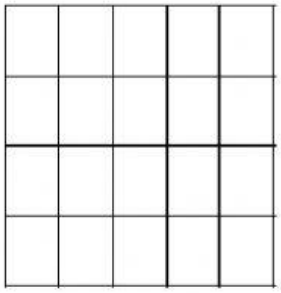

Area: _____

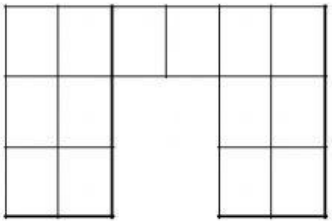

Area: _____

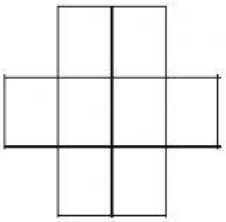

Area: _____

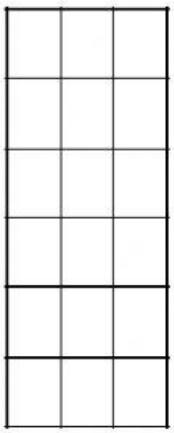

Area: _____