What Time is it?

Directions: Write the time. (For example: 15 minutes past 2 is written as *2:15*)

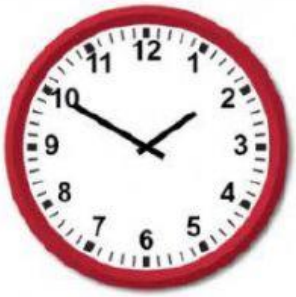	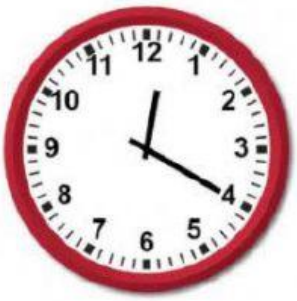	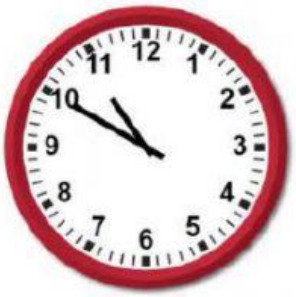
:	:	:
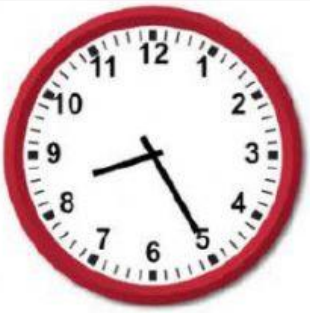	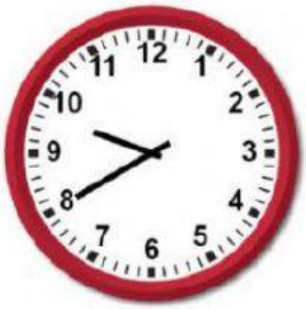	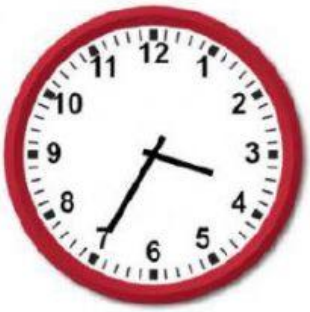
:	:	:
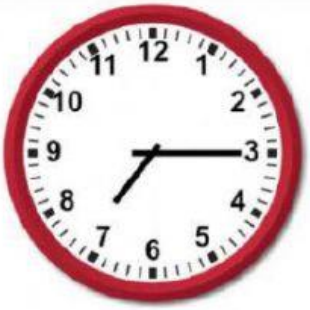	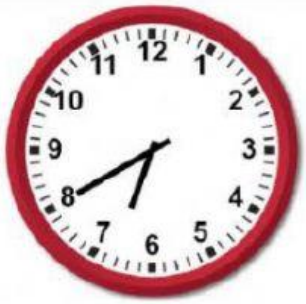	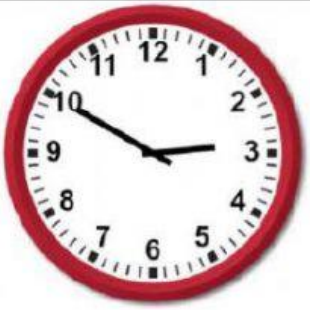
:	:	:

LIVEWORKSHEETS