Name _____ Date _____ 5

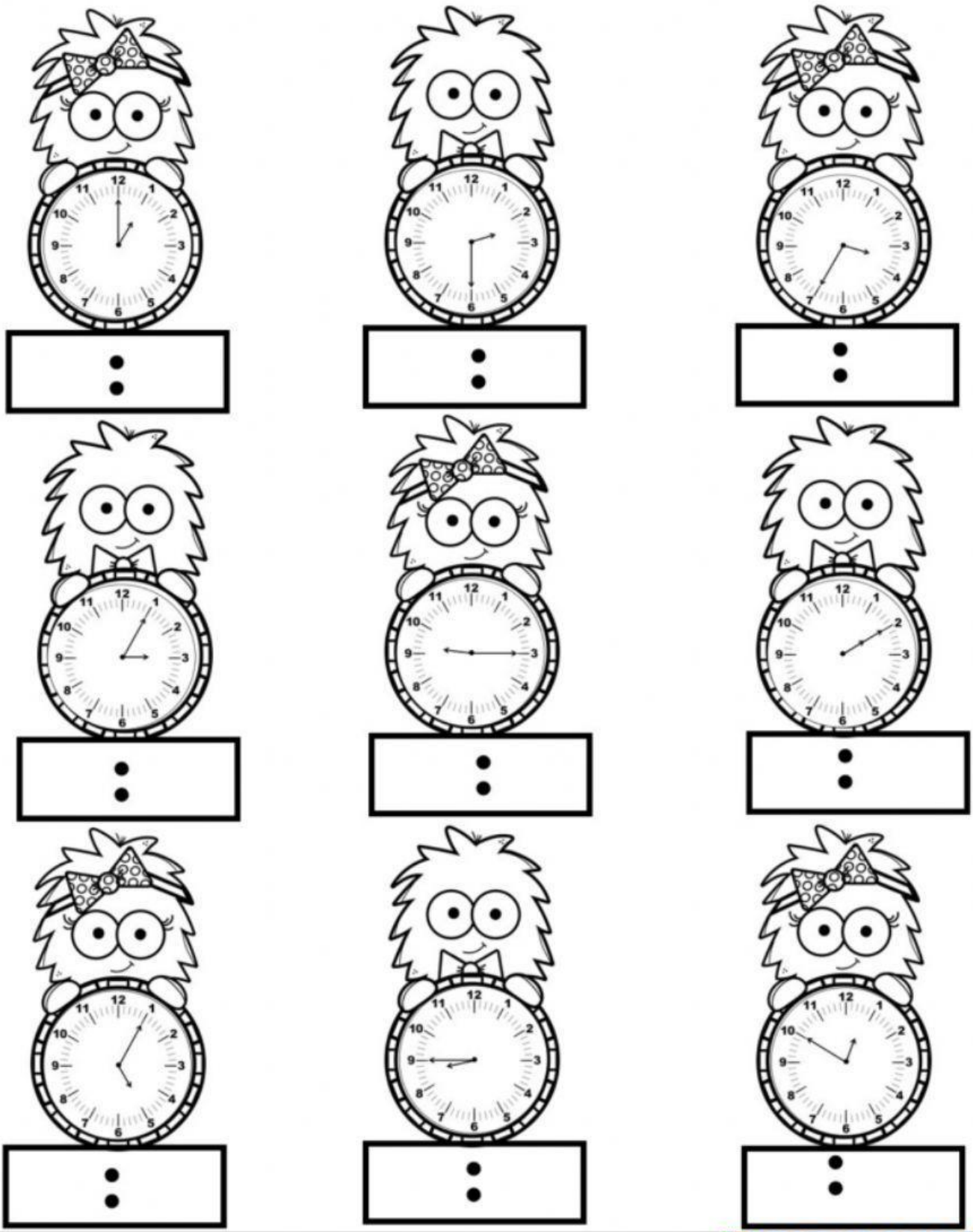

Read the time on each clock. Write the time under each clock.

LIVEWORKSHEETS