LICEO PANAMERICANO
INTERNACIONAL

International Schools Partnership

Name:

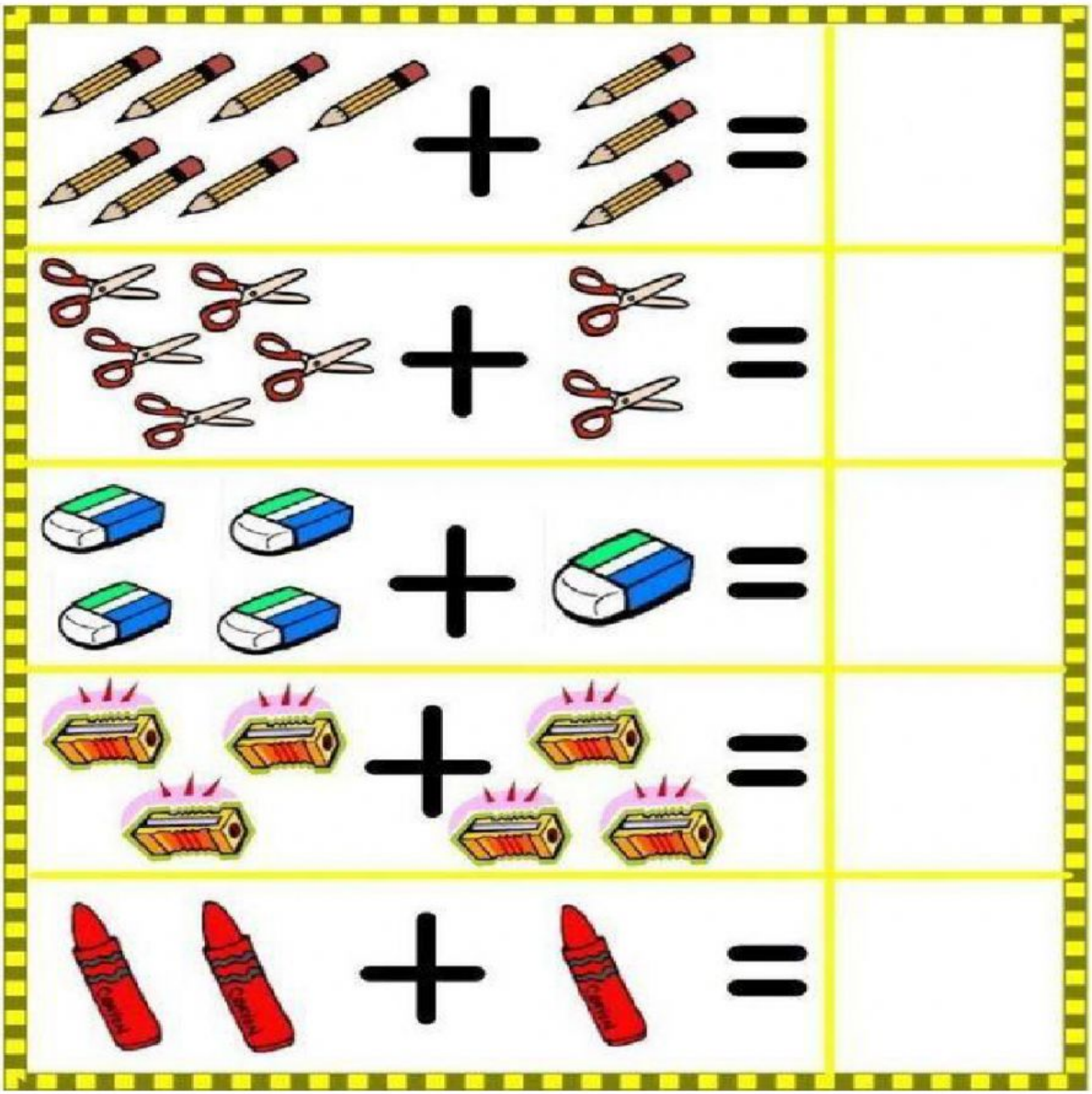

Add up the objects and write down the correct answer!

LIVEWORKSHEETS