Umm Al Arab School
Science Department: Grade 9
2021 / 2022
Topic: Work and Machines

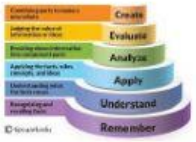

Instructions: Decide if work is done on the box.

Example	Direction of force	Direction of motion	
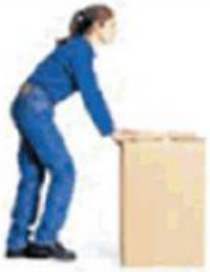	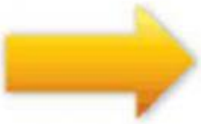	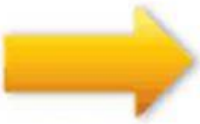	Is work done?
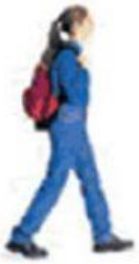	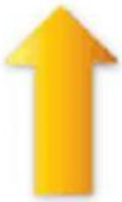	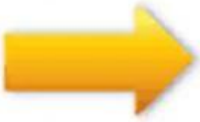	Is work done?
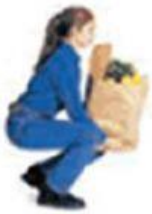	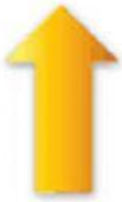	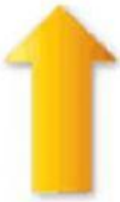	Is work done?
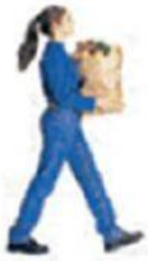	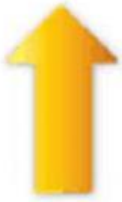	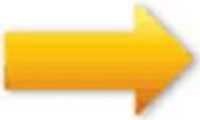	Is work done?

LIVEWORKSHEETS