Match each system with the corresponding picture:

Excretory system	Circulatory system	Respiratory system	Digestive system

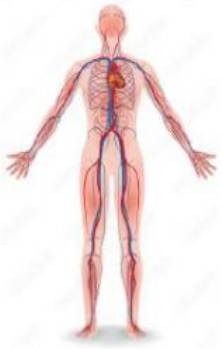	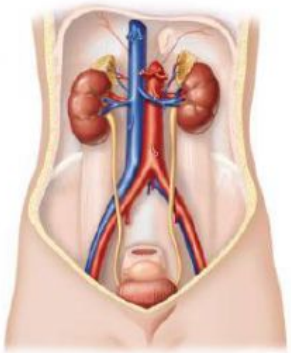
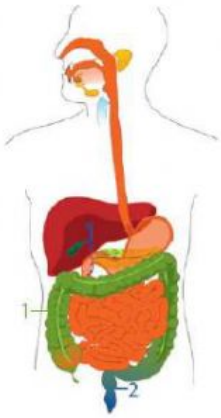	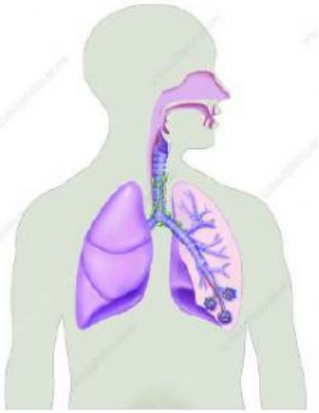

What **healthy habits** are related to the following systems?

Digestive system

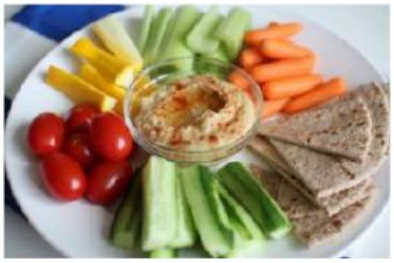	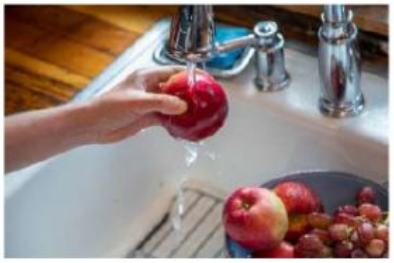
_____	_____

LIVEWORKSHEETS

Respiratory system

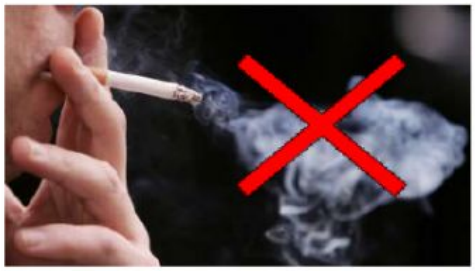

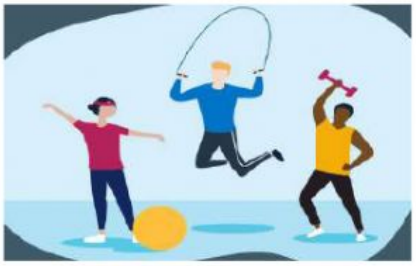

Excretory system

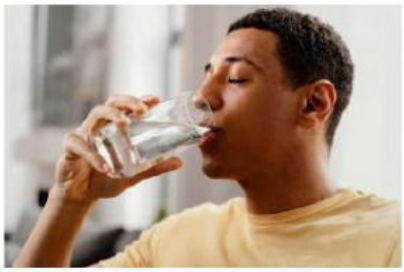

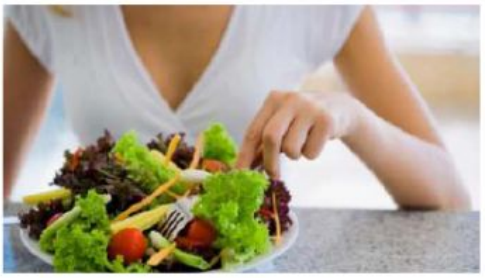

Circulatory system

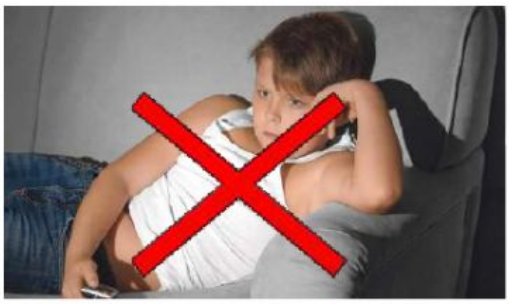

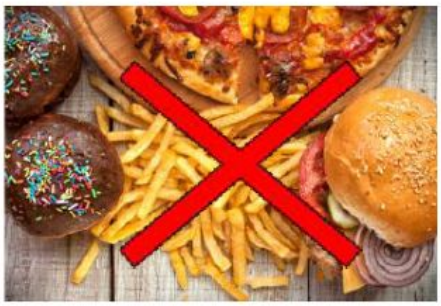

LIVEWORKSHEETS