Name: _____

Adding

Count each set of objects on each line and write it.
Add them and write the sum in the box

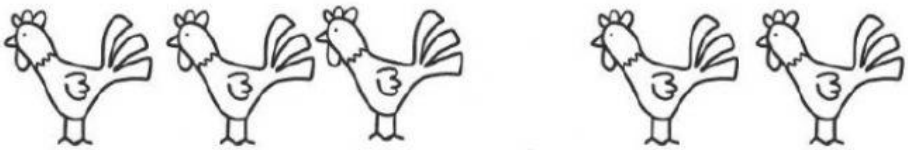

_____ + _____ = _____

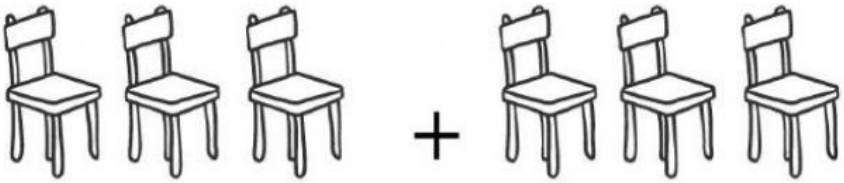

_____ + _____ = _____

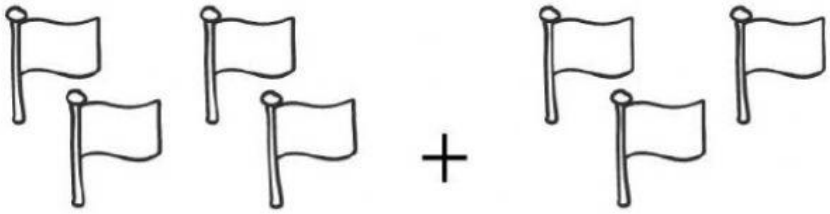

_____ + _____ = _____

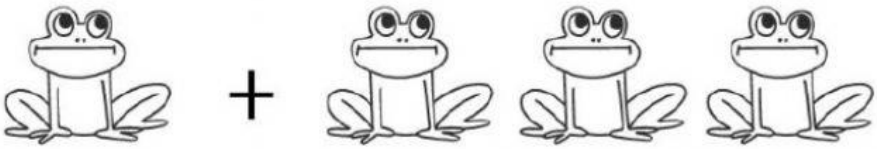

_____ + _____ = _____

LIVEWORKSHEETS

Name: _____

Adding

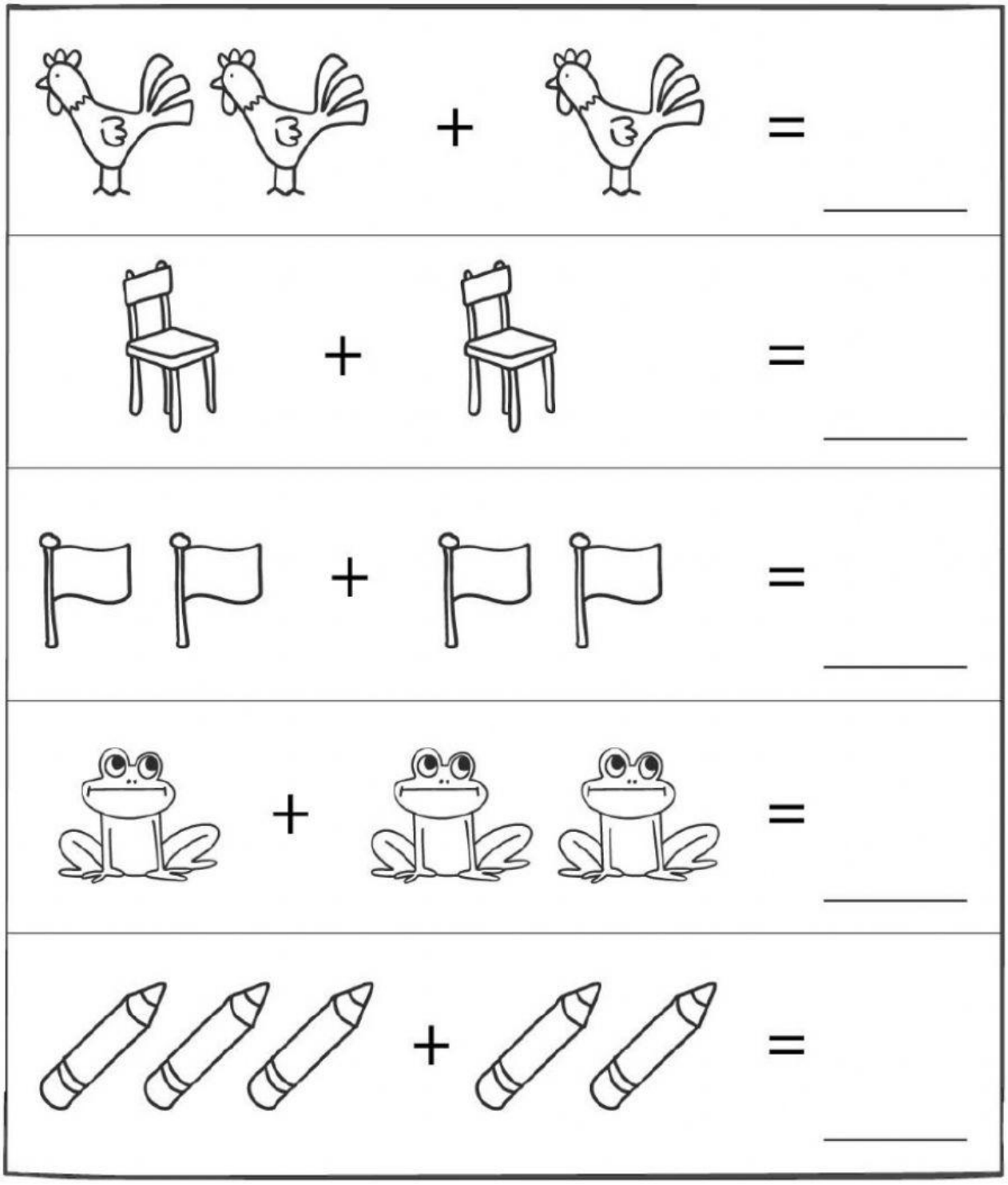

Count the two sets of objects on each line.
Write the sum (total number of objects) on the line.

LIVEWORKSHEETS