BTC Formation School Inc.

Grand Terrace Subdivision
Casili, Consolacion, Cebu

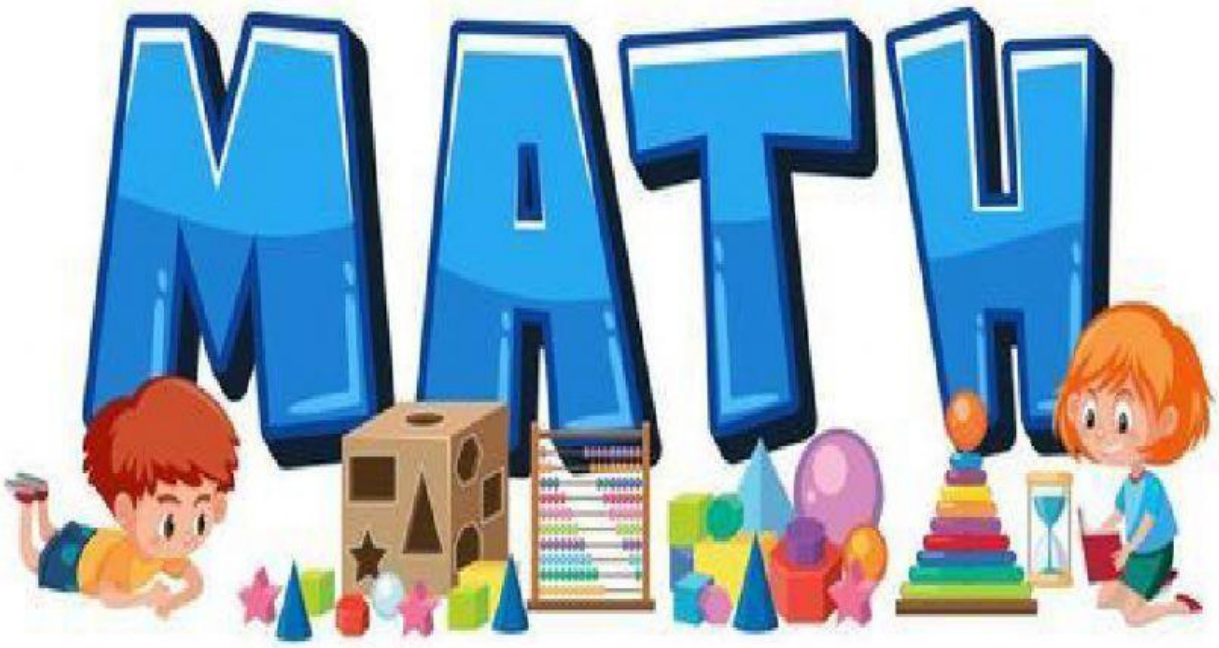

Kinder 2

LIVEWORKSHEETS

ACTIVITY 3

A. Choose the correct answer.

1. Which set shows many?

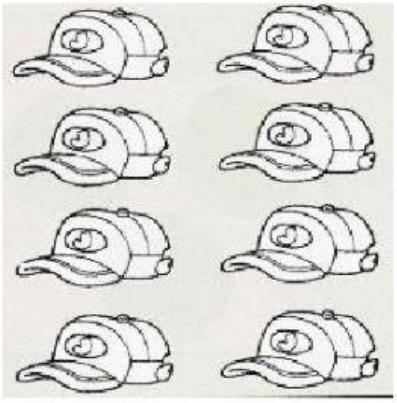

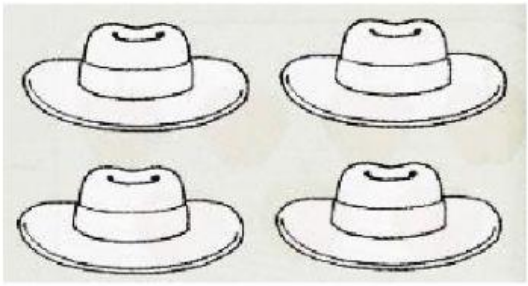

2. Which set is few?

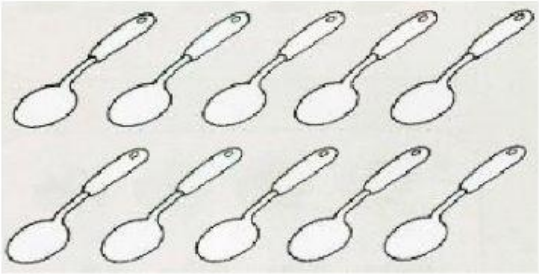

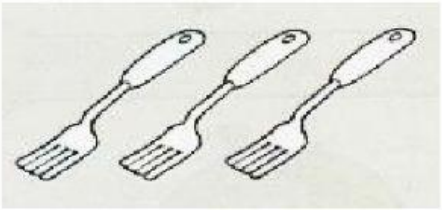

3. Which set shows many?

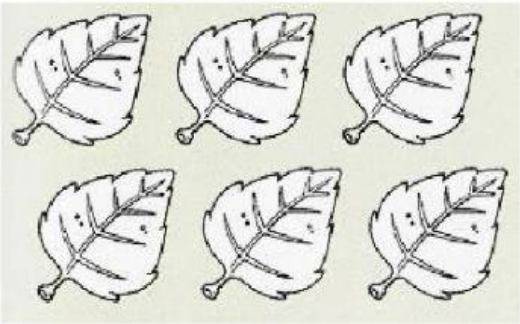

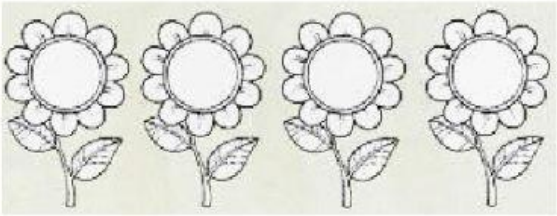

LIVEWORKSHEETS

B. Draw a set with as many as the set on the left. Do this on a short bond paper.

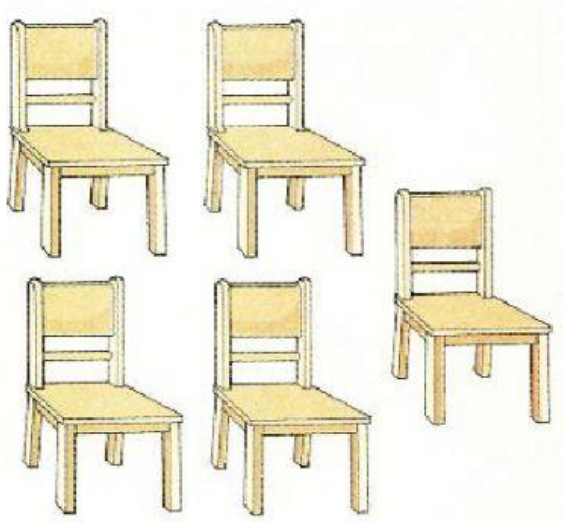	set of tables
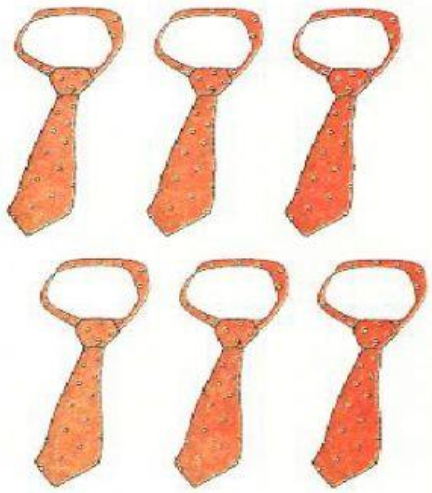	set of ribbons

LIVEWORKSHEETS

ACTIVITY 4

Compare the sets of fruits on the left with the set of vegetables on the right. Type **more than** or **less than** on the line.

1. 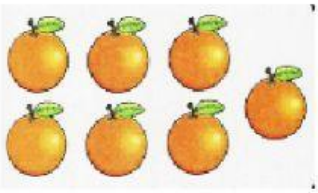 _____ 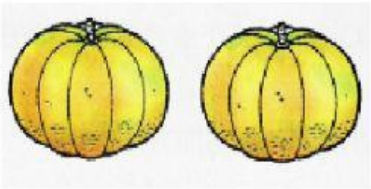

2. 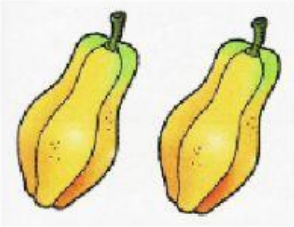 _____ 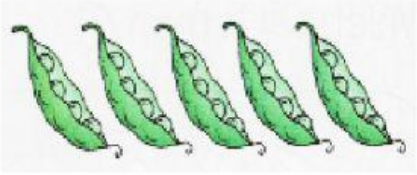

3. 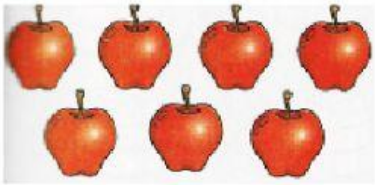 _____ 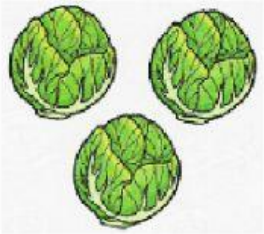

4. 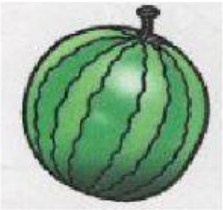 _____ 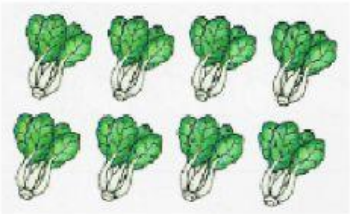

5. 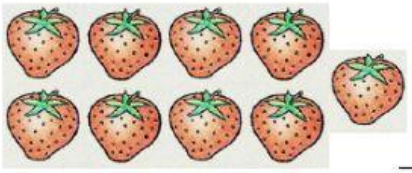 _____ 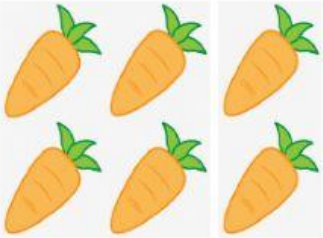

LIVEWORKSHEETS