<u>Mathématiques</u> : Je calcule l'aire d'une figure de base

Énoncé 1. Écris le calcul représenté et détermine le périmètre de chaque figure.

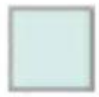	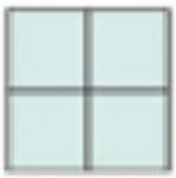	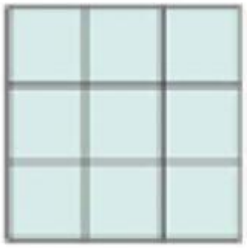	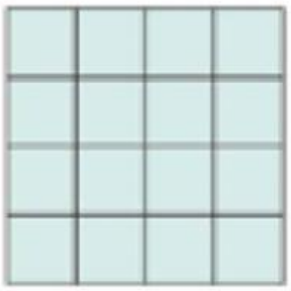
A = **x** **=** u.c.	**A =** **x** **=** u.c.	**A =** **x** **=** u.c.	**A =** **x** **=** u.c.

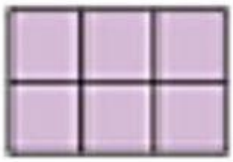	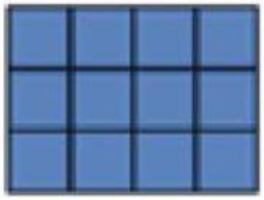	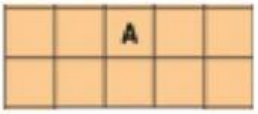	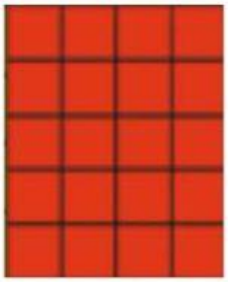
A = **x** **=** u.c.	**A =** **x** **=** u.c.	**A =** **x** **=** u.c.	**A =** **x** **=** u.c.

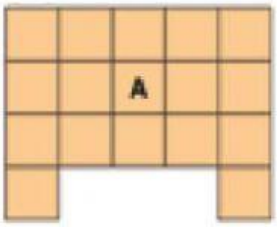	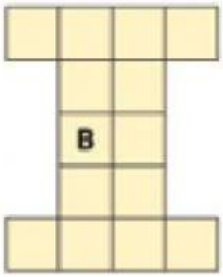	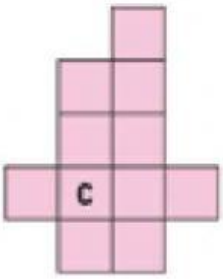	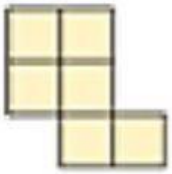
A = u.c.	**A =** u.c.	**A =** u.c.	**A =** u.c.