Activity 6

Circuit drawings

1. Draw the symbols for each component. Write the name of each symbol.

Component	Symbol
(a) 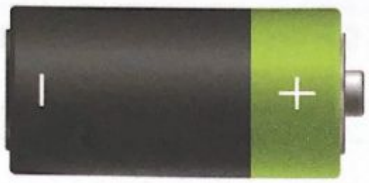	
(b) 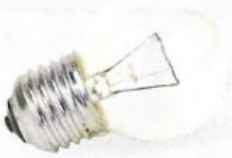	
(c) 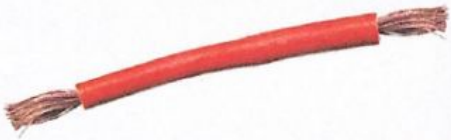	

LIVEWORKSHEETS

Component	Symbol
(d) 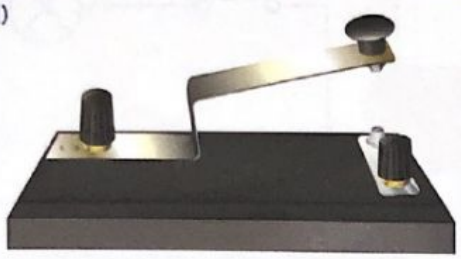	
(e) 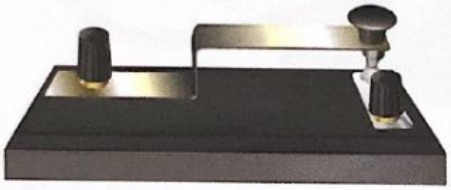	
(f) 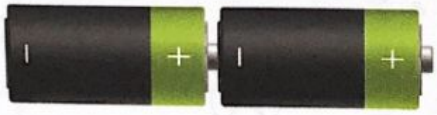	
(g) 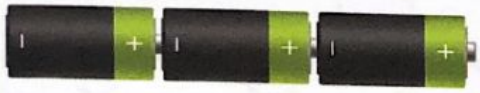	

LIVEWORKSHEETS