Mayoor Private School, Abu Dhabi

Grade 2 Math
Money - Worksheet

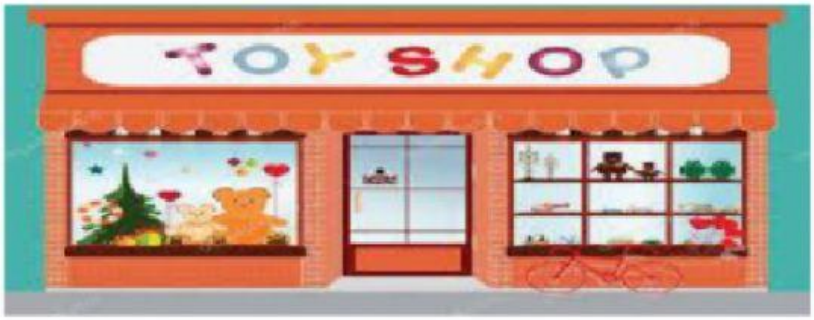

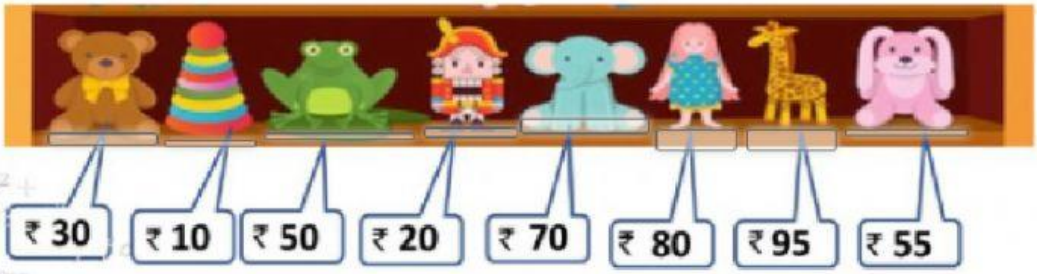

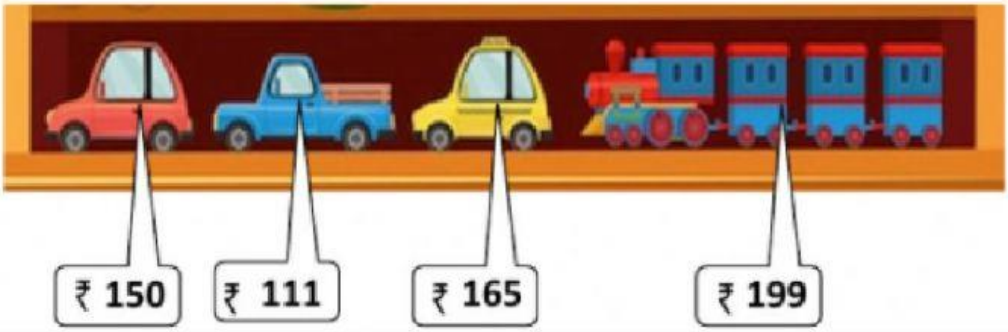

1. **Find the total amount of the following toys.**

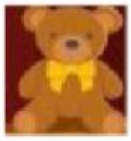 + 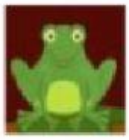 + 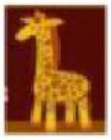 = ₹ ☐

LIVEWORKSHEETS

Mayoor Private School, Abu Dhabi

Grade 2 Math

Money - Worksheet

2. **Find the total amount of the following toys.**

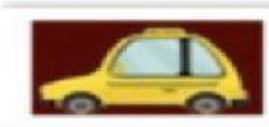 + 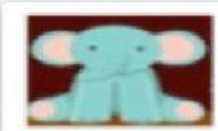 + 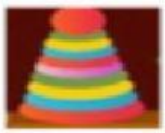 = ₹

3. **You gave ₹200 to the shopkeeper after buying the following toys. How much balance will you get from the shopkeeper?**

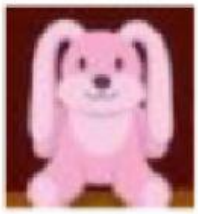

₹ 55

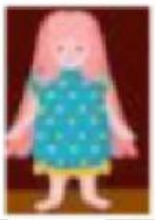

₹ 80

Balance amount is ₹

LIVEWORKSHEETS