SARASAS SUKSAWAD SCHOOL
Mathematics Grade 6
Prepared by: Mr. Jediemark

Name: _____ Grade: _____ No.: _____

Picture Graph

A pie shop sells a range of different pies. Here are the sales figures for the number of pies sold for each day in a week.

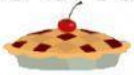 = 20 pies.

Monday							
Tuesday							
Wednesday							
Thursday							
Friday							
Saturday							

Answer the questions:

1. How many pies were sold on Thursday?

   _____

2. Which day was the most pies sold?

   _____

3. Which day was the least pies sold?

   _____

4. How many pies were sold on Friday than Monday?

   _____

5. How many pies were sold in total that week?

   _____

LIVEWORKSHEETS