BML MUNJAL GREEN MEDOWS SCHOOL
CLASS-LKG/2021
MATH REVISION

❖ Add the objects given in first box and write its corresponding number in second box.

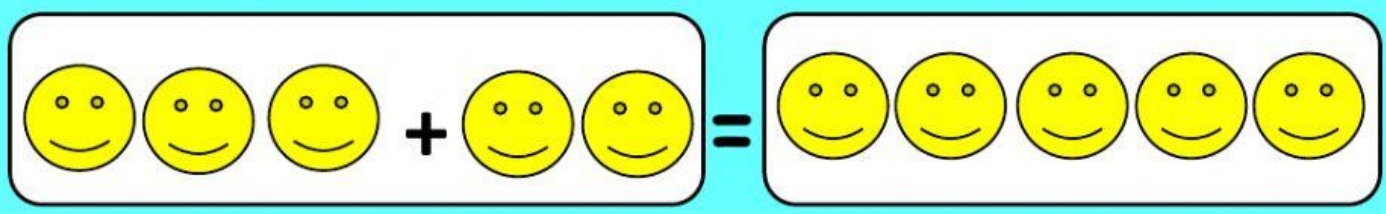

____ + ____ ____

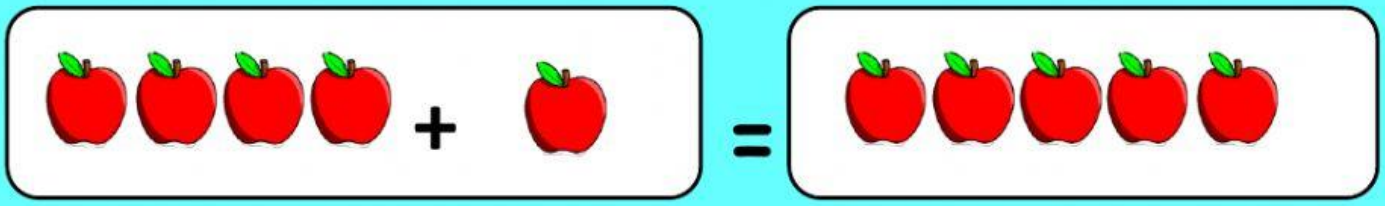

____ + ____ = ____

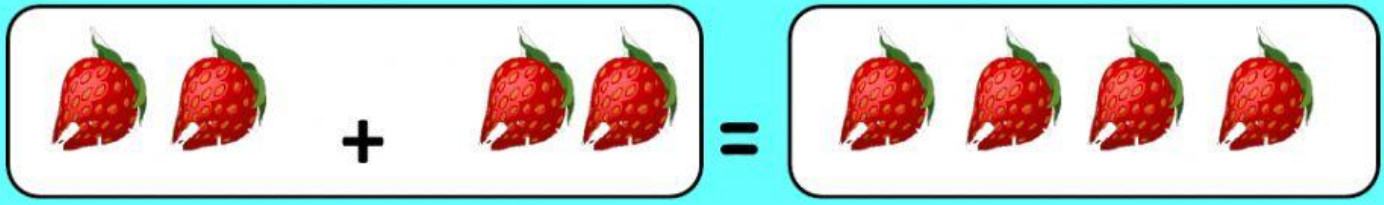

____ ____ ____

LIVEWORKSHEETS

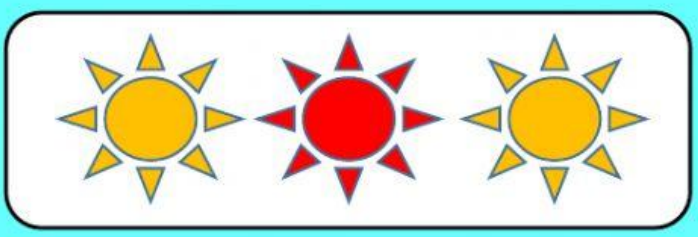

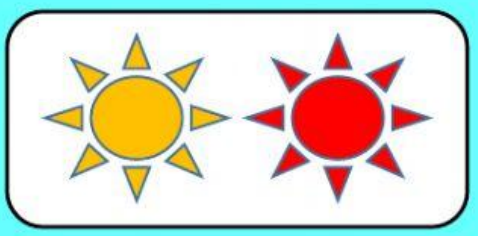

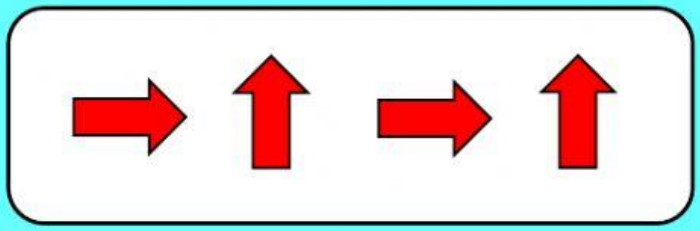

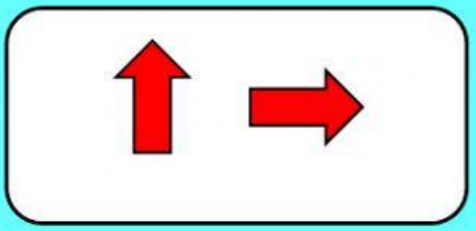

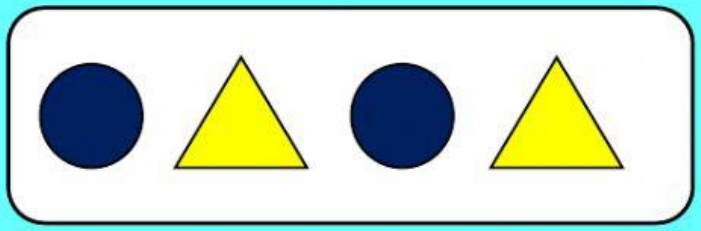

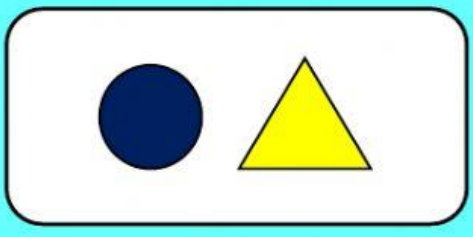

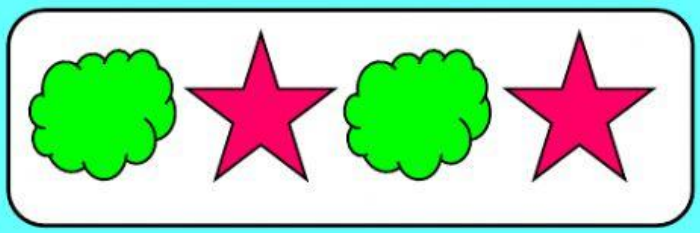

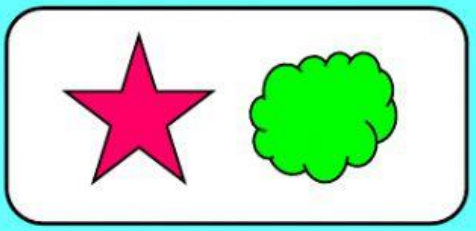

❖ Observe the pattern and circle the figure in the smaller box that comes next in the following patterns.

6 9 6 9 6 9

6 9

LIVEWORKSHEETS