Title: **Cookies eaten this week.**

Days of the Week	Number of Cookies
Monday	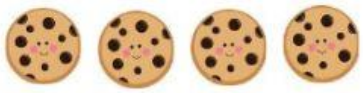
Tuesday	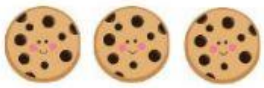
Wednesday	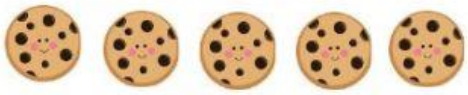
Thursday	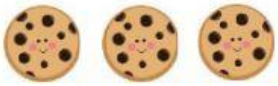
Friday	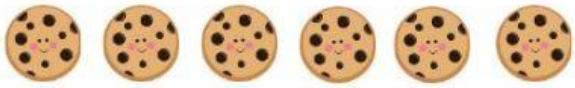

Key: cookie = 10 **eaten**

1. How many cookies were eaten on Wednesday? ☐
2. How many cookies were eaten on Monday? ☐
3. On which day were the most cookies eaten? ☐
4. On which two days were the same amount of cookies eaten? ☐ and . ☐

LIVEWORKSHEETS
LIVEWORKSHEETS

5. How many more cookies were eaten on Friday than on Tuesday? ☐

LIVEWORKSHEETS