3. What is 1 less?
Write the number.

(a)

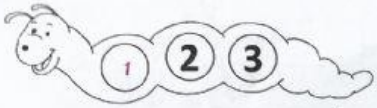

(b)

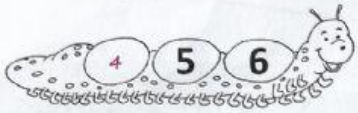

(c)

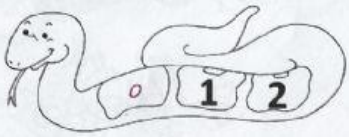

4. Complete the number patterns.

(a)

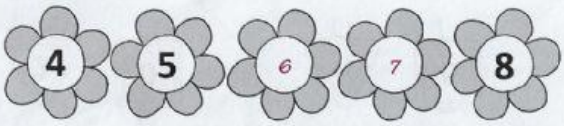

(b)

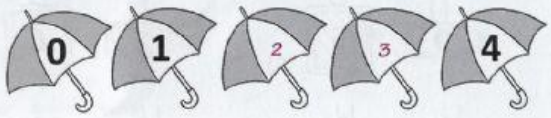

(c)

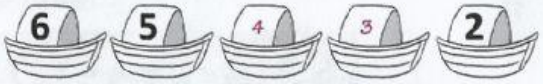

(d)

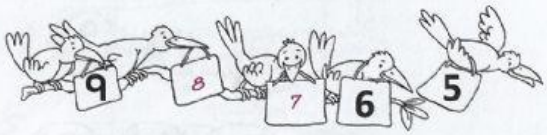

5.

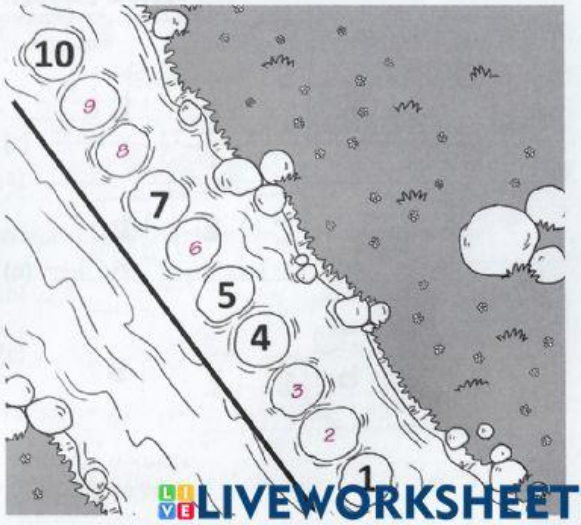

Count back from 10.
Write the missing numbers in the rocks.

LIVEWORKSHEETS