COMPARAMOS NÚMEROS

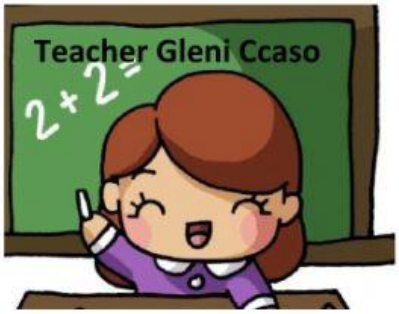

Recordemos los signos usados para comparar cantidades.

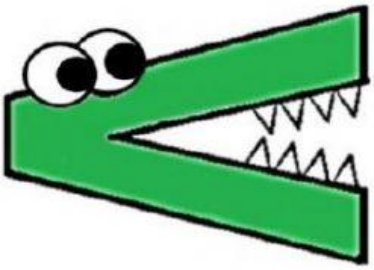

MENOR QUE

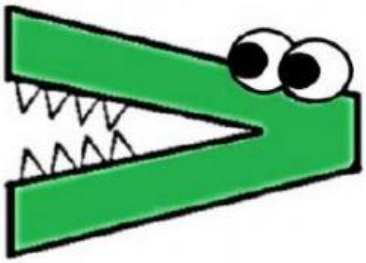

MAYOR QUE

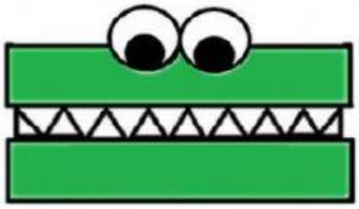

IGUAL QUE

< **>** **=**

1.-Cuenta los elementos de cada conjunto y escribe la cantidad, luego escoge el signo para comparar cantidades.

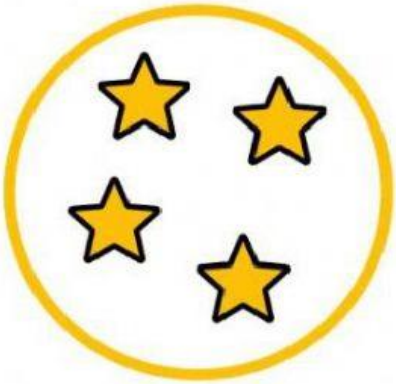

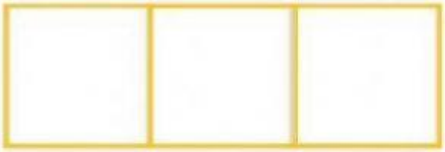

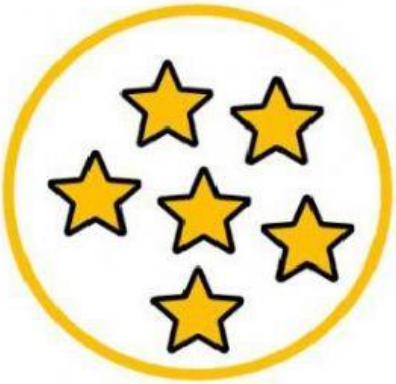

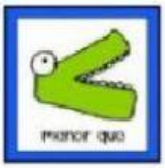

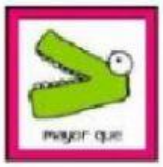

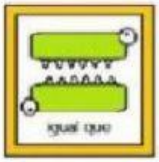

LIVEWORKSHEETS

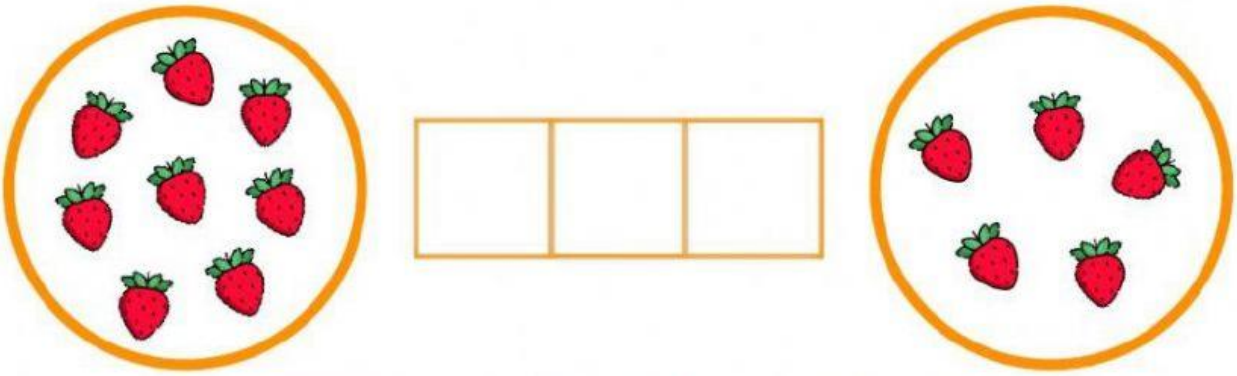

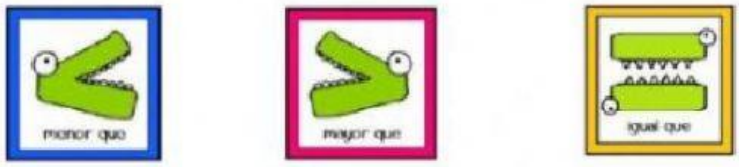

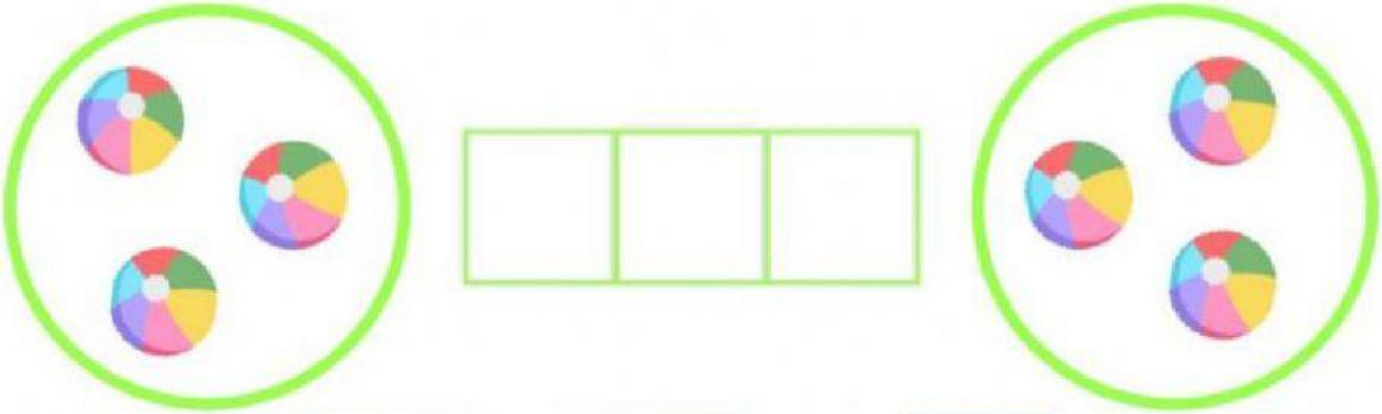

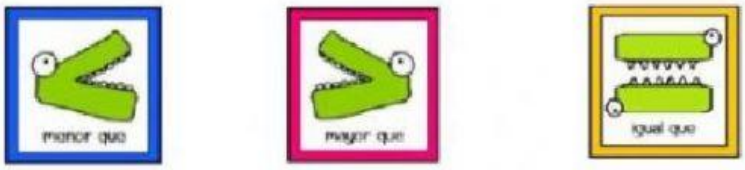

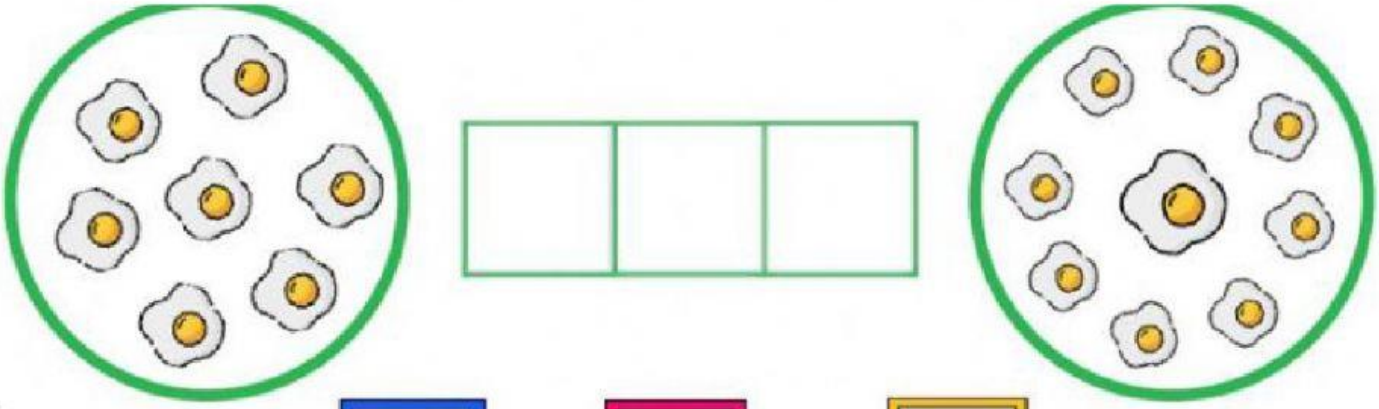

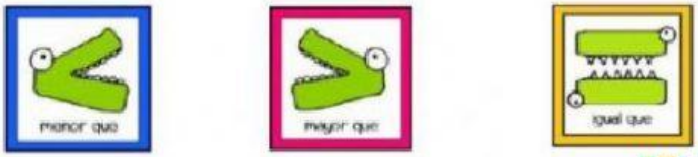

LIVEWORKSHEETS