Name: Year 7:

1.2 LABORATORY APPARATUS

1. Write the name of the common laboratory apparatus below by filling in the missing letters.

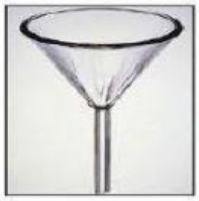 (a)_____	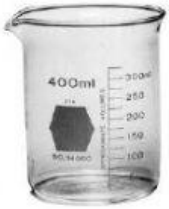 (b)_____	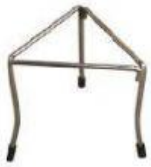 (c)_____
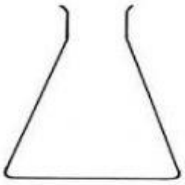 (d)_____	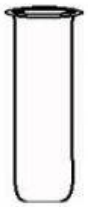 (e)_____	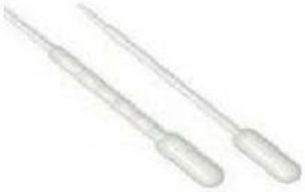 (f)_____
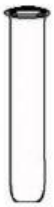 (g)_____	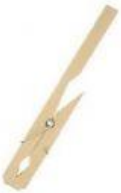 (h)_____	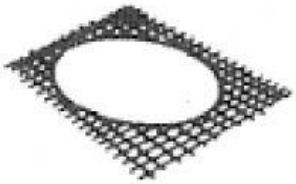 (i)_____
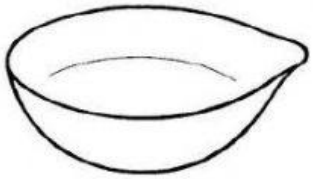 (j)_____	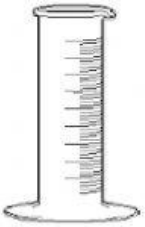 (k)_____	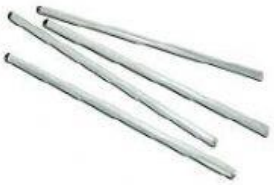 (l)_____

[12 marks]

LIVEWORKSHEETS