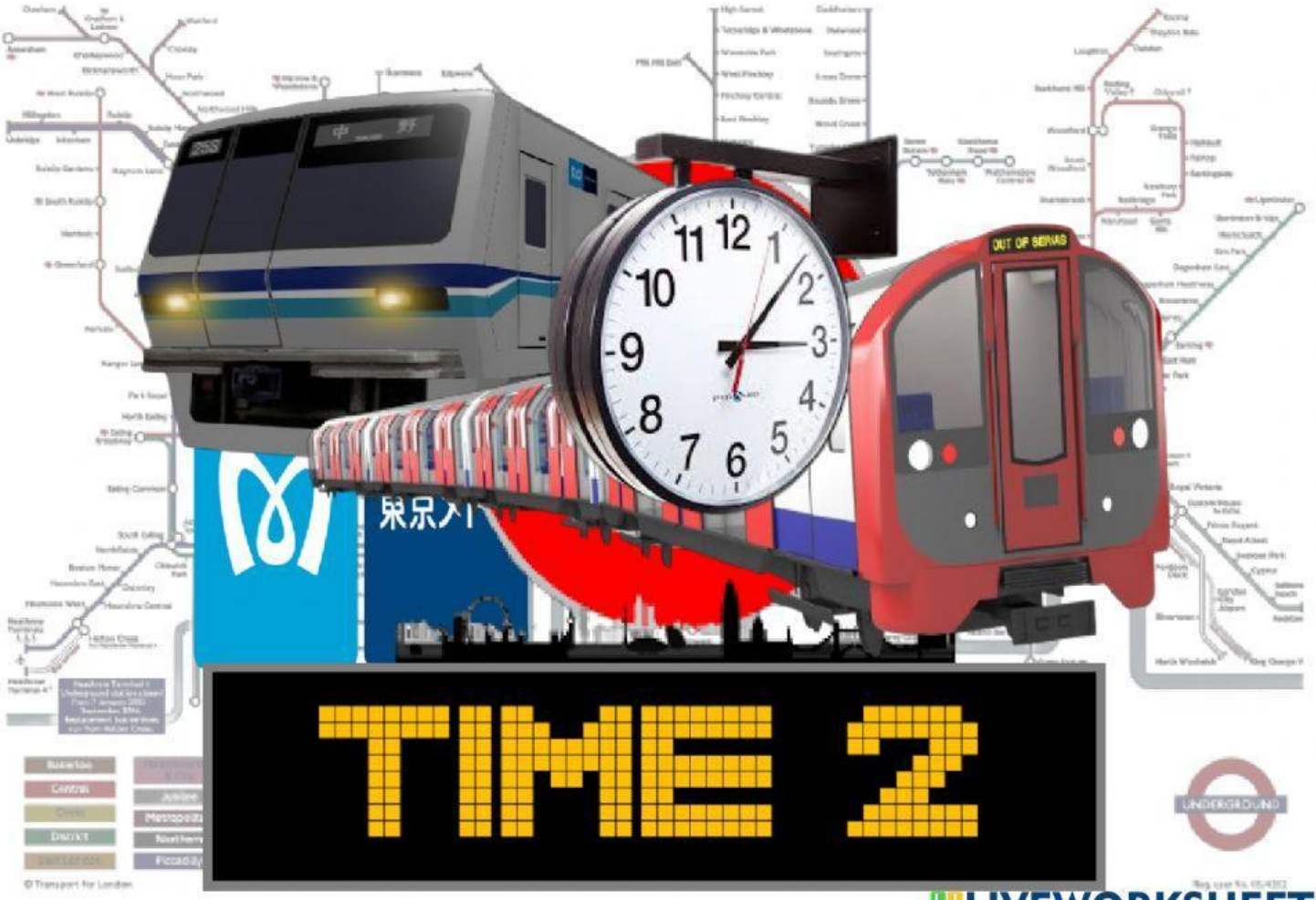

LIVEWORKSHEETS

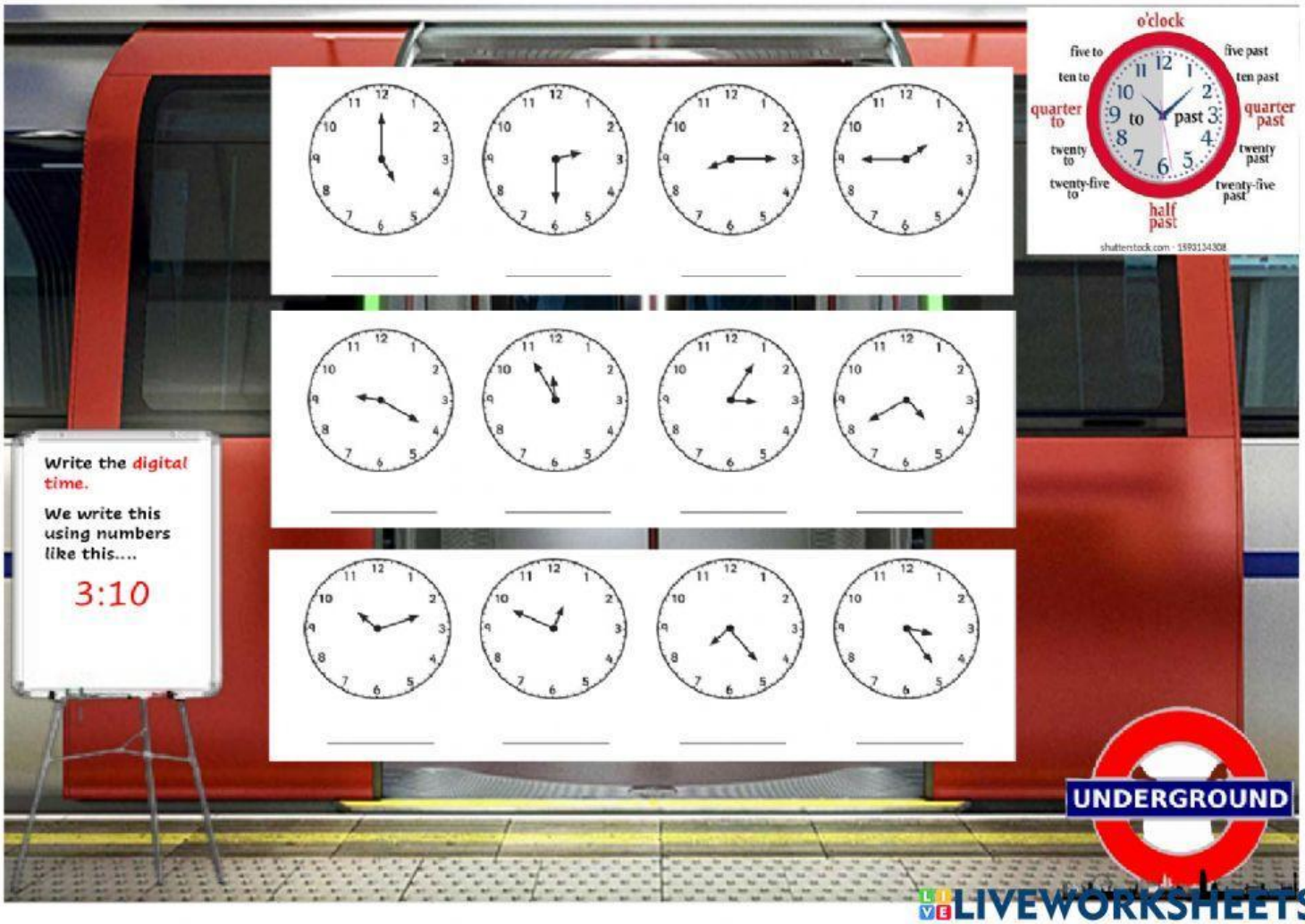

LIVEWORKSHEETS

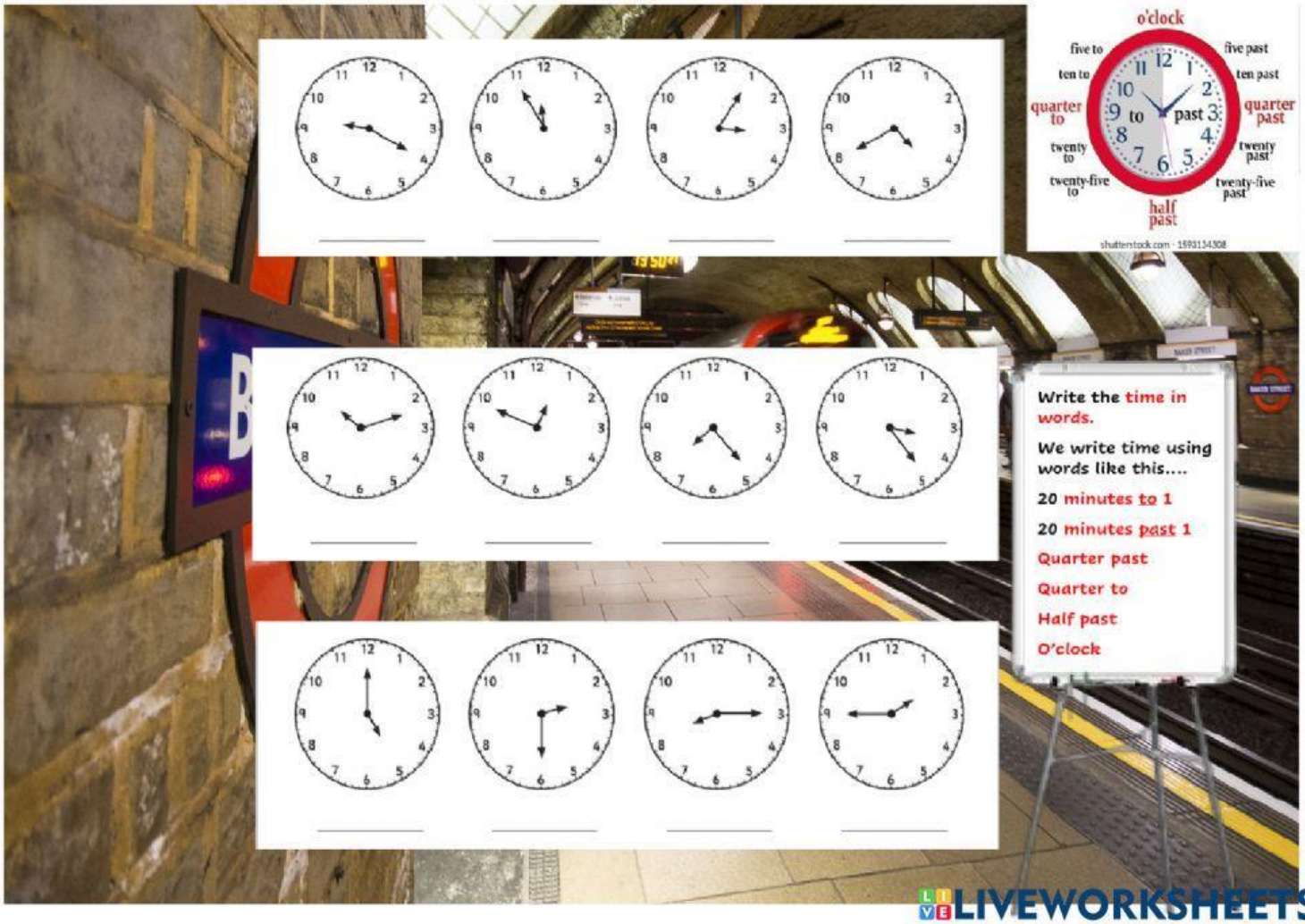

LIVEWORKSHEETS

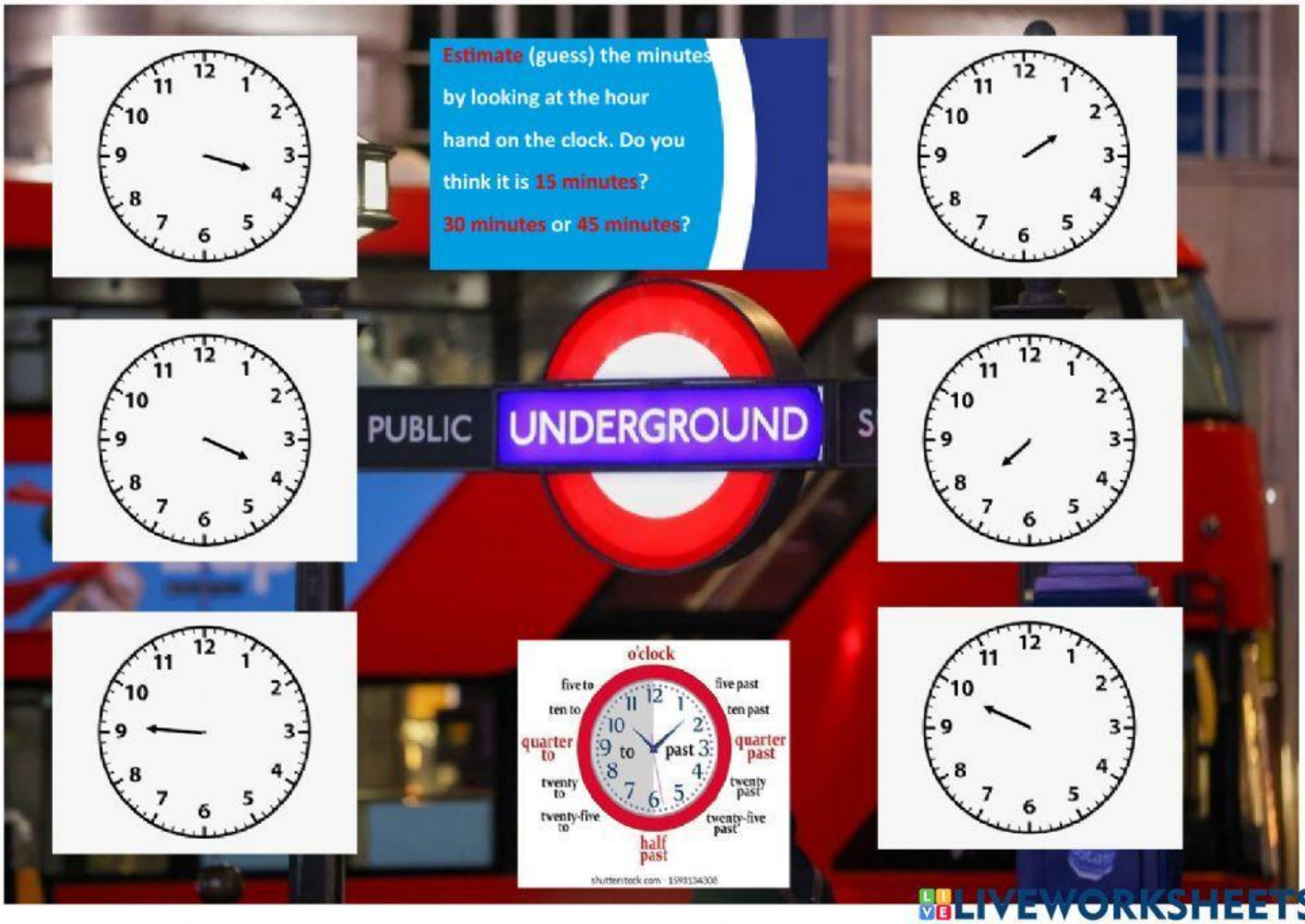

LIVEWORKSHEETS

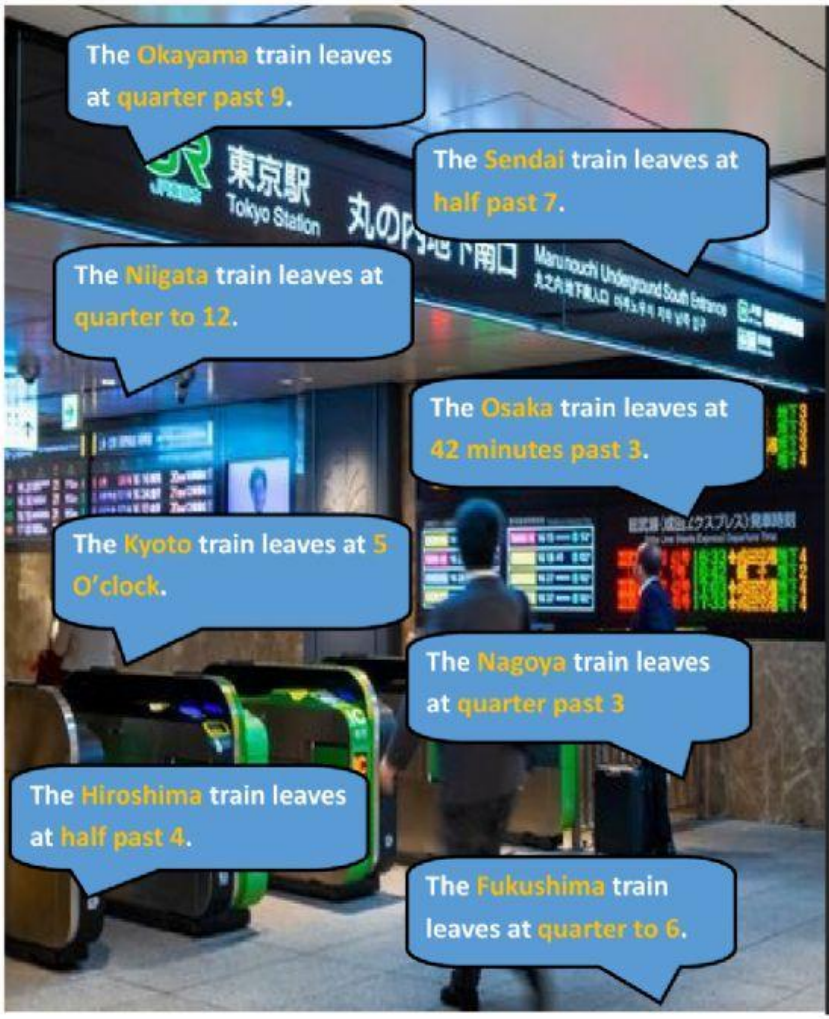

DESTINATION	TIME
OKAYAMA	
SENDAI	
NIIGATA	
OSAKA	
KYOTO	
NAGOYA	
HIROSHIMA	
FUKUSHIMA	

LIVEWORKSHEETS