Ahmad Sayed

٠٨:٣٩ م ٠٨ يناير، ٢٠٢٢

Math Unit 8

Big and small

1 Listen, point and say

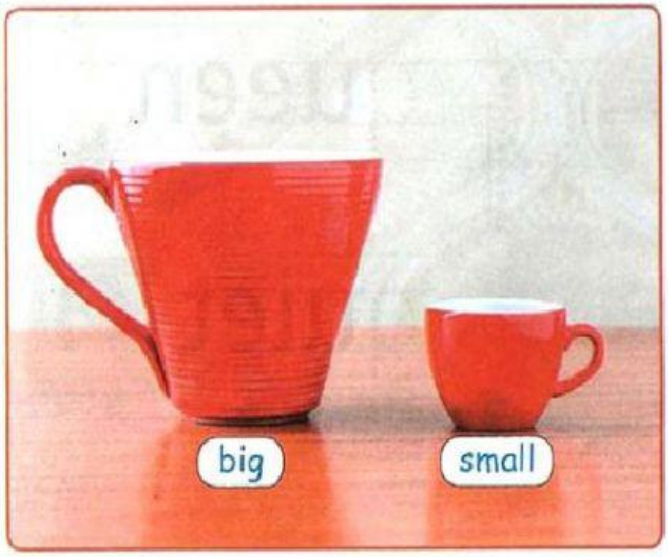

2 Which is smaller? Look and circle.

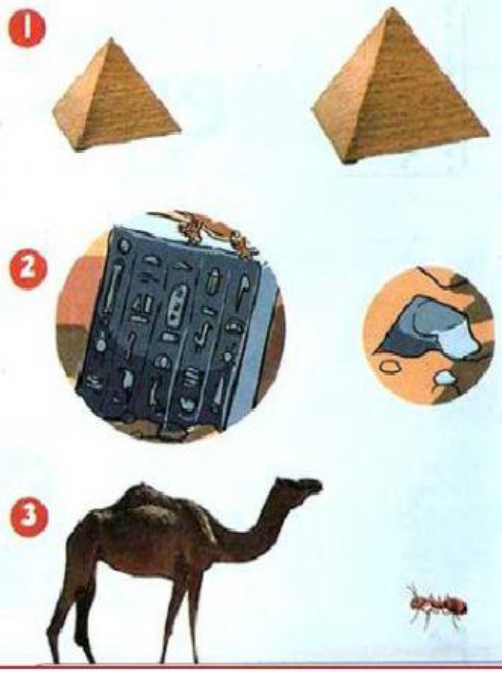

LIVEWORKSHEETS

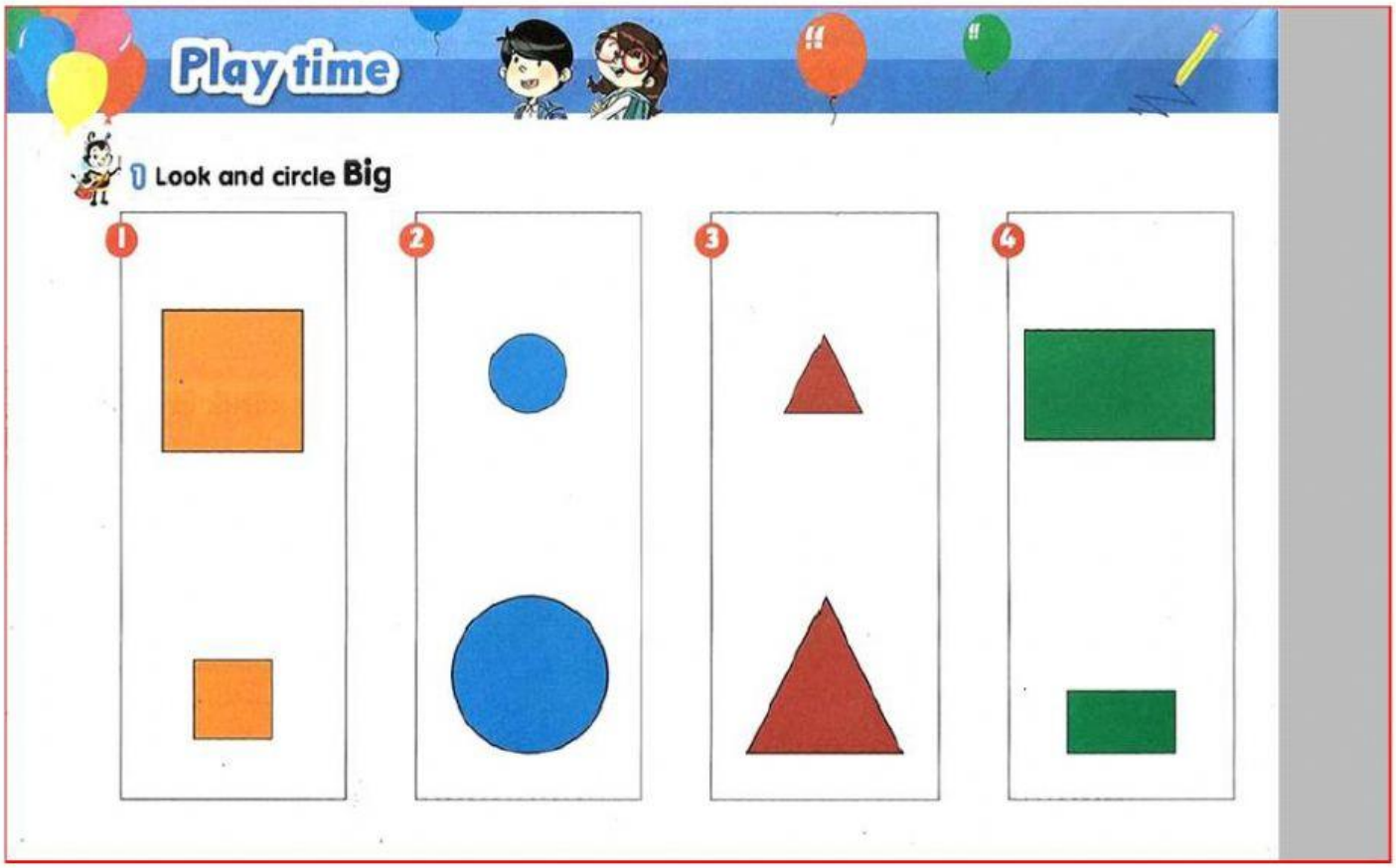

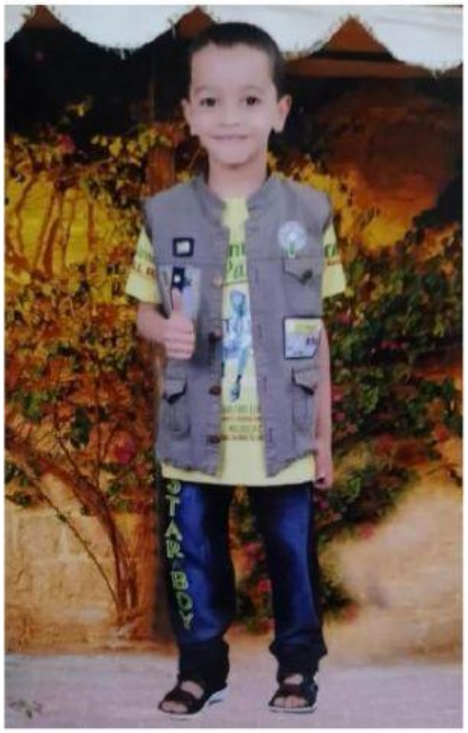

LIVEWORKSHEETS