1.-

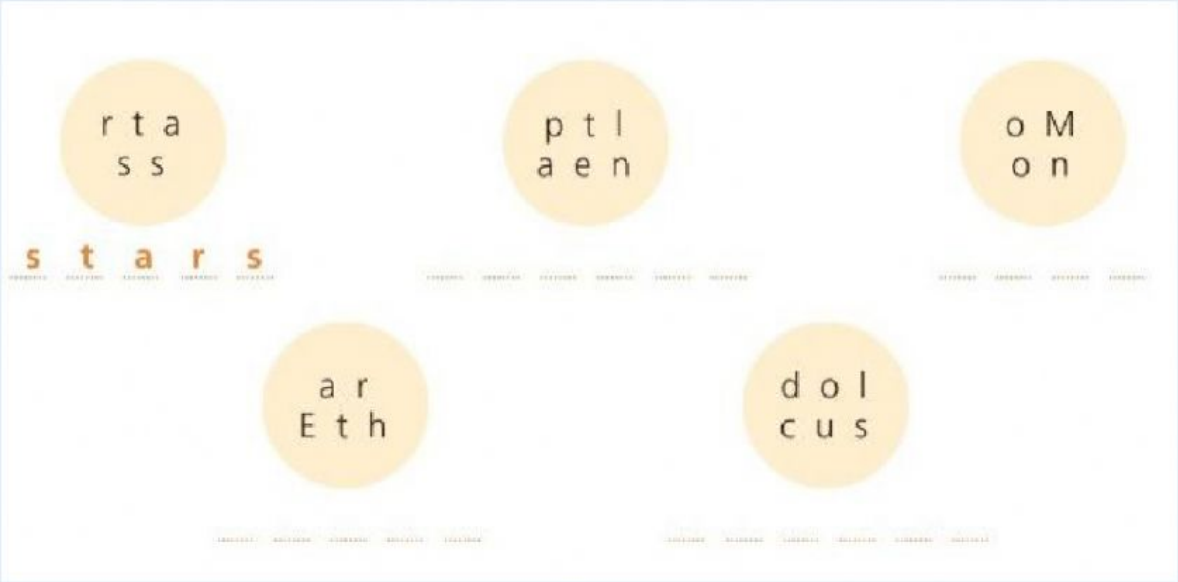

What can we see in the sky? Look and write.

2.-

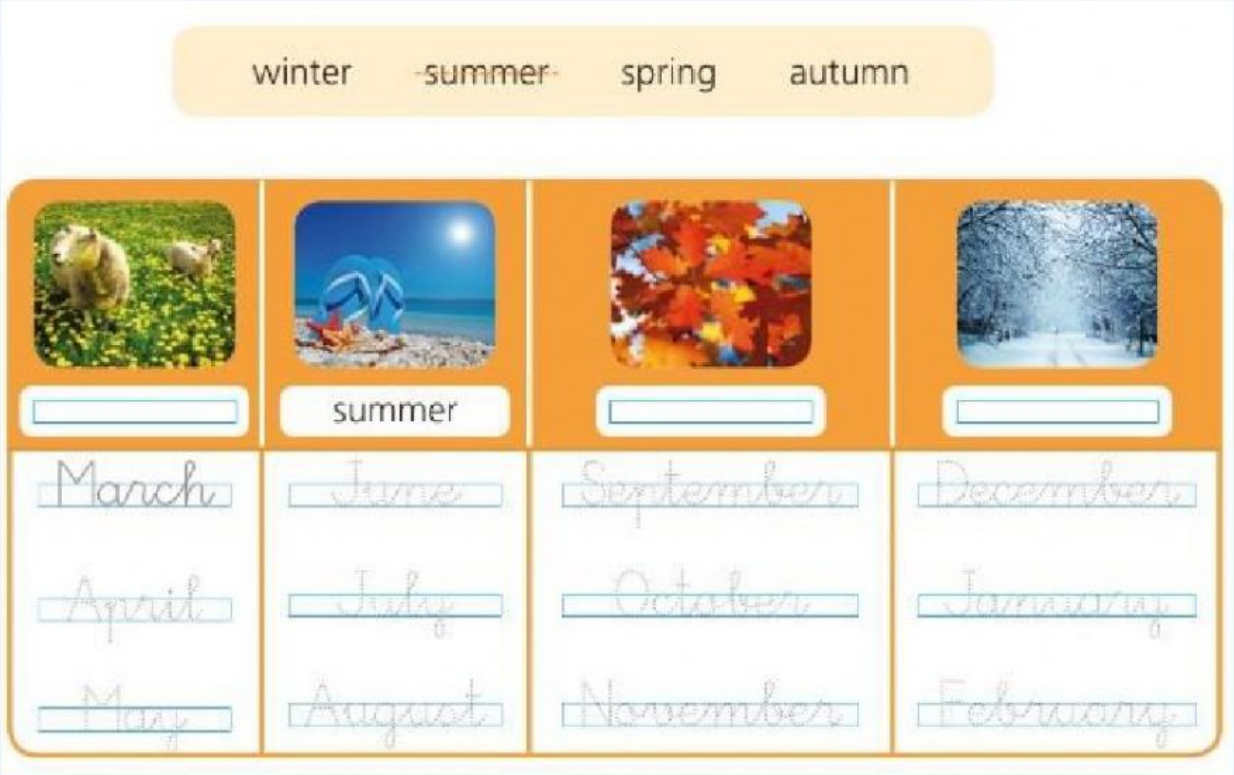

Choose the correct answer.

3.-

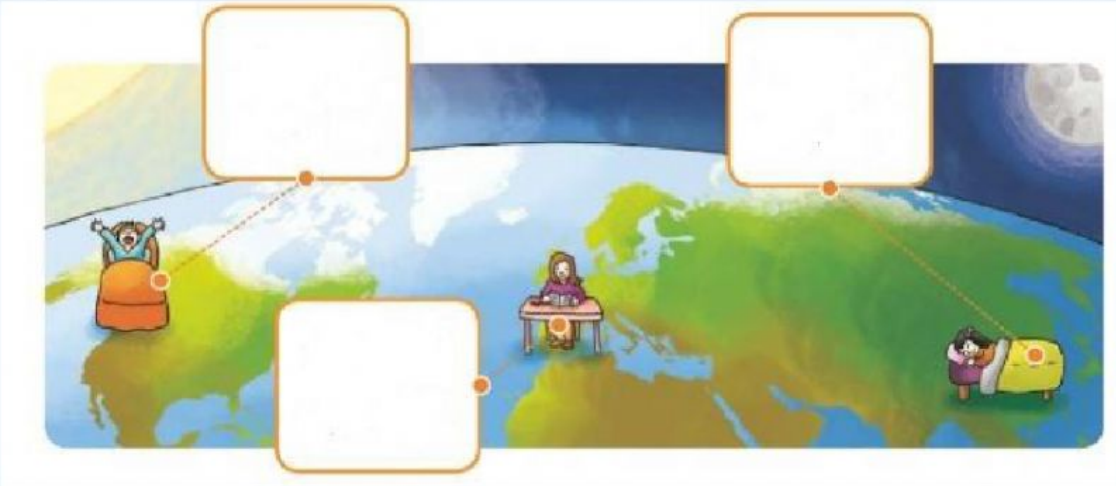

Day or night?

4.-

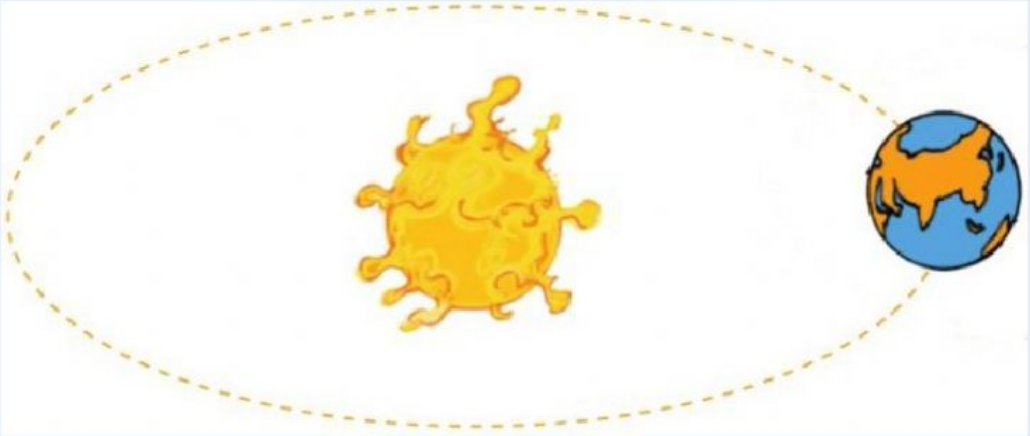

Look at the picture. Choose the correct answer.

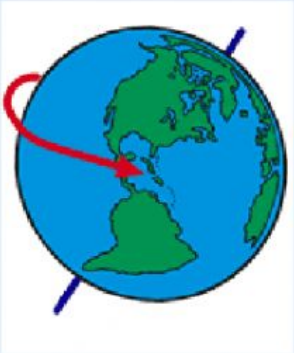

Our planet moves around the . It takes for the Earth to move around the Sun. There are months in a year and seasons.

The Earth spins on its own axis. This movement is called .

It takes one day or hours to make one complete rotation.

This is why we have .