Name the indicated part of the circle.

_____ 1.

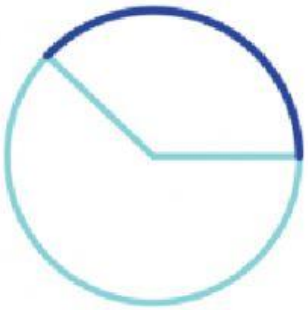

_____ 2.

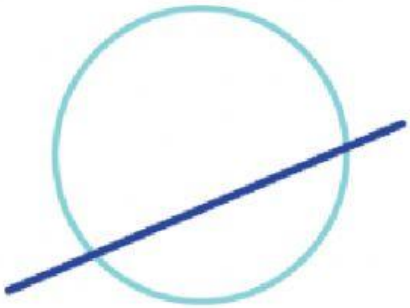

LIVEWORKSHEETS

_____ 3.

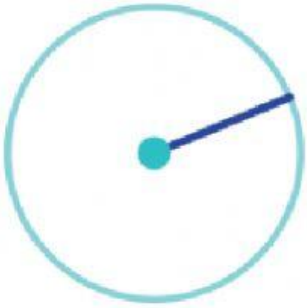

_____ 4.

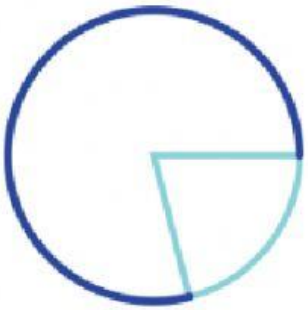

_____ 5.

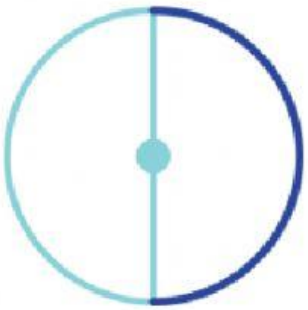

LIVEWORKSHEETS