Mathematics

Count the **objects** and **match** it with its **number**.

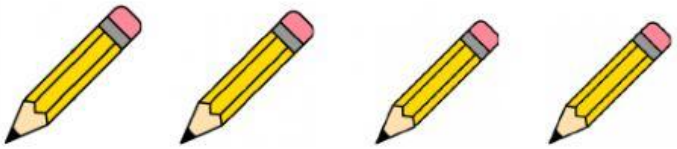	3
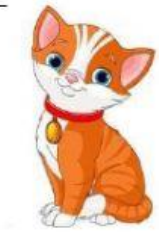	4
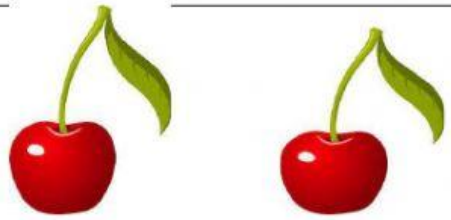	5
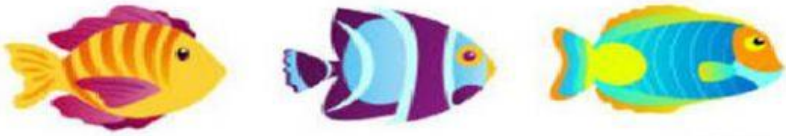	2
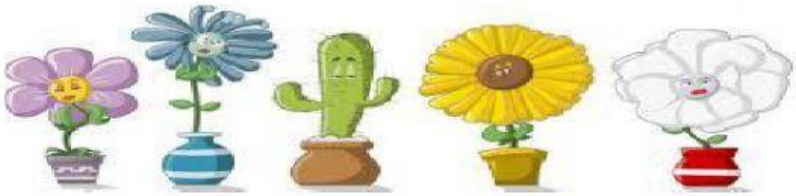	1

LIVEWORKSHEETS

Put in the **set, word name** or **number** to complete the table below.

SET	WORD NAME	NUMBER
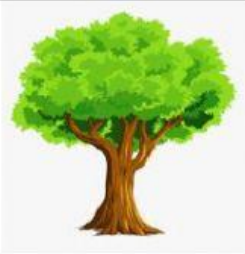	_____	1
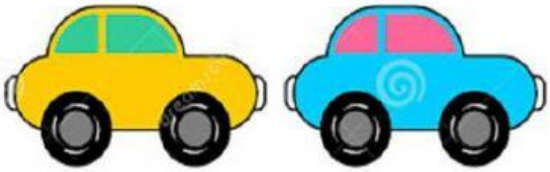	two	
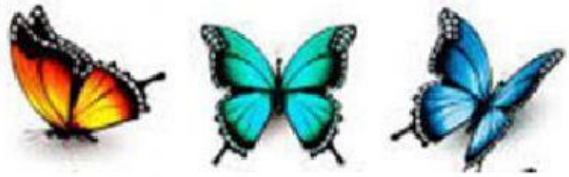	_____	_____
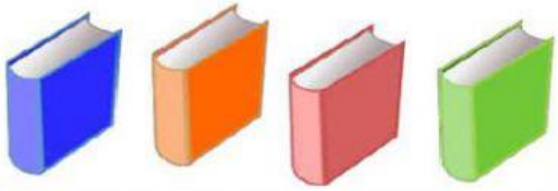	four	_____
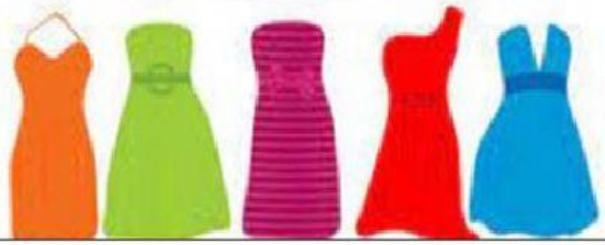	_____	5

LIVEWORKSHEETS