Name: _____ KG 1/ _____ No. _____

Write the numbers of glasses with water in the box.

1.

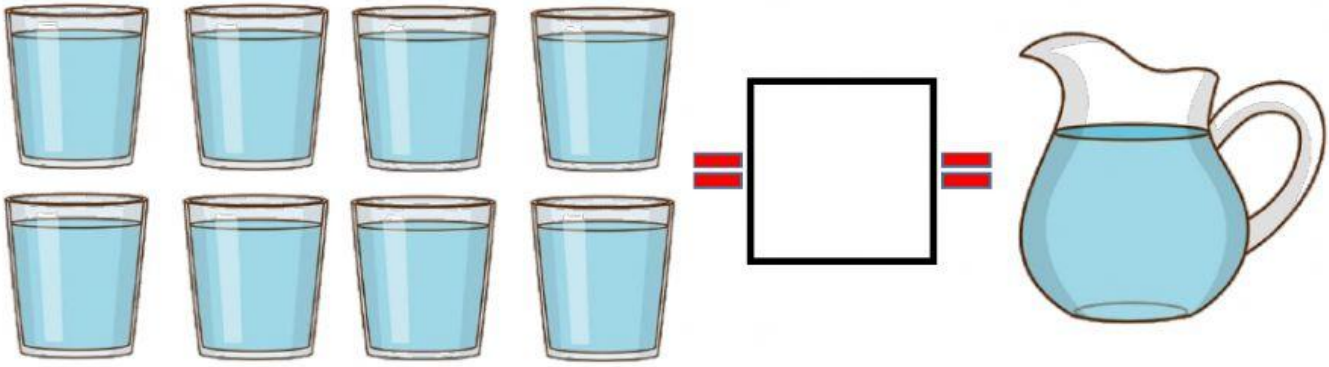

2.

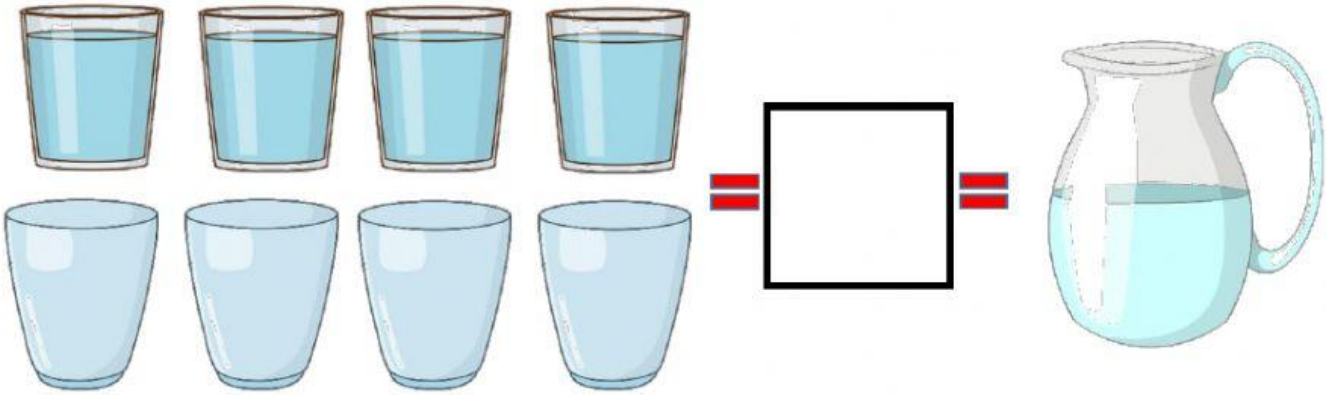

3.

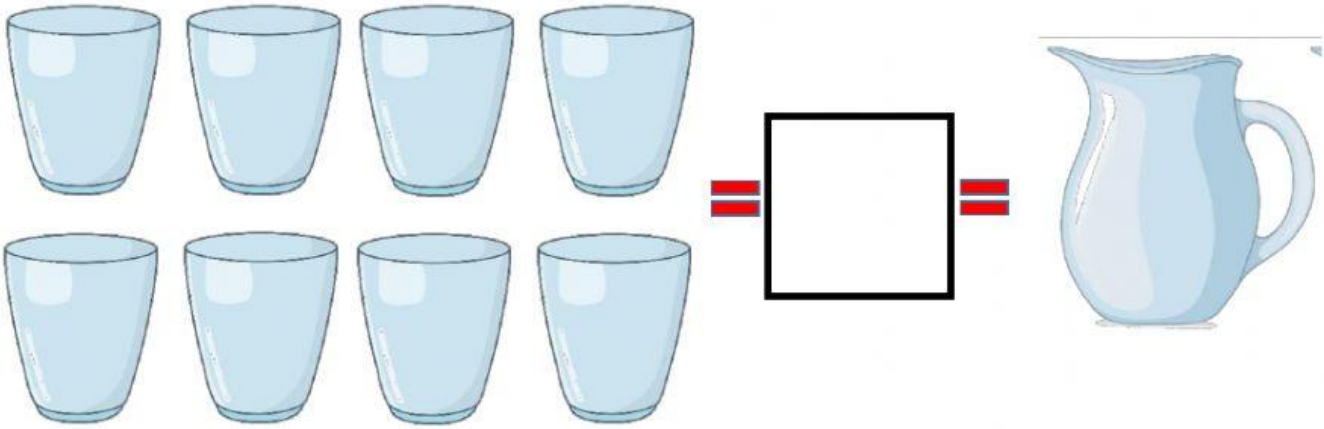

LIVEWORKSHEETS