பயிற்சி வினாக்கள் (EXERCISE QUESTIONS)

கொடுக்கப்பட்ட மூன்று படங்களின் தொடர்ச்சியாக ? குறியிட்ட இடத்தில் படம் அமைய வேண்டும். அப்படத்தை மாற்று விடைகளிலிருந்து தேர்ந்தெடு.

Choose the figure suitable for the the place indicated by "?"

1.
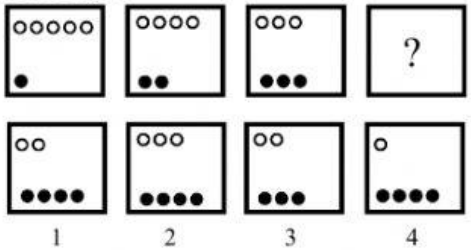

2.
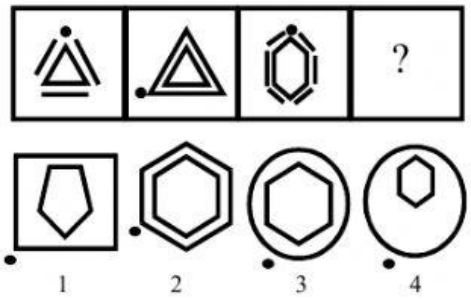

3.
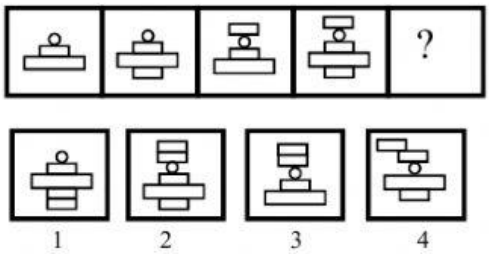

4.
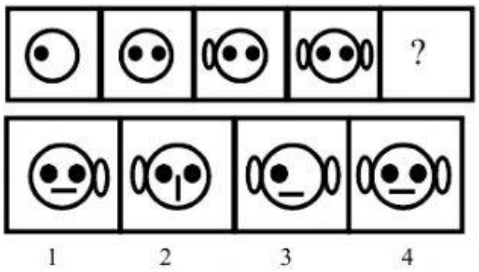

5.
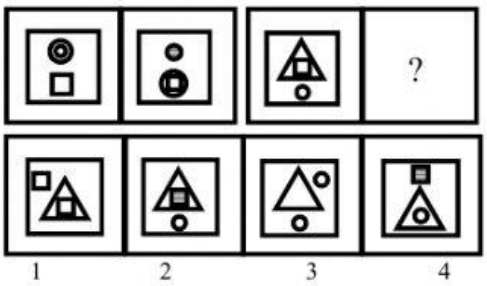

6.
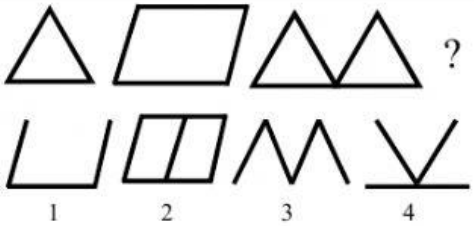

7.
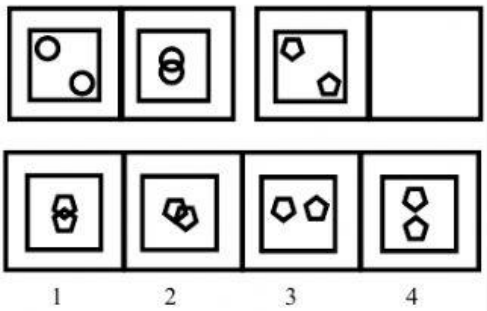

8.
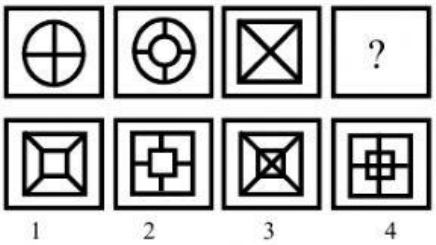

9.
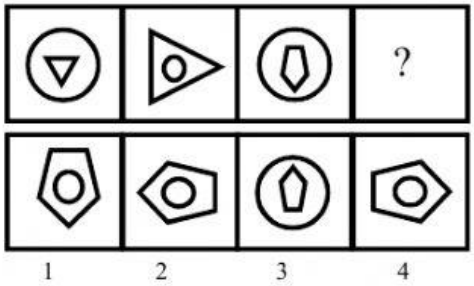

10.
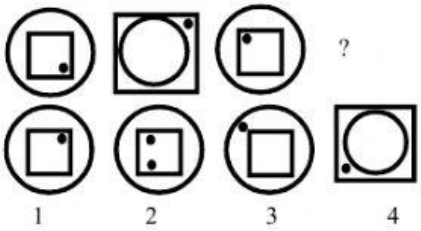

11.
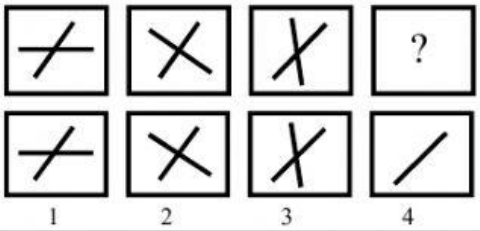

LIVEWORKSHEETS

12.

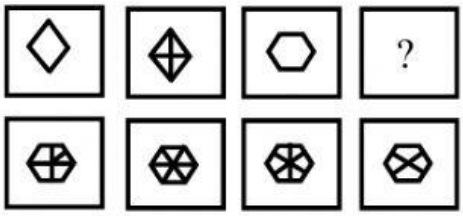

1 2 3 4

13.

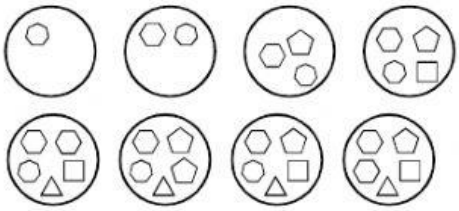

1 2 3 4

14.

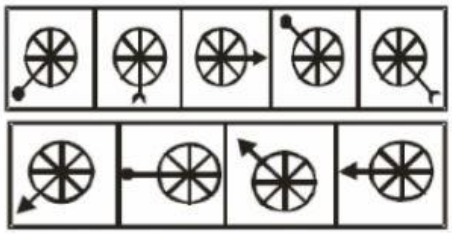

1 2 3 4

15.

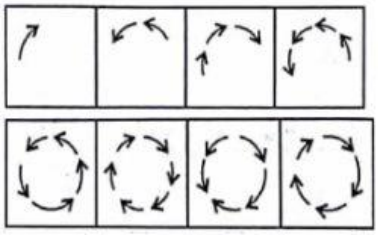

1 2 3 4

16.

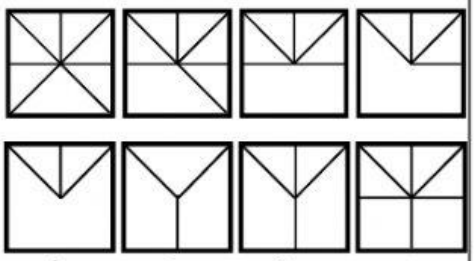

1 2 3 4

17.

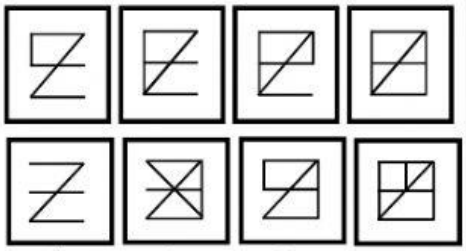

1 2 3 4

18.

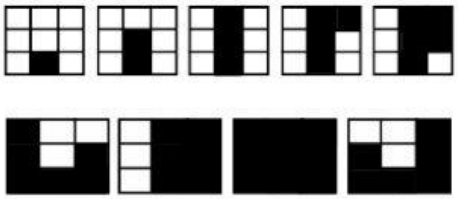

1 2 3 4

19.

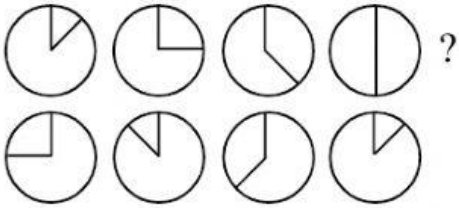

1 2 3 4

20.

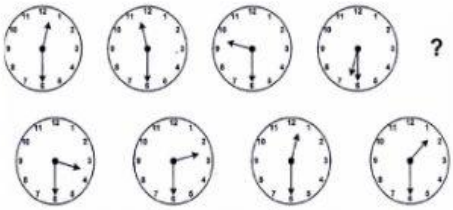

1 2 3 4

21.

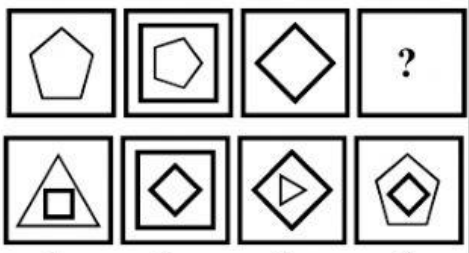

1 2 3 4

22.

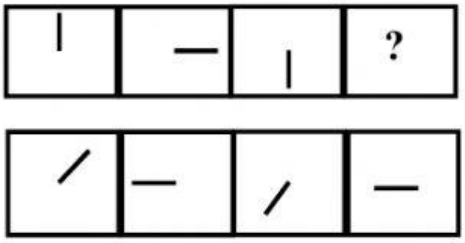

1 2 3 4

23.

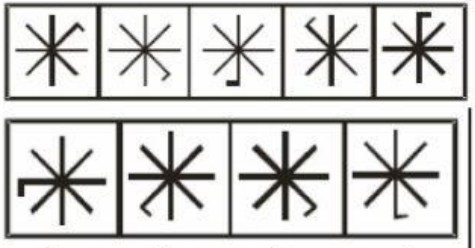

1 2 3 4

LIVEWORKSHEETS

24.

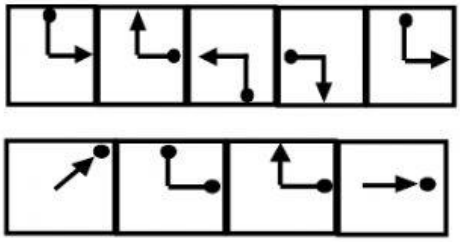

1 2 3 4

25.

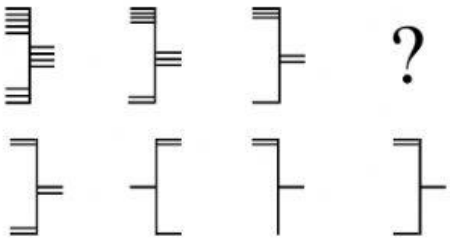

1 2 3 4

26.

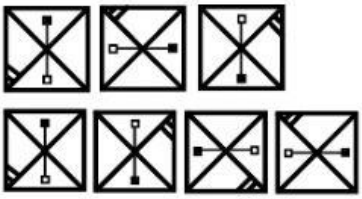

1 2 3 4

27.

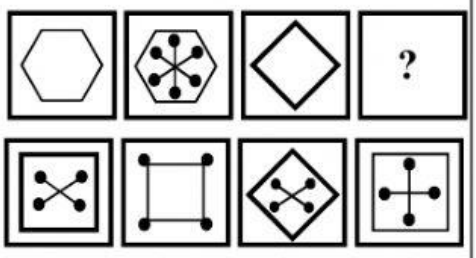

1 2 3 4

28.

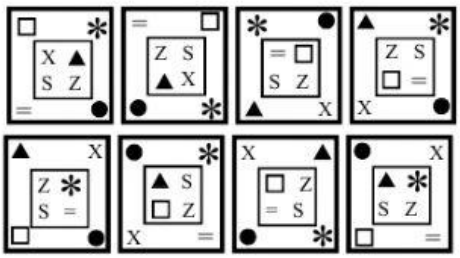

1 2 3 4

29.

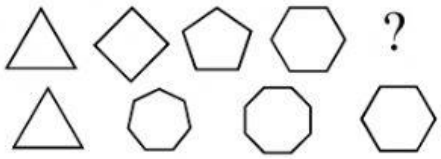

1 2 3 4

30.

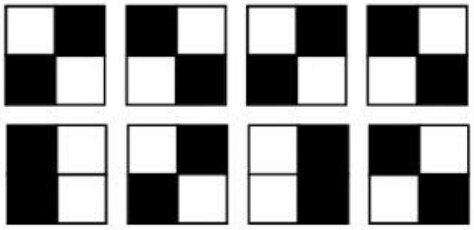

1 2 3 4

31.

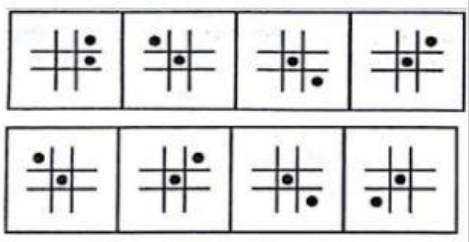

1 2 3 4

32.

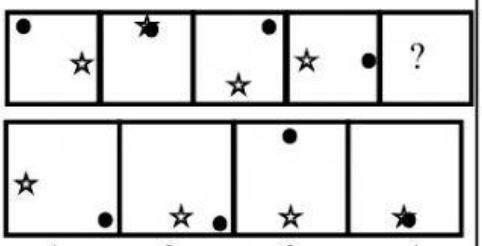

1 2 3 4

33.

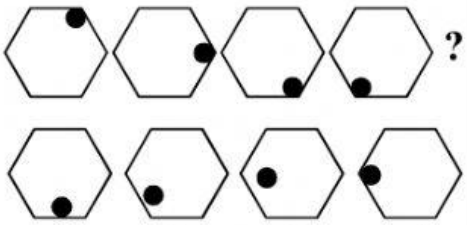

1 2 3 4

34.

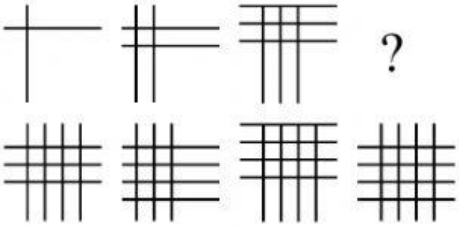

1 2 3 4

35.

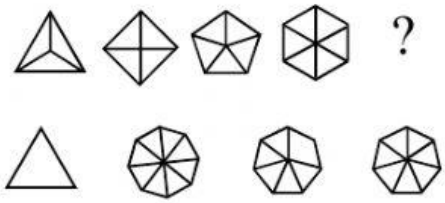

1 2 3 4

LIVEWORKSHEETS