Worksheet

Concept Data class 3 Maths

A fruit seller has different varieties of fruits. Just help him to organised them and in counting so he sells them easily.

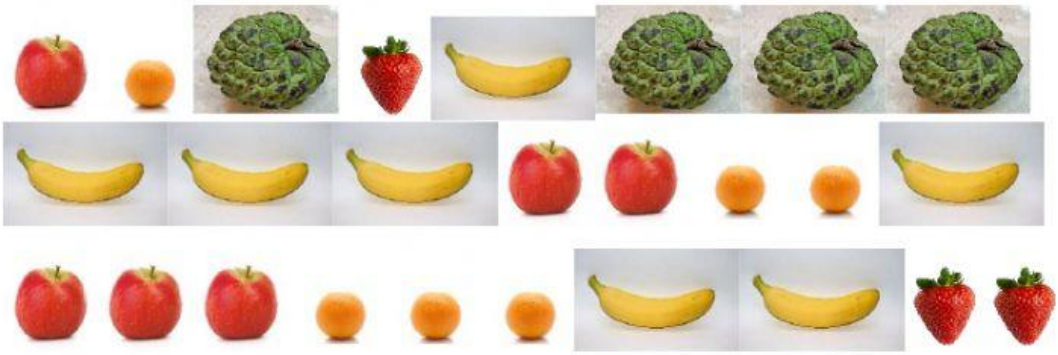

Count and complete the table

Fruit	Number
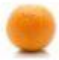	
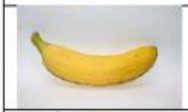	
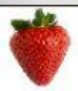	
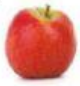	
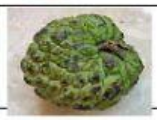	

1. Fruit seller has which fruit in maximum number?
   Ans ----------
2. Fruit seller has which fruit in minimum number?
   Ans ----------

LIVEWORKSHEETS