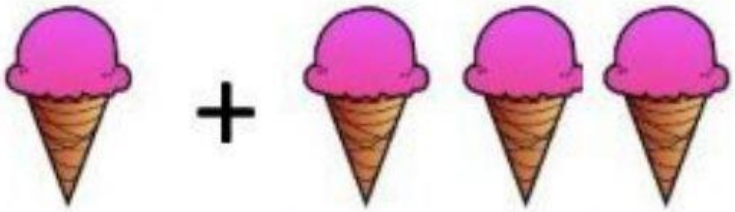

Resuelve las sumas anotando los números en los recuadros

+ =

+

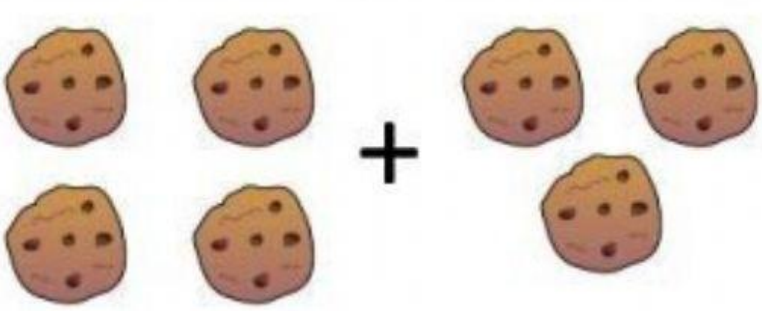

+ =

+

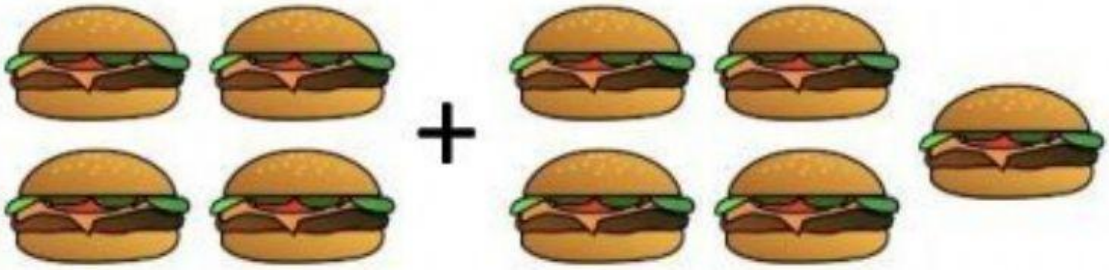

+ =

+

LIVEWORKSHEETS