Actividades de Repaso. Representación de fracciones.

JEFFERSON
GUAYAQUIL
UNIDAD EDUCATIVA BILINGÜE

1. Ubica en cada cuadro la representación gráfica de cada fracción.

$\frac{1}{2}$		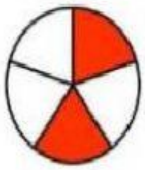
$\frac{3}{4}$		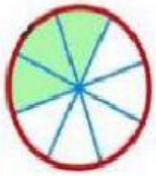
$\frac{2}{5}$		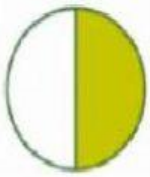
$\frac{2}{6}$		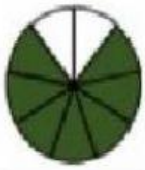
$\frac{1}{7}$		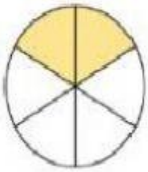
$\frac{3}{8}$		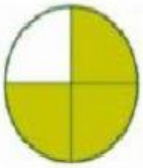
$\frac{7}{9}$		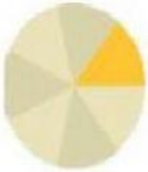

LIVEWORKSHEETS

2. Escribe la fracción que indica cada gráfico.

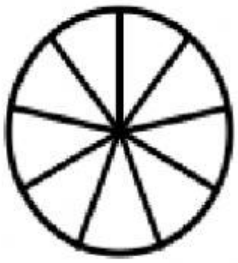

$\frac{6}{9}$

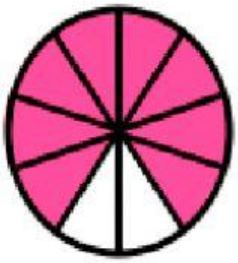

____

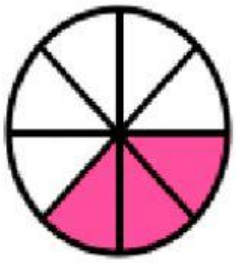

____

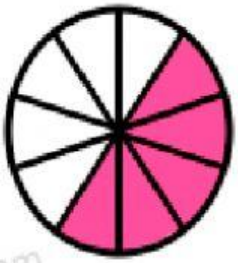

____

edufichas.com

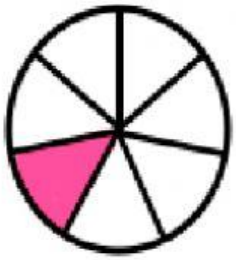

____

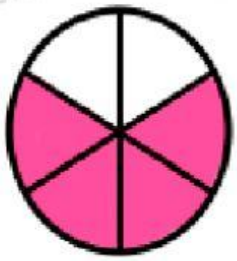

____

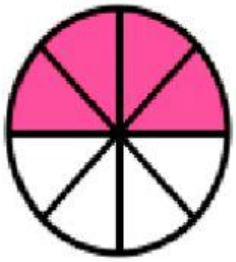

____

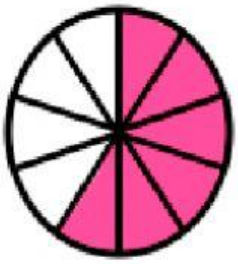

____

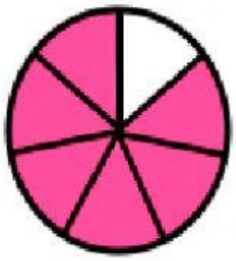

____

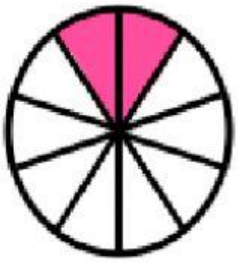

____

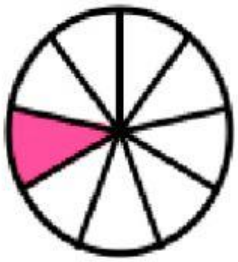

____

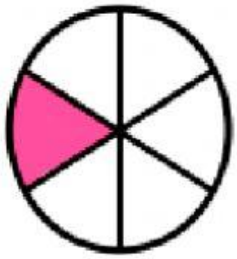

____

LIVEWORKSHEETS

2.

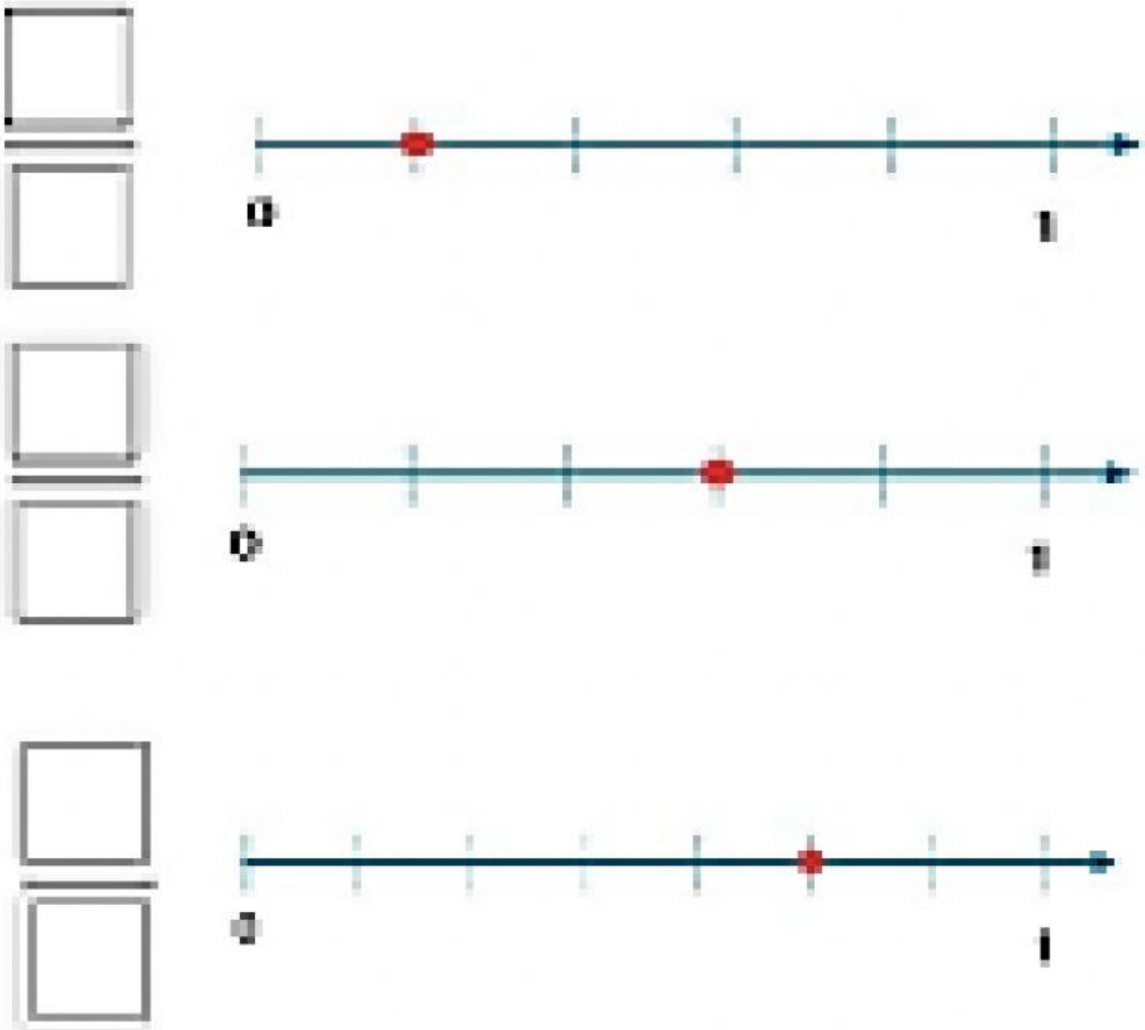

Escriba la fracción que corresponde a cada punto en cada una de las semirrectas numéricas.

LIVEWORKSHEETS