Cambridge Assessment International Education
Cambridge International School

Cambridge Primary Programme

CAMBRIDGE PRIMARY MATHEMATICS 1

DOUBLES – NUMBER COMES BETWEEN

Name: _____ **Date:** _____ **Class:** _____

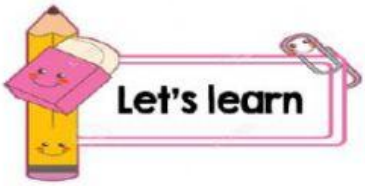

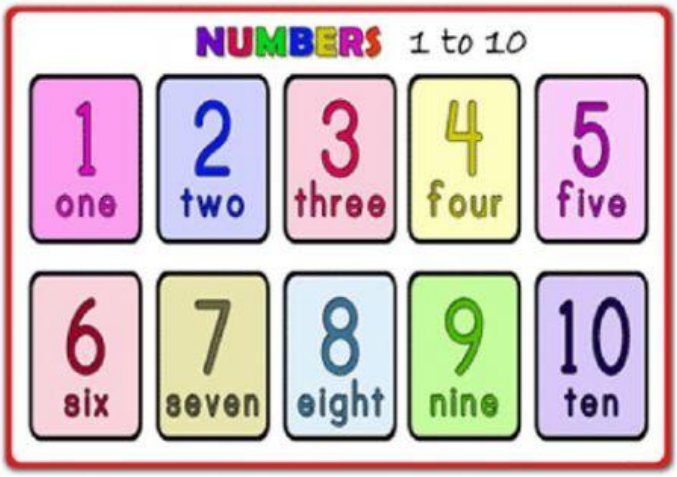

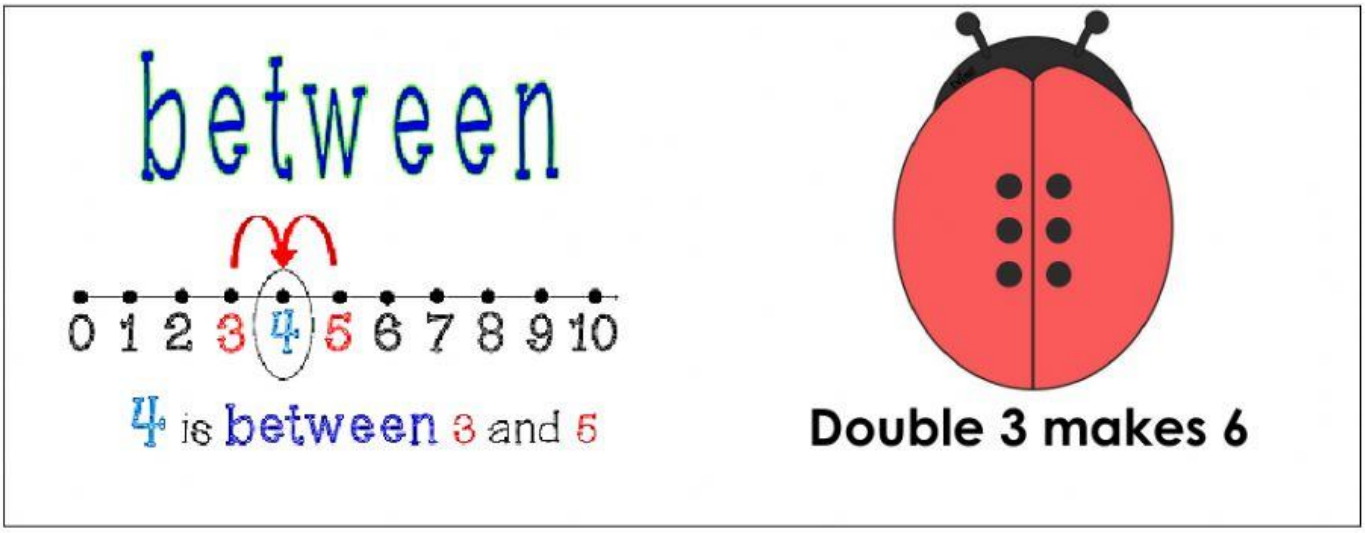

LIVEWORKSHEETS

Task 1. Write the number sentence and fill in the blank.

(a)

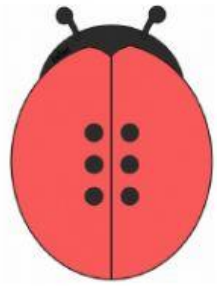

3 + 3 = 6

Double 3 makes _6_

(b)

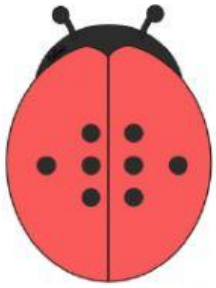

_____

Double 4 makes ___

(c)

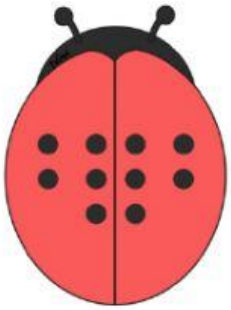

_____

Double 5 makes ___

(d)

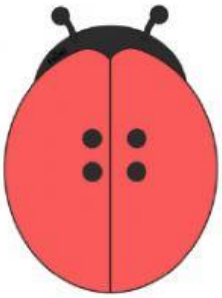

_____

Double 2 makes ___

(e)

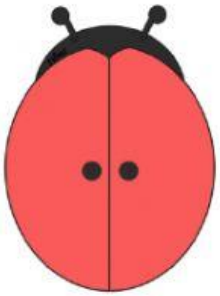

_____

Double 1 makes ___

(f)

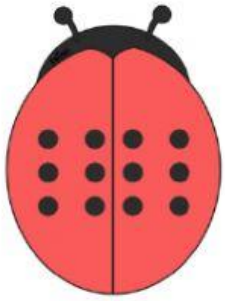

_____

Double 6 makes ___

Task 2. Write the number that comes between.

before	between	after
1. 2		4
2. 8		10
3. 5		7

LIVEWORKSHEETS