CUENTA 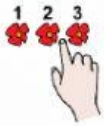 Y REALIZA LAS SIGUIENTES SUMAS $\begin{array}{r} 8 \\ +\ 2 \\ \hline \end{array}$

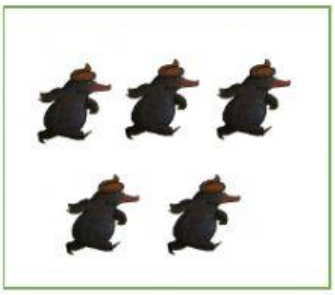

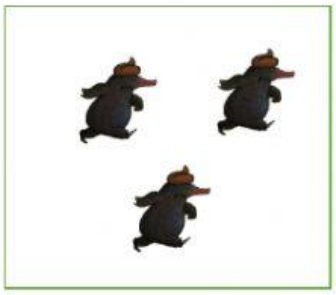

☐ + ☐ = ☐

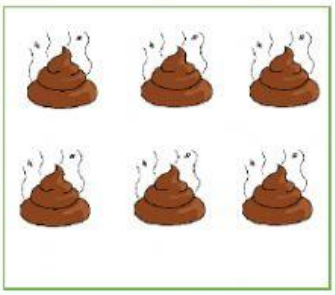

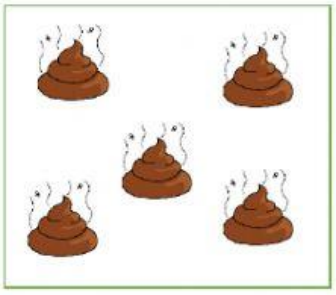

☐ + ☐ = ☐

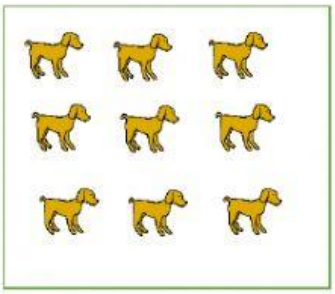

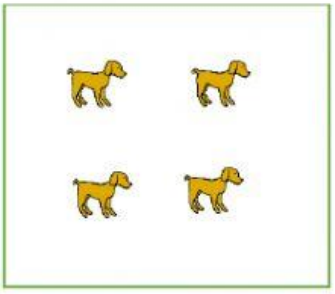

☐ + ☐ = ☐

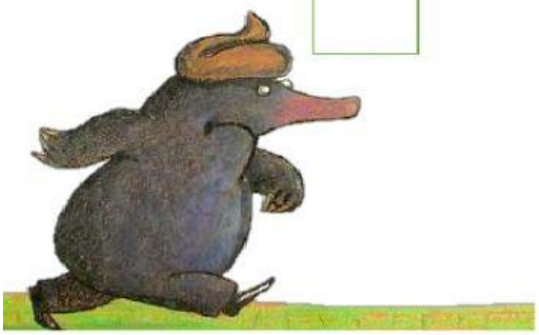

LIVEWORKSHEETS

CUENTA 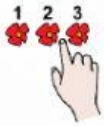

Y REALIZA LAS SIGUIENTES SUMAS $\begin{array}{r} 8 \\ +\,2 \\ \hline \end{array}$

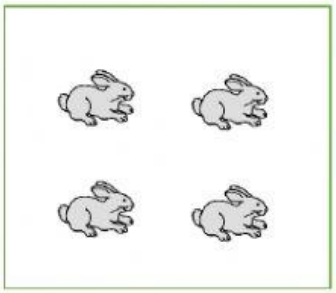

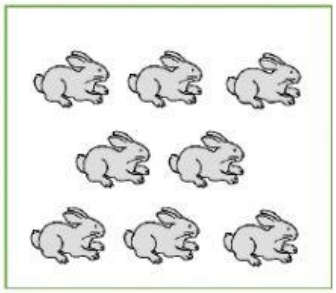

☐ + ☐ = ☐

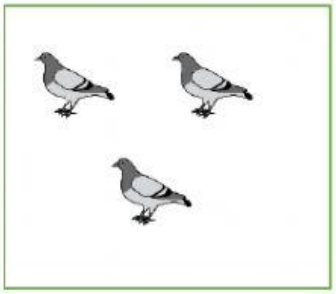

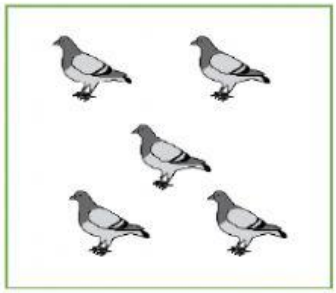

☐ + ☐ = ☐

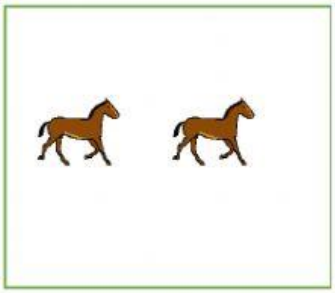

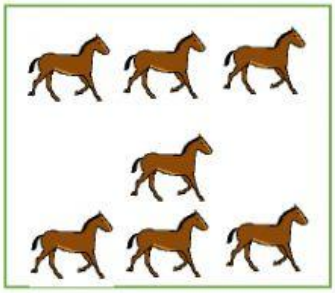

☐ + ☐ = ☐

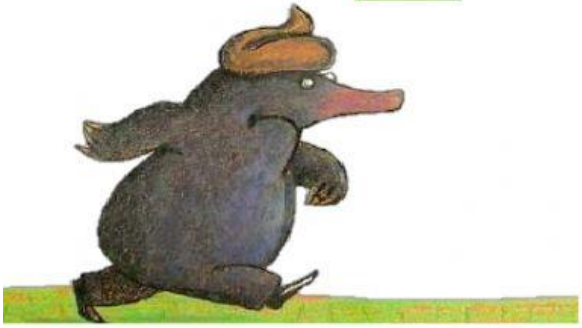

LIVEWORKSHEETS