Name _____

Problem Solving • Make a Model

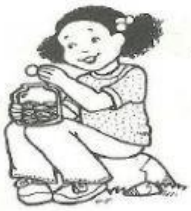

Use ◯ to show each price.
Draw the ◯. Write how many in all.

1.

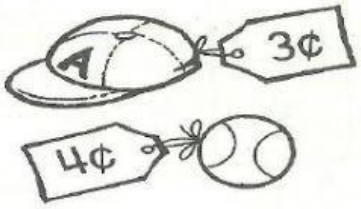

7 ¢

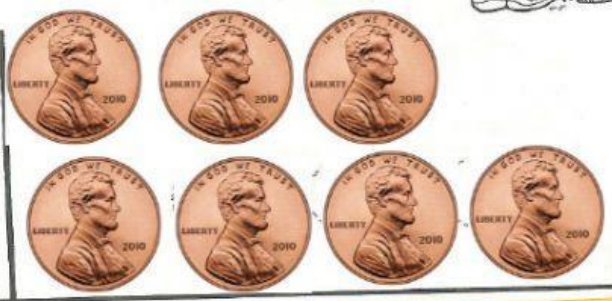

2.

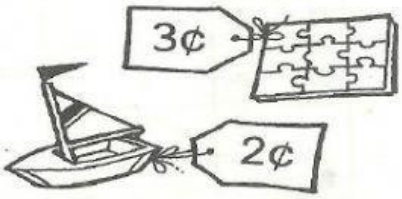

_____ ¢

3.

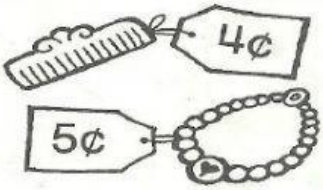

_____ ¢

4.

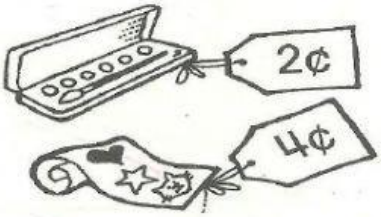

_____ ¢

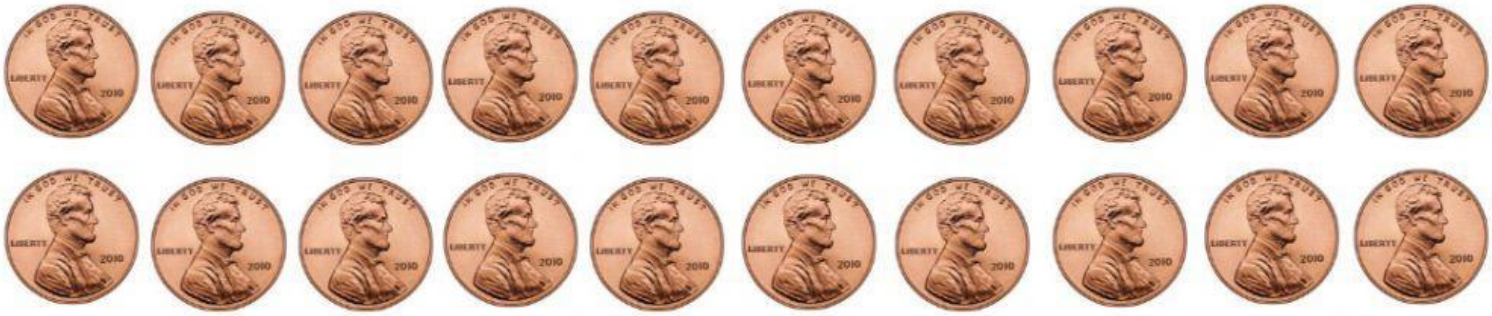

LIVEWORKSHEETS